Metend rekenen

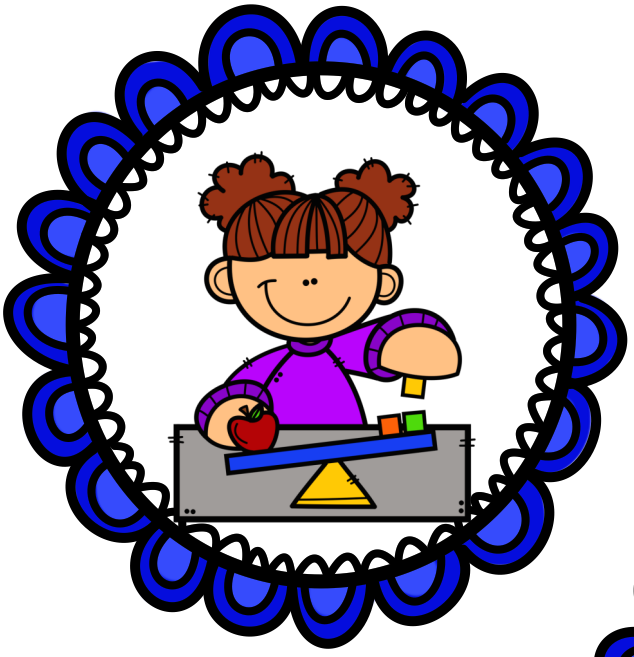

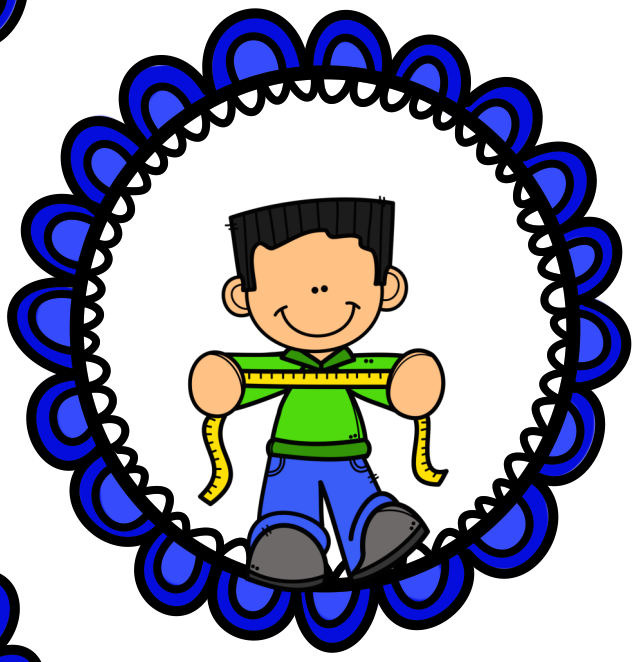

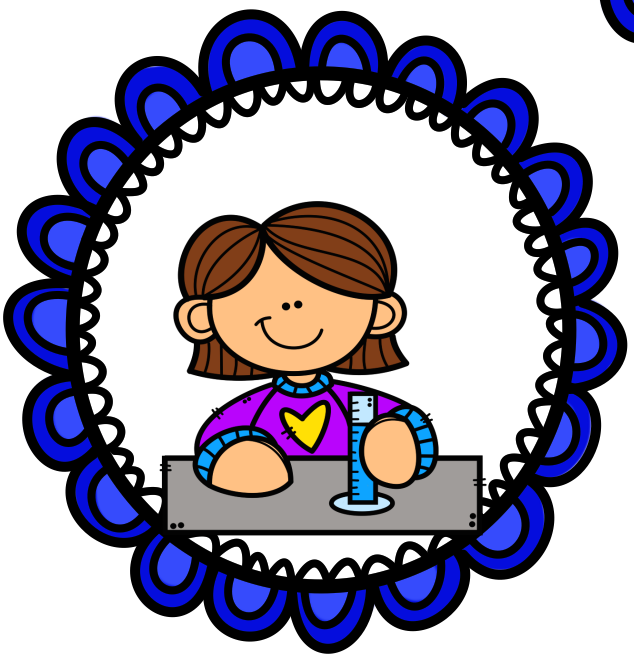

gewicht

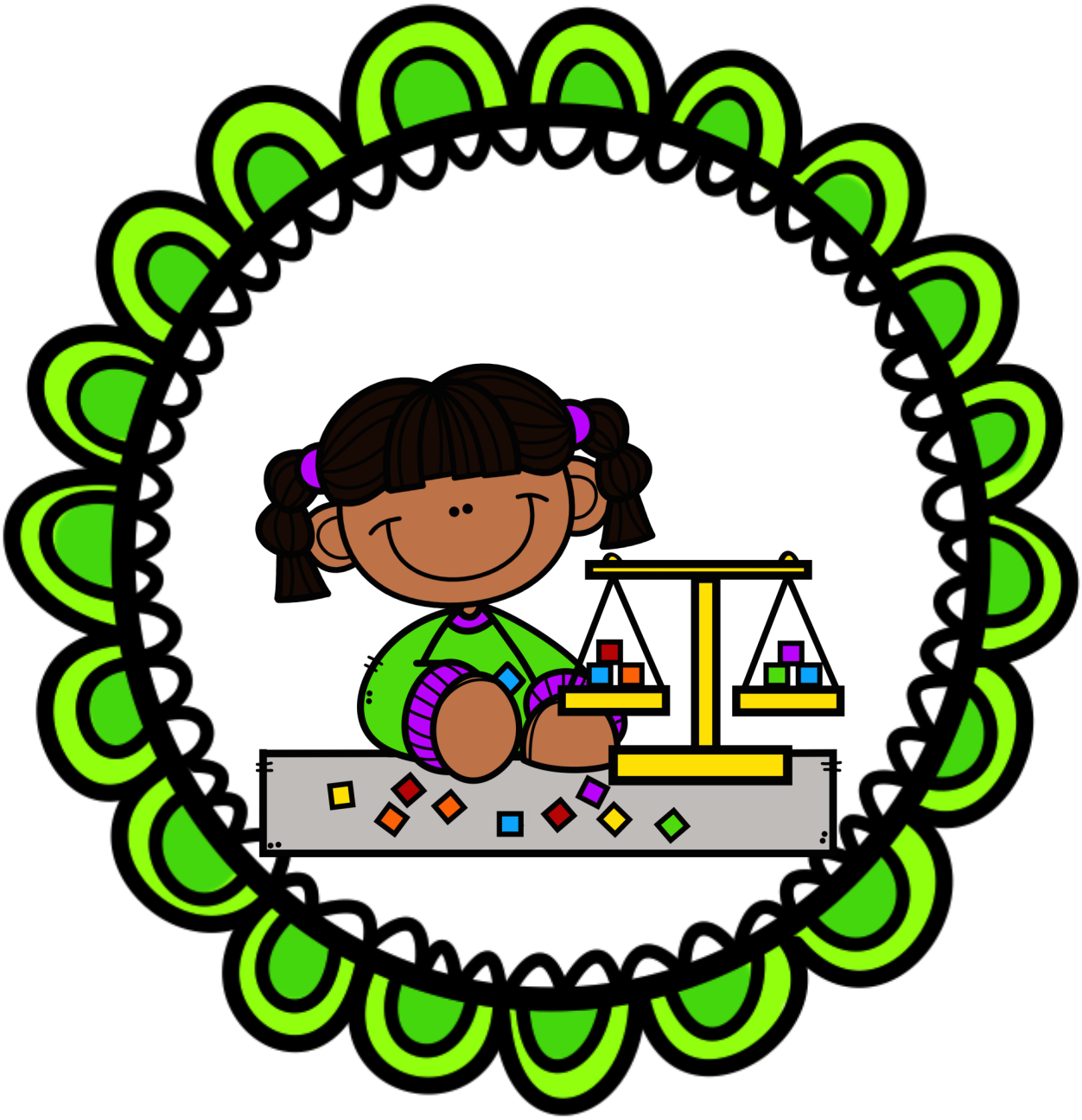

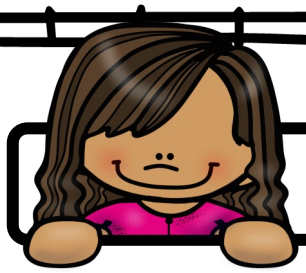

De kilo

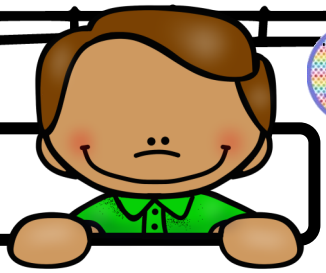

	< kilogram 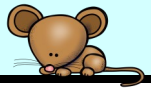	= kilogram 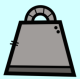	> kilogram 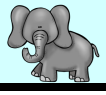
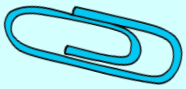			
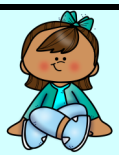			
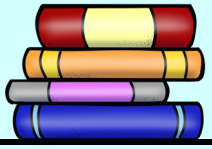			
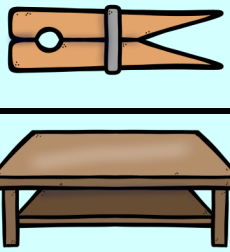			
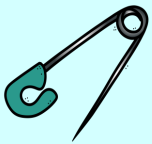			
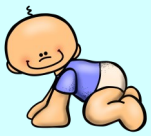			
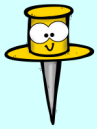			
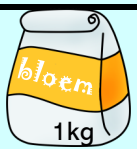			

Wie of wat is het zwaarste? Omcirkel.

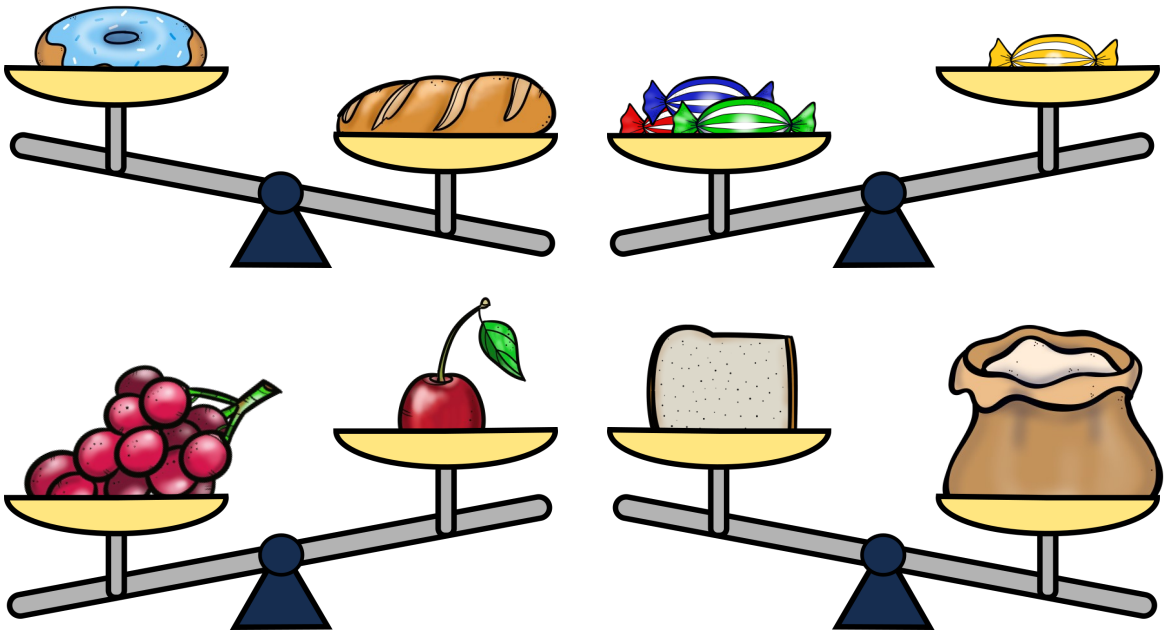

Wie of wat is het lichtste? Omcirkel.

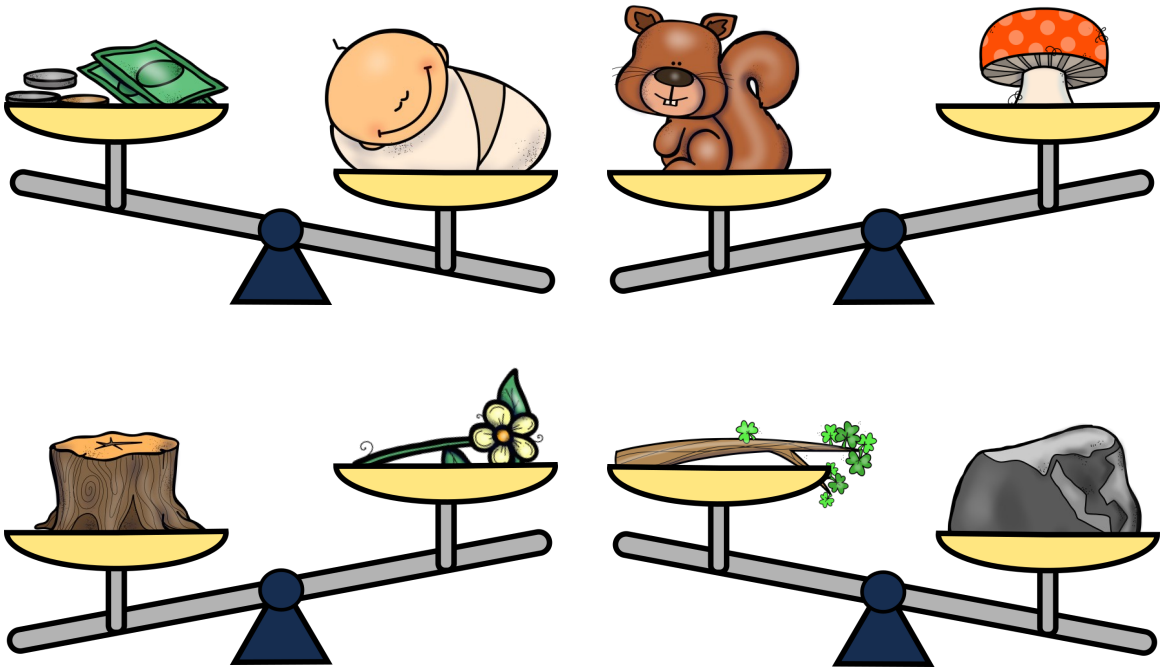

Teken zelf iets in de weegschaal zodat het klopt.

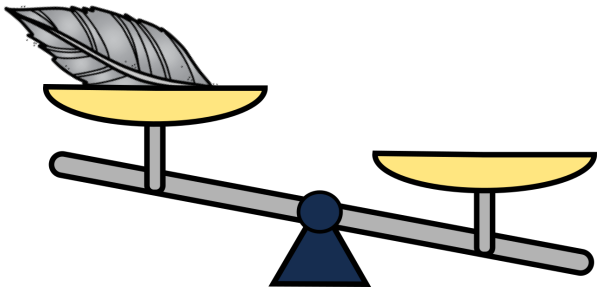

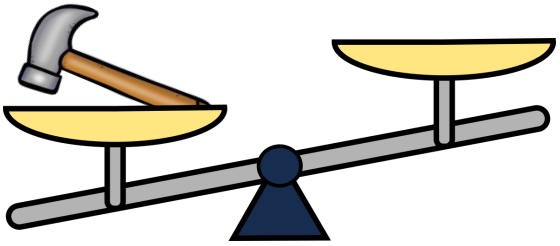

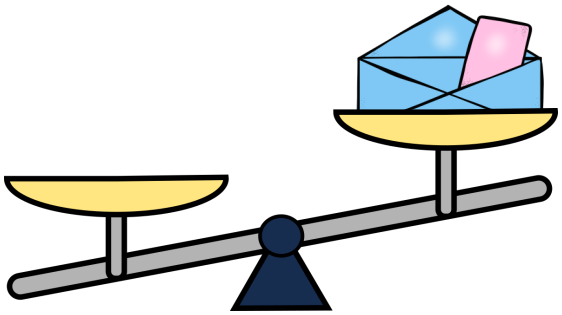

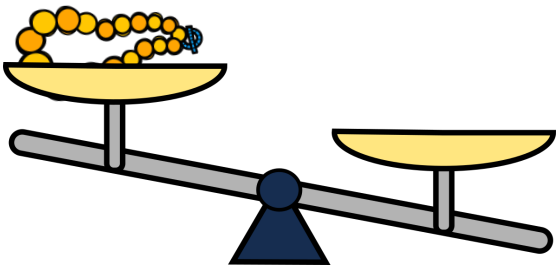

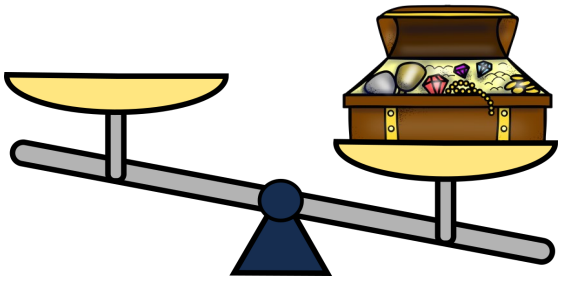

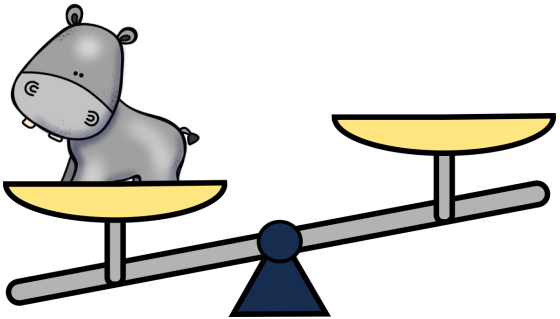

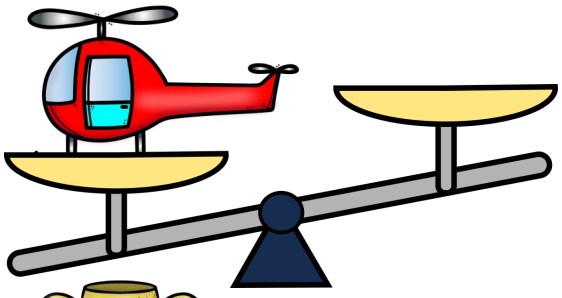

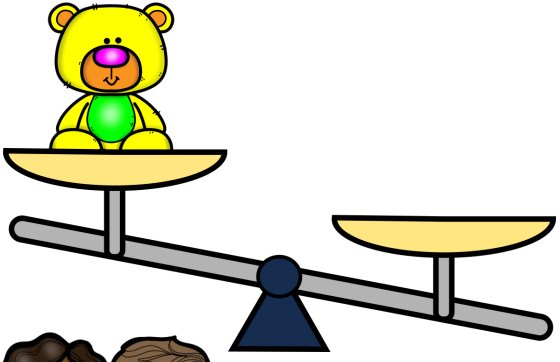

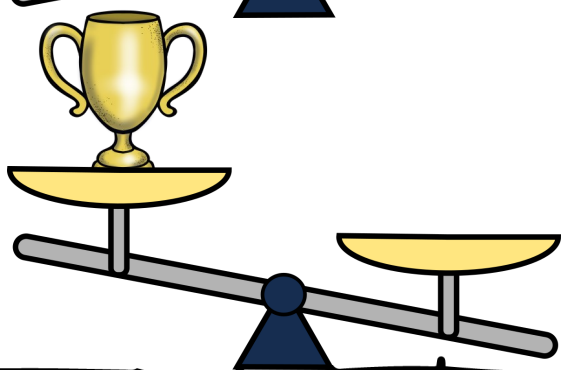

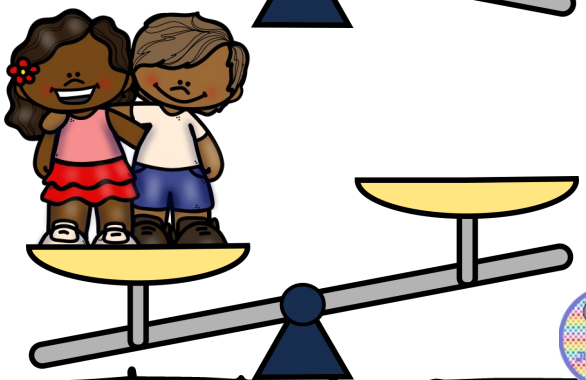

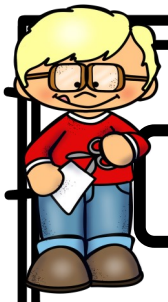

Zwaar of licht? Plak op de juiste plaats.

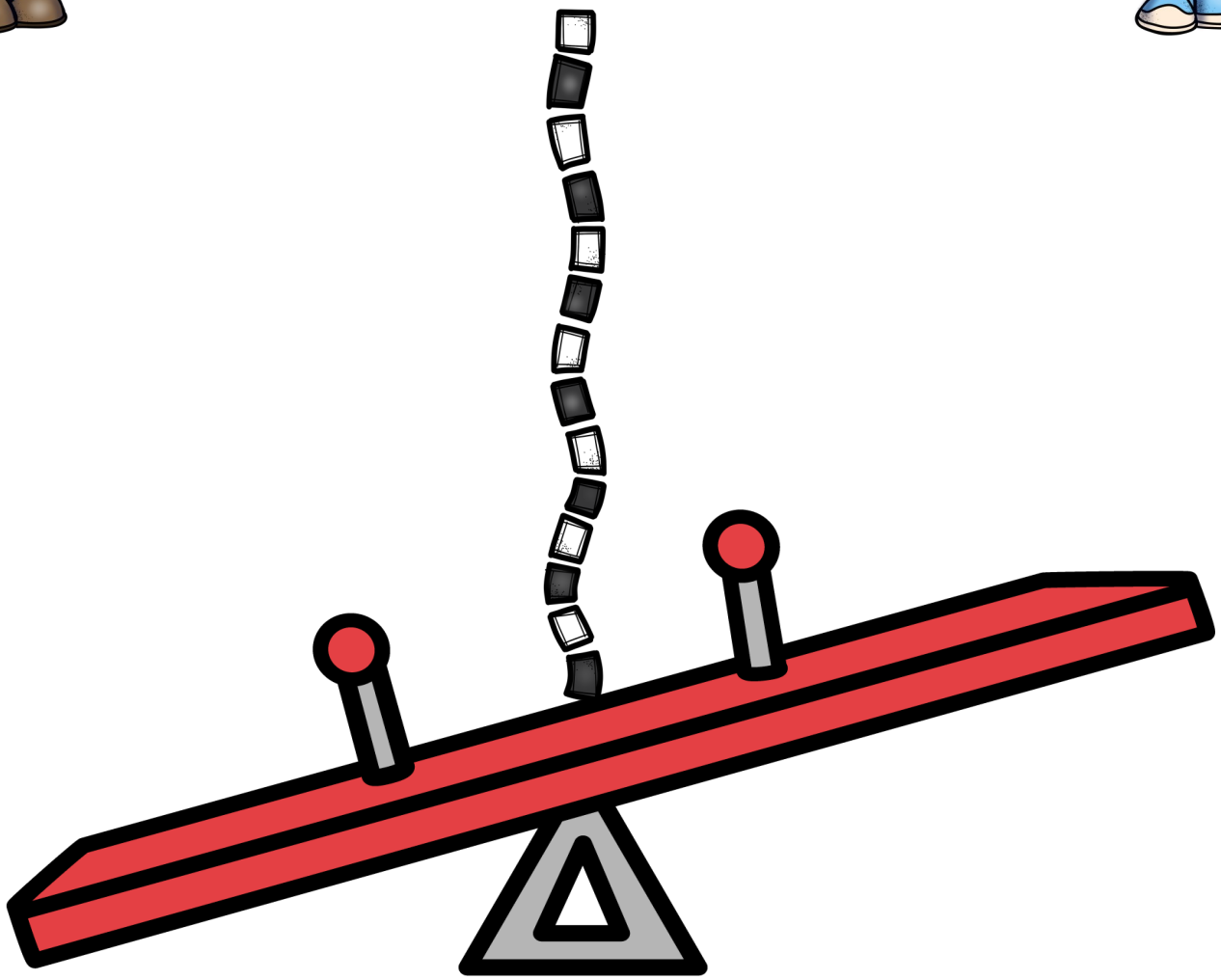

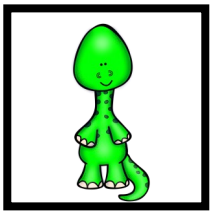
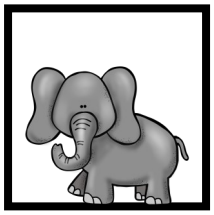
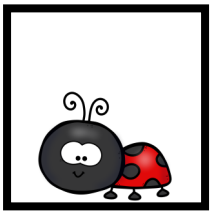
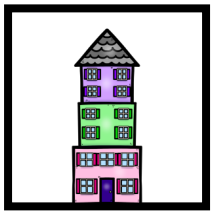
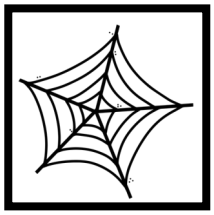
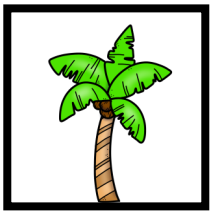
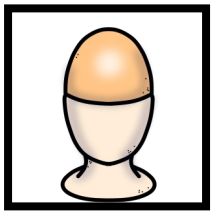
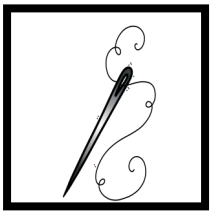
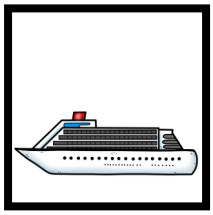
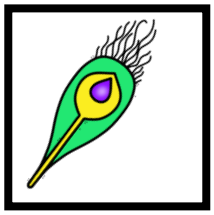

Plak de figuurtjes op een passende plaats.

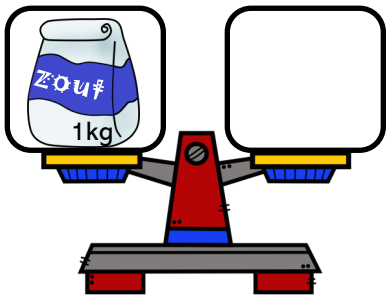

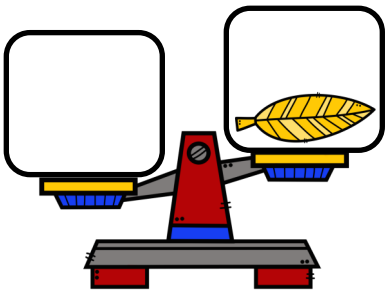

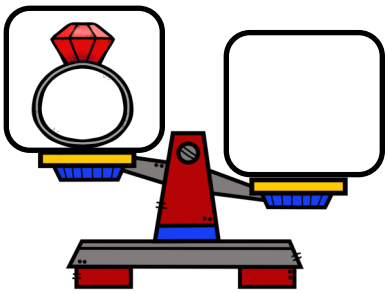

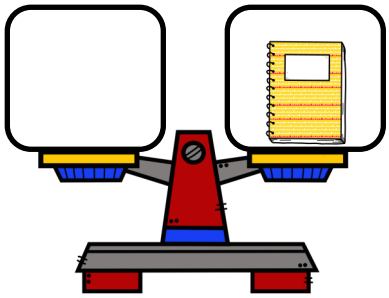

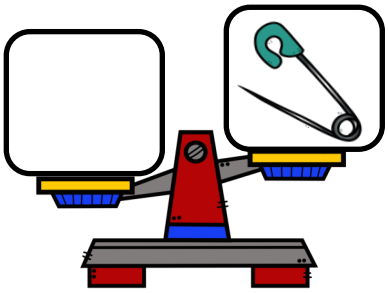

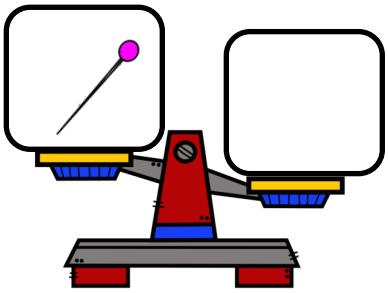

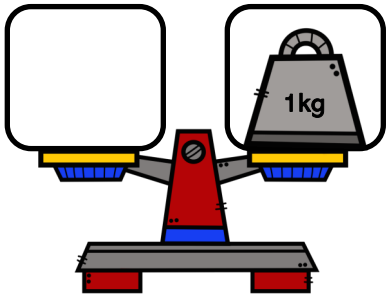

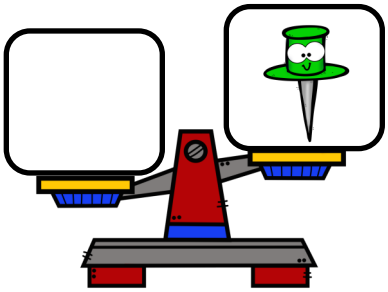

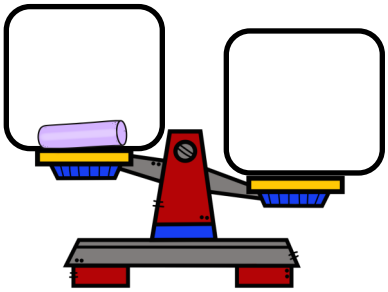

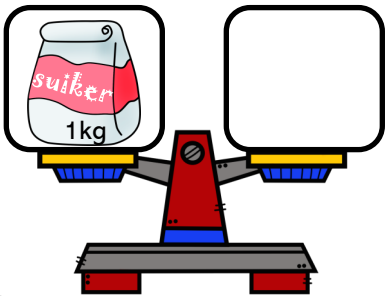

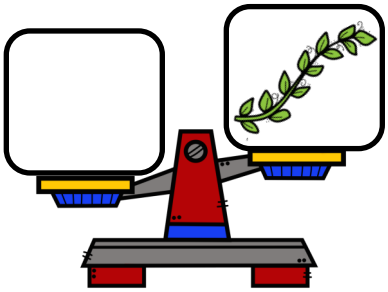

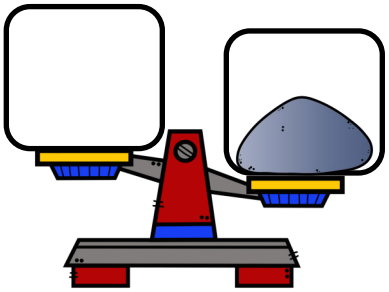

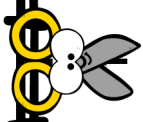

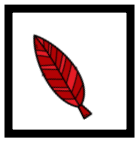

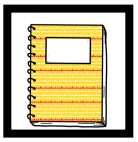

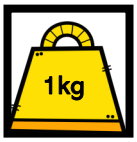

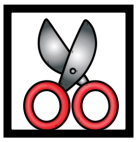

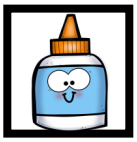

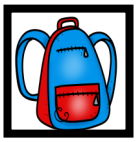

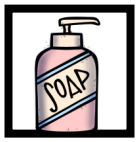

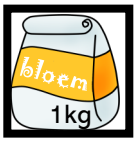

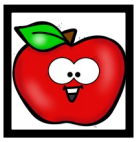

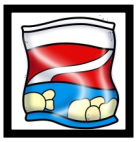

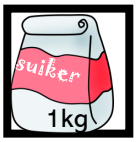

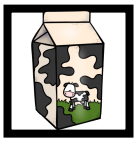

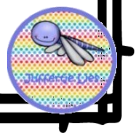

Wat klopt niet? Zet er een kruis door.

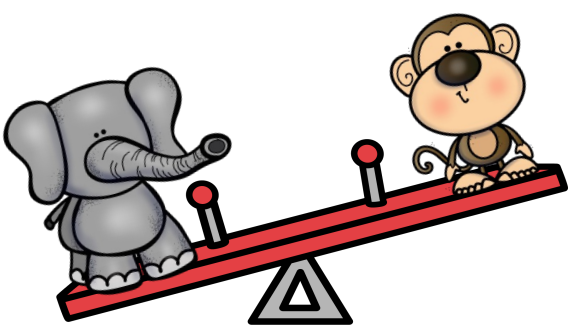

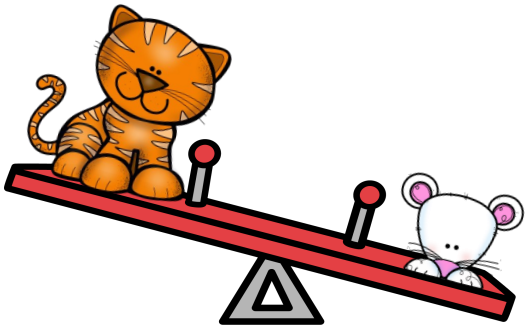

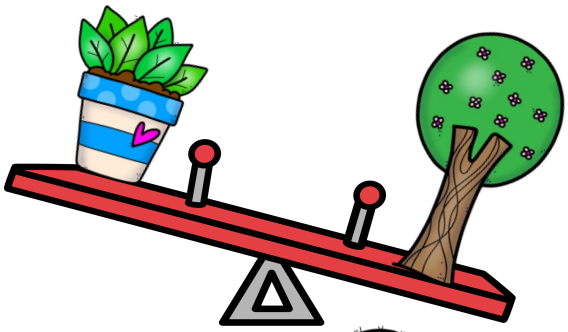

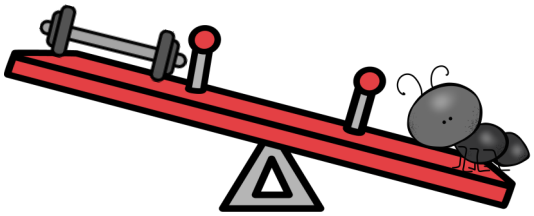

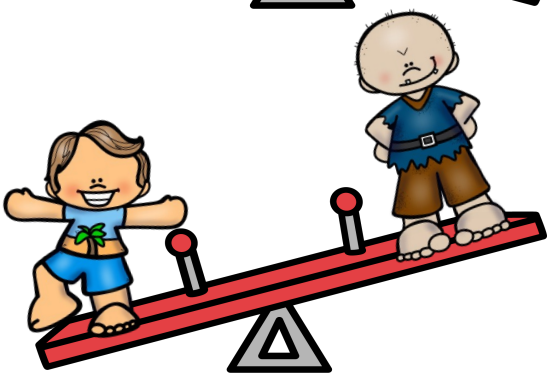

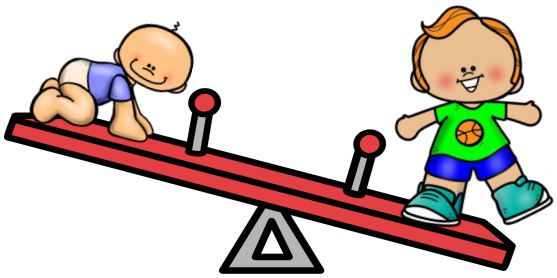

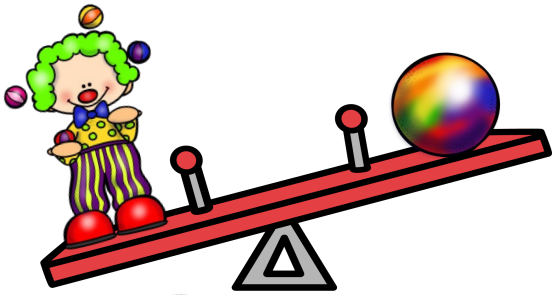

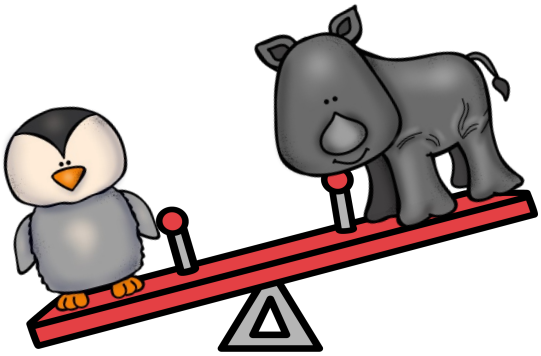

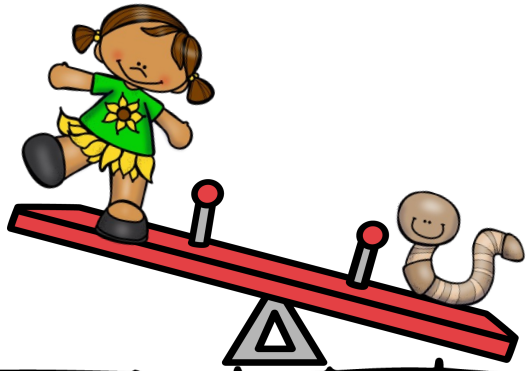

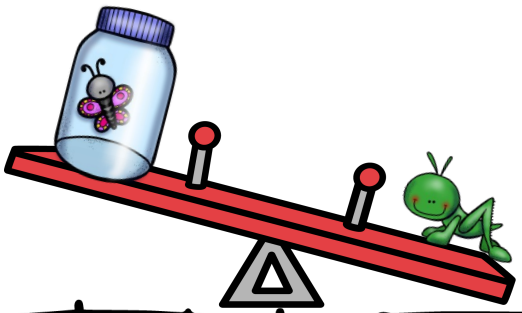

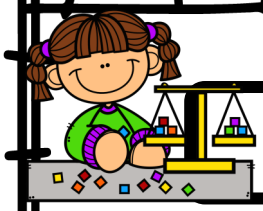

Orden van minste gewicht naar meeste.

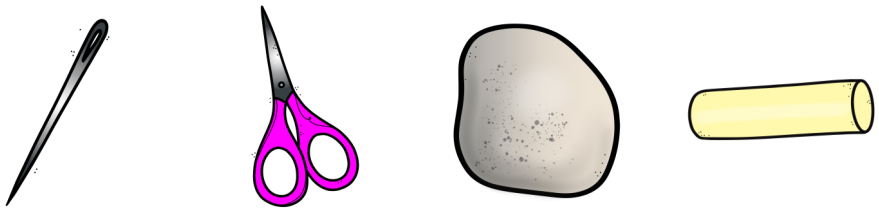

1 2 3 4

..... < ..... <..... < .....

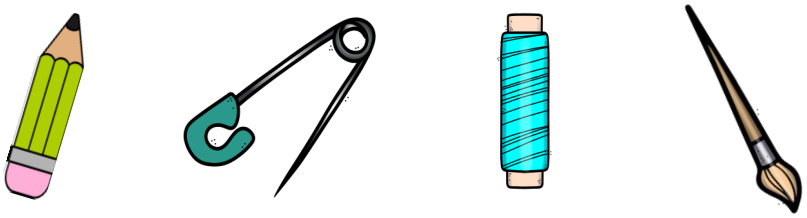

1 2 3 4

..... < ..... <..... < .....

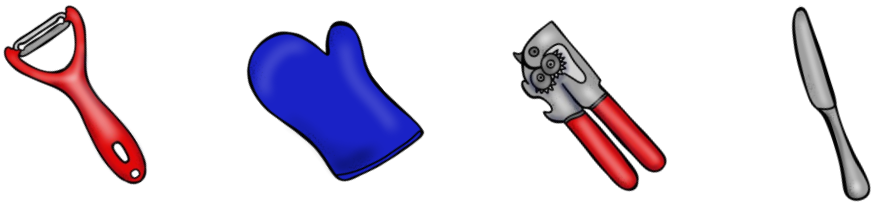

1 2 3 4

..... < ..... <..... < .....

inhoud

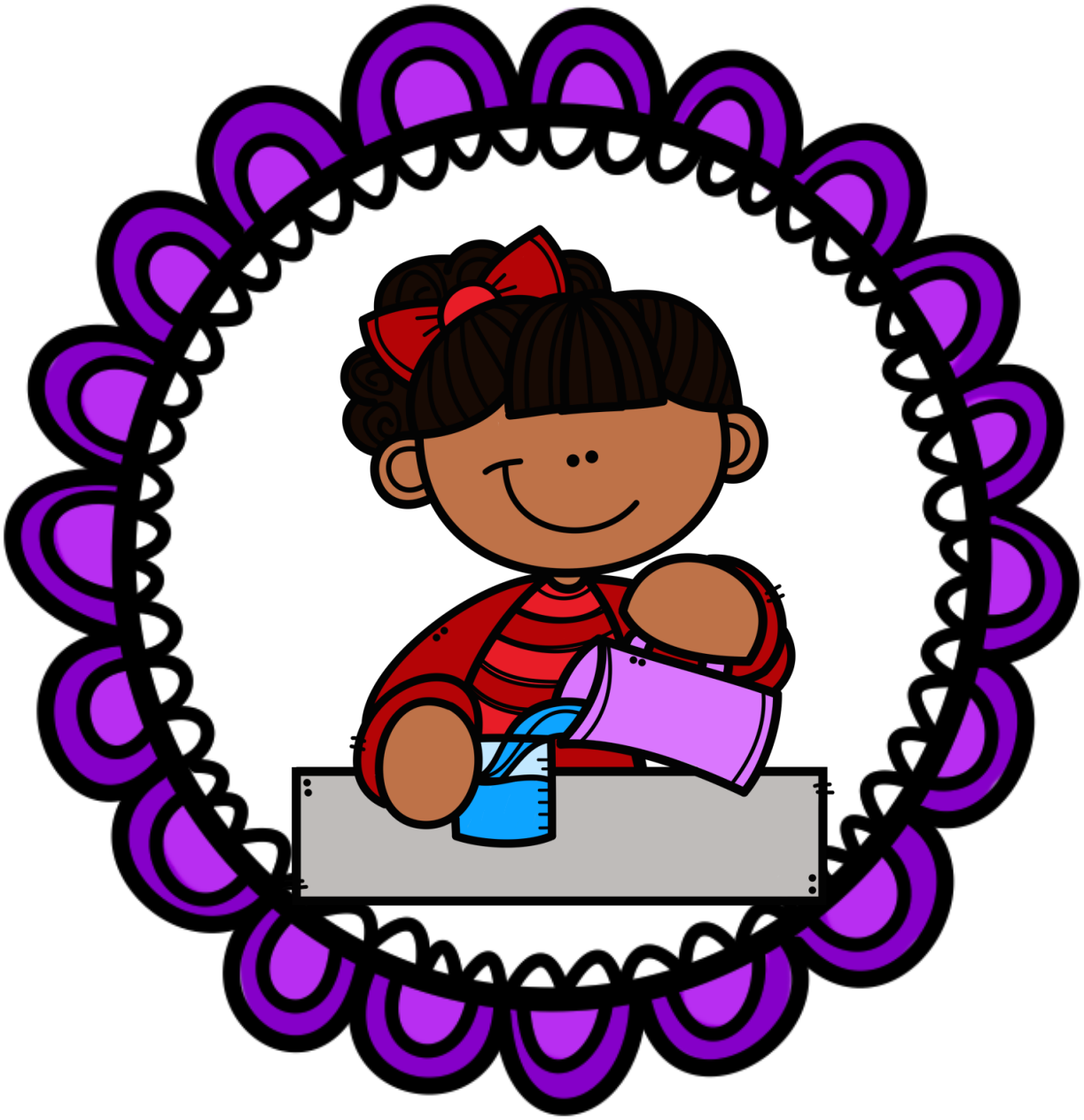

De liter.

	< liter	= liter	> liter

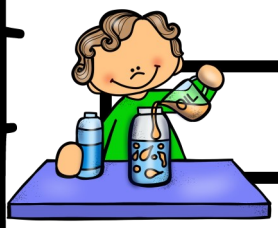

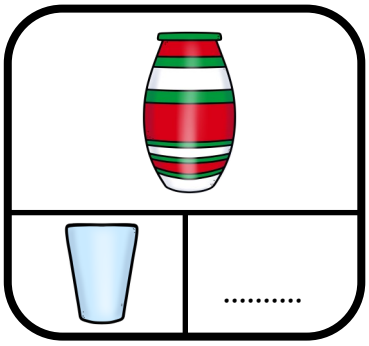

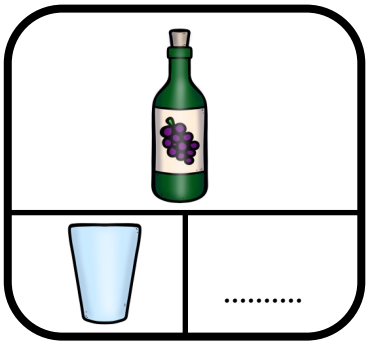

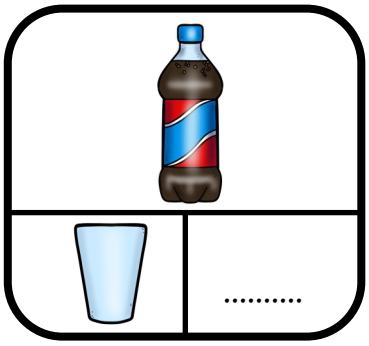

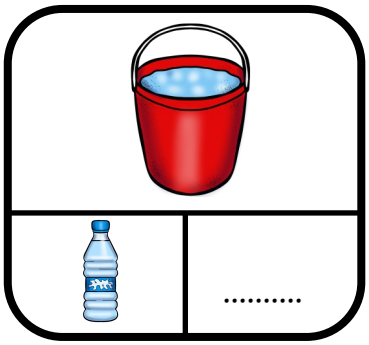

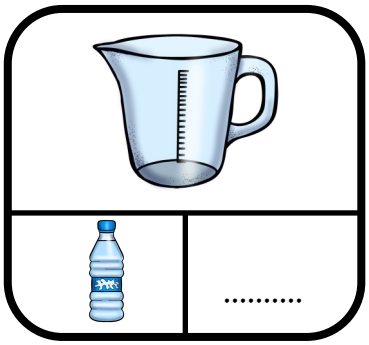

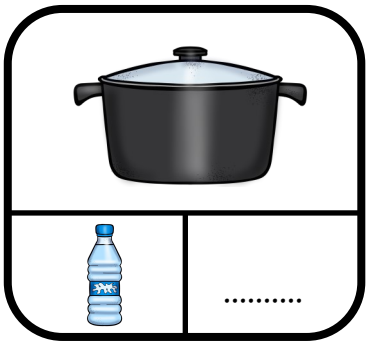

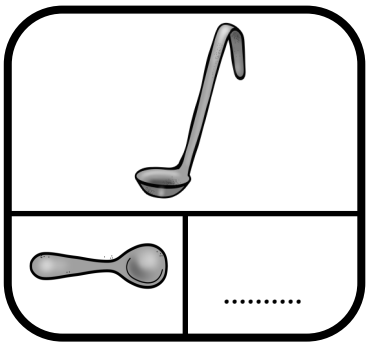

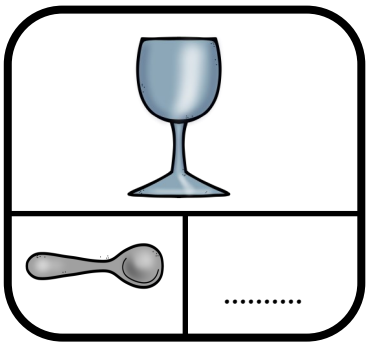

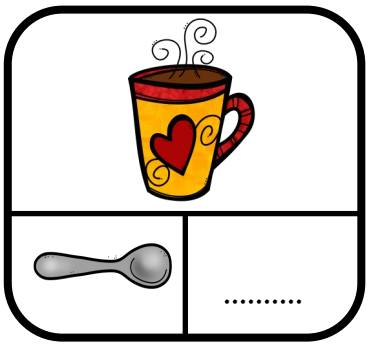

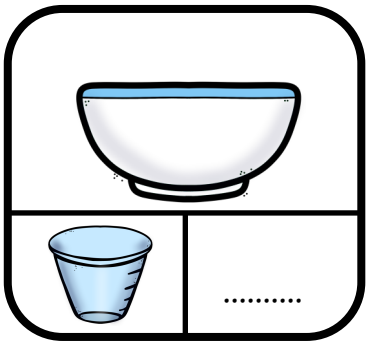

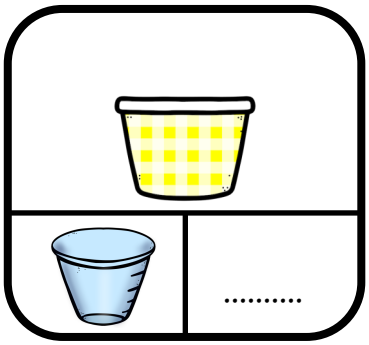

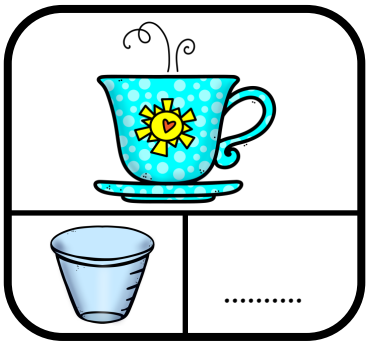

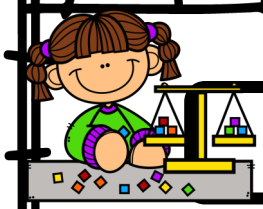

Vul het voorwerp tot het vol is. Hoeveel heb je er telkens nodig ?

Orden van grootste naar kleinste.

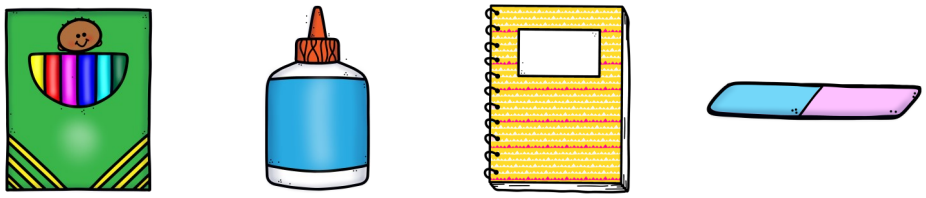

1 2 3 4

..... > ..... > ..... > .....

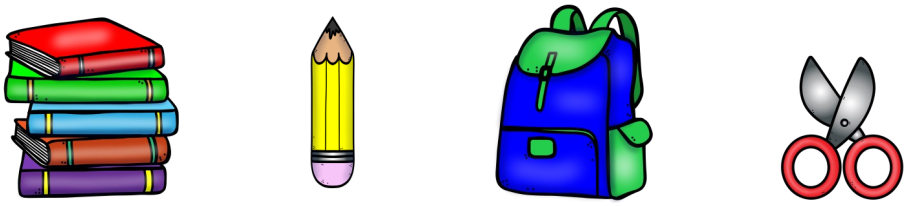

1 2 3 4

..... > ..... > ..... > .....

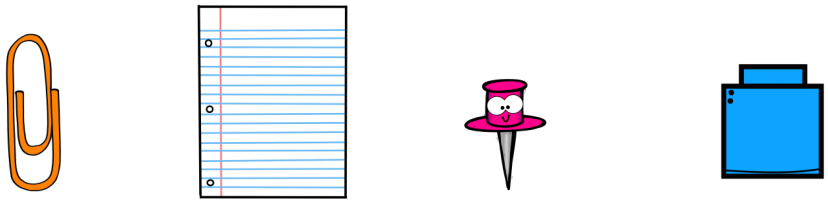

1 2 3 4

..... > ..... > ..... > .....

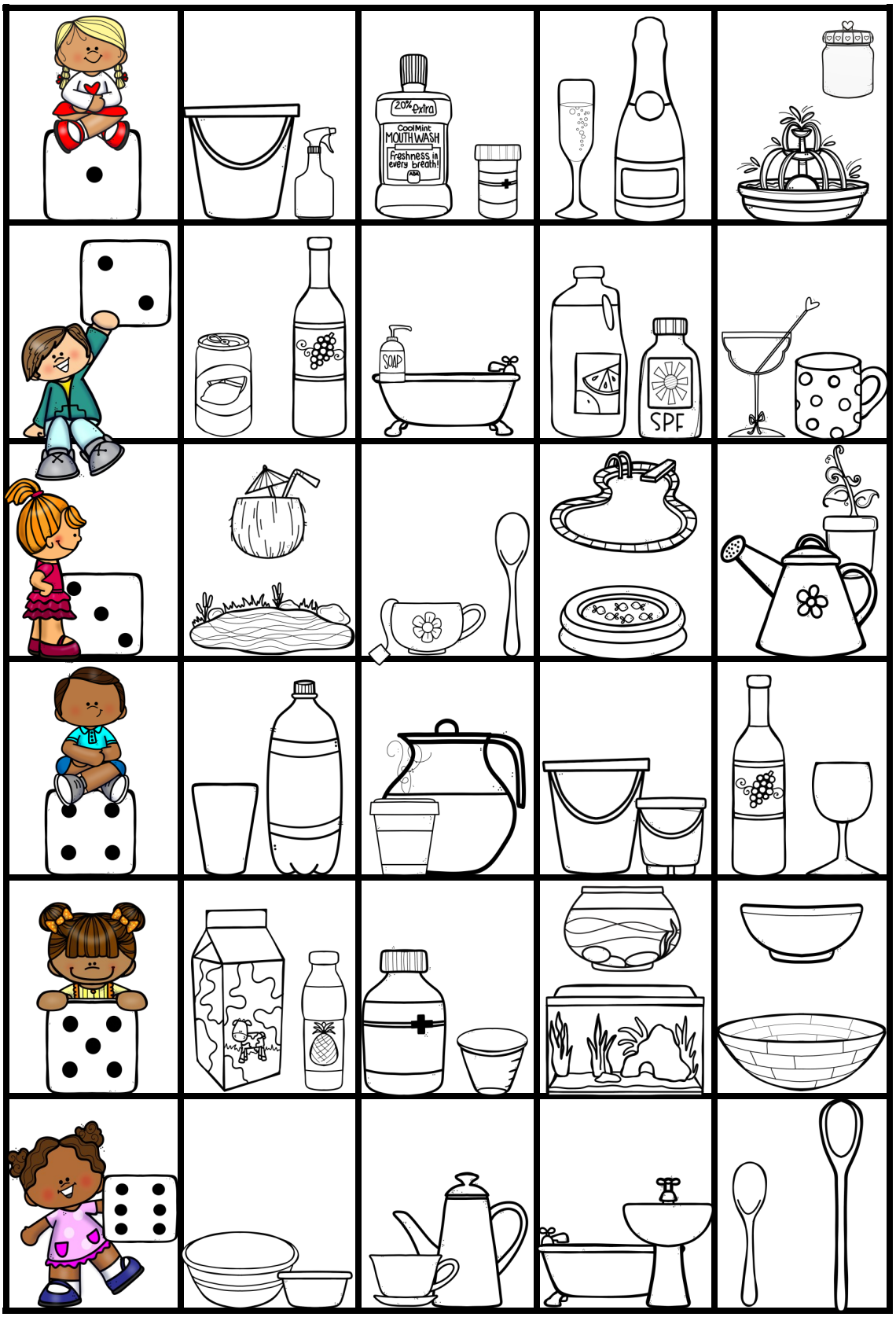

Gooi met de dobbel. Wat heeft de grootste inhoud? Kleur het juiste figuur.

lengte

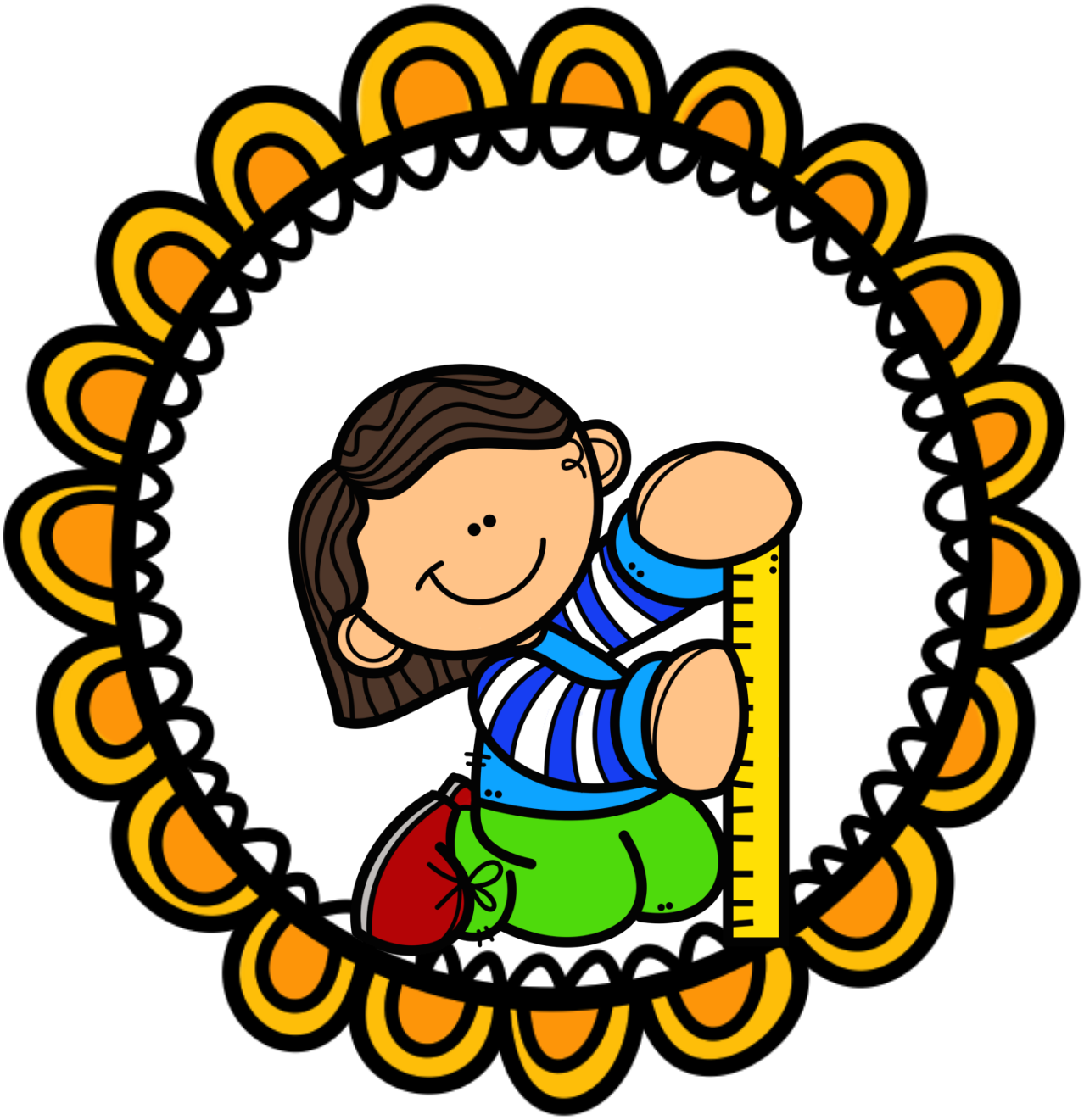

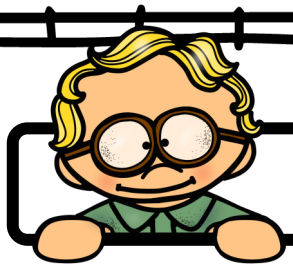

De meter.

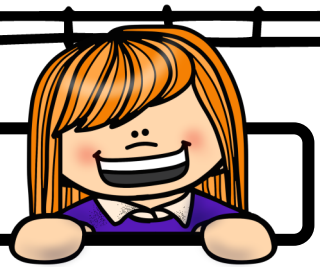

	< meter	= meter	> meter
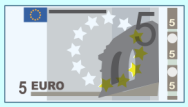			
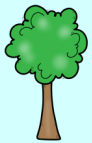			
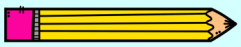			
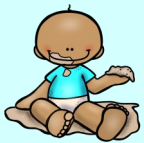			
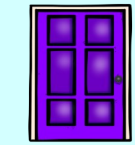			
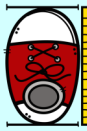			
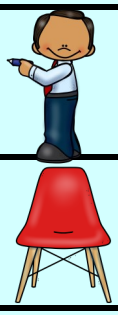			
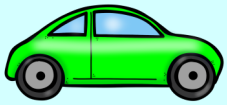			
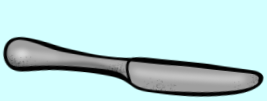			

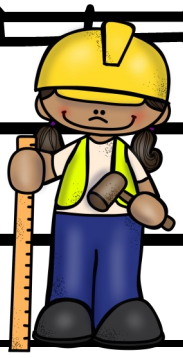

Meet deze voorwerpen.

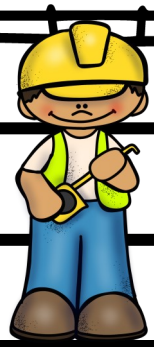

Ik meet	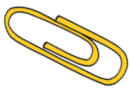	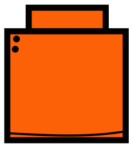
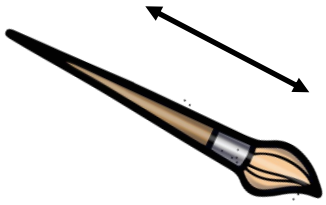		
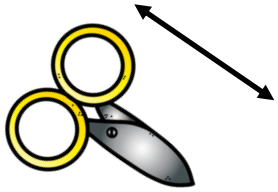		
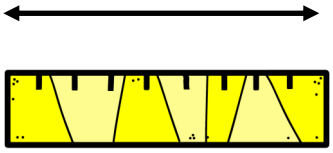		
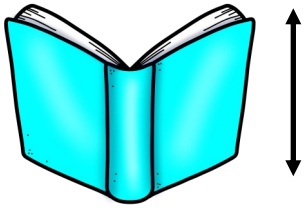		
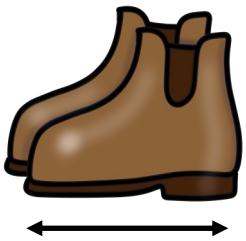		

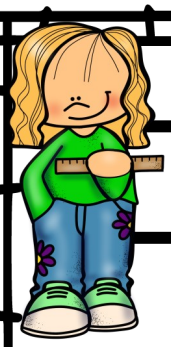

Hoeveel blokjes tellen de figuren? Vul in met >, < of = ?

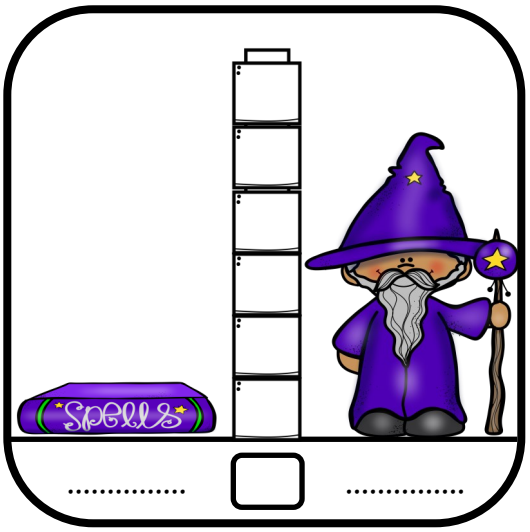

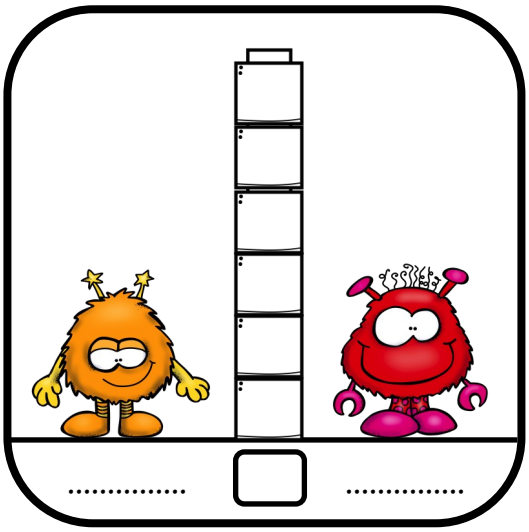

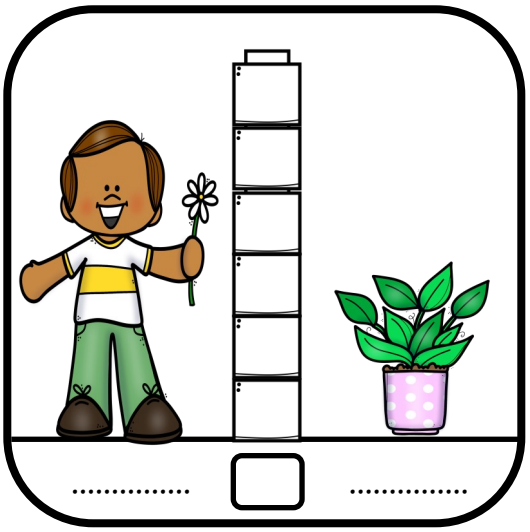

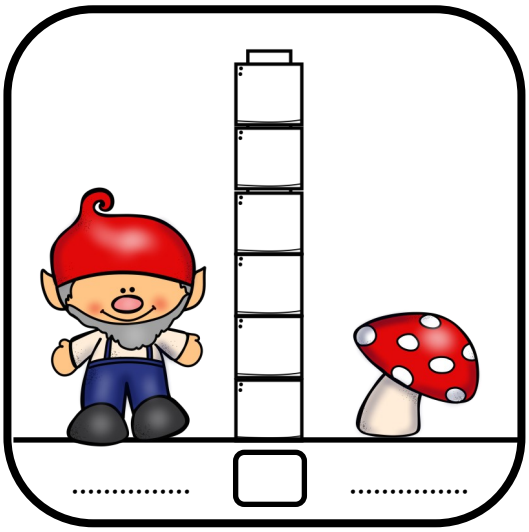

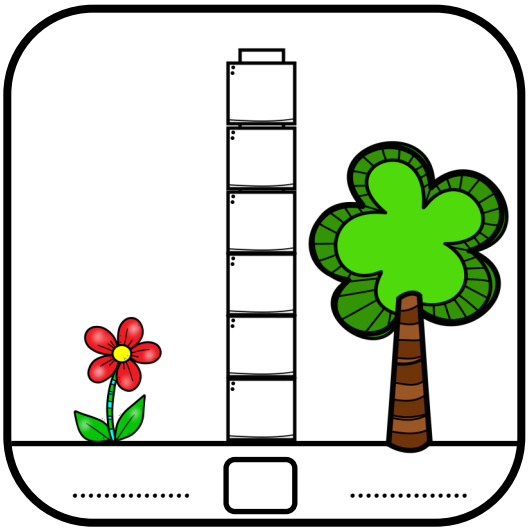

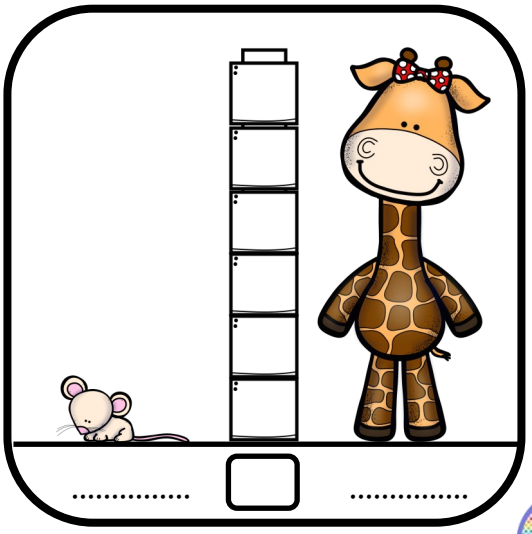

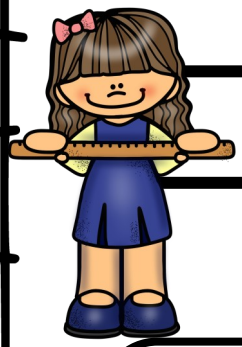

Meet de figuren met de verschillende materialen.

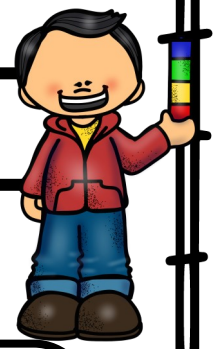

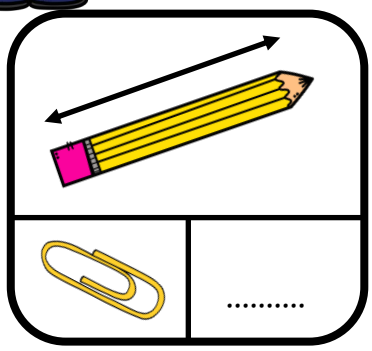

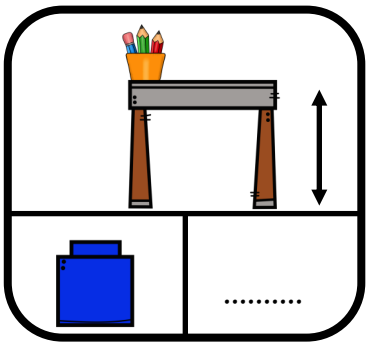

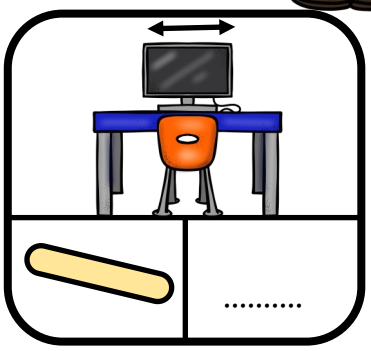

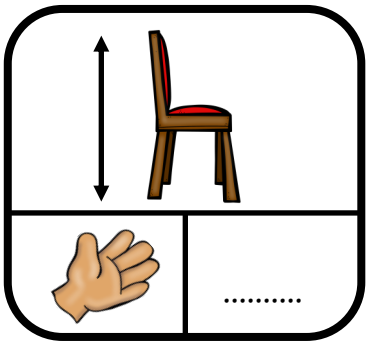

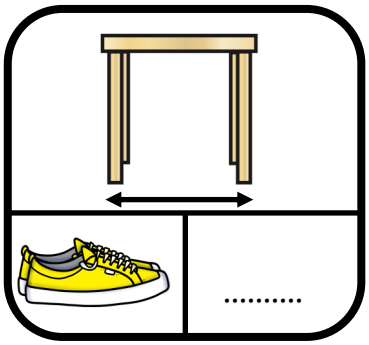

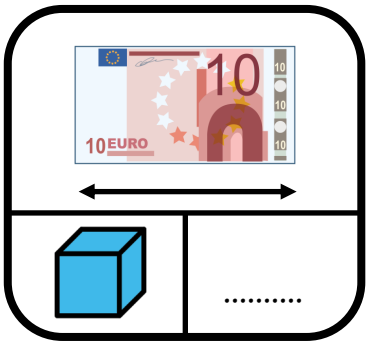

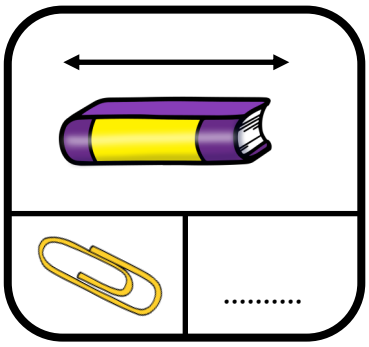

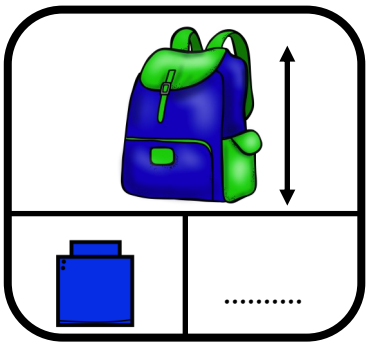

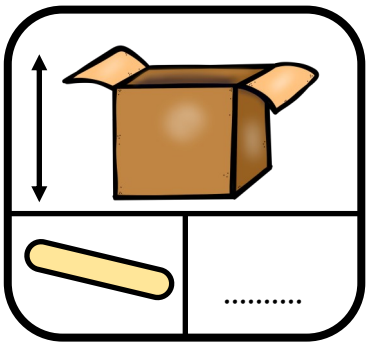

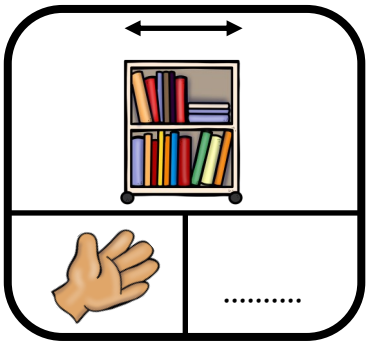

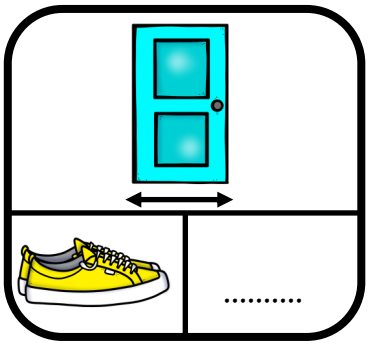

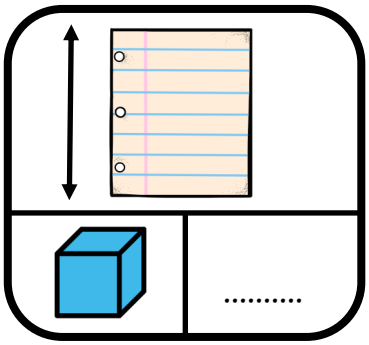

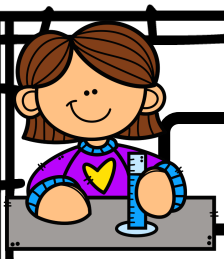

Orden van meeste inhoud naar minste.

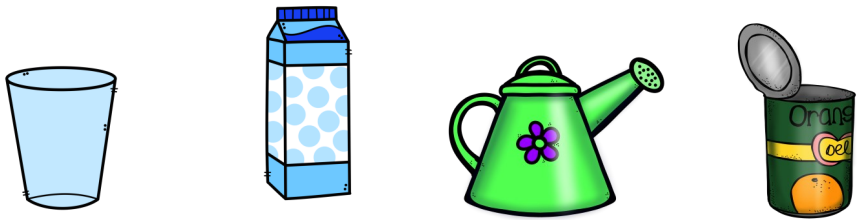

1 2 3 4

..... > ..... > ..... > .....

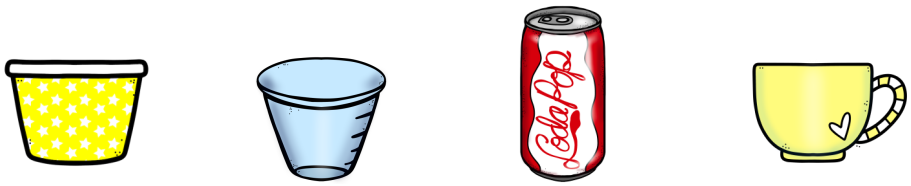

1 2 3 4

..... > ..... > ..... > .....

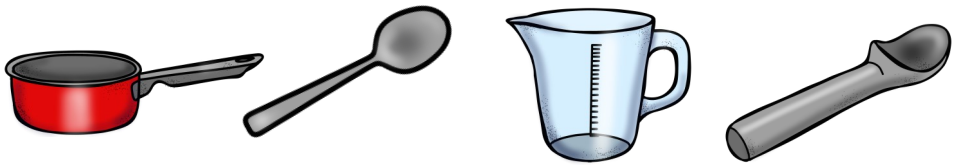

1 2 3 4

..... > ..... > ..... > .....

geld

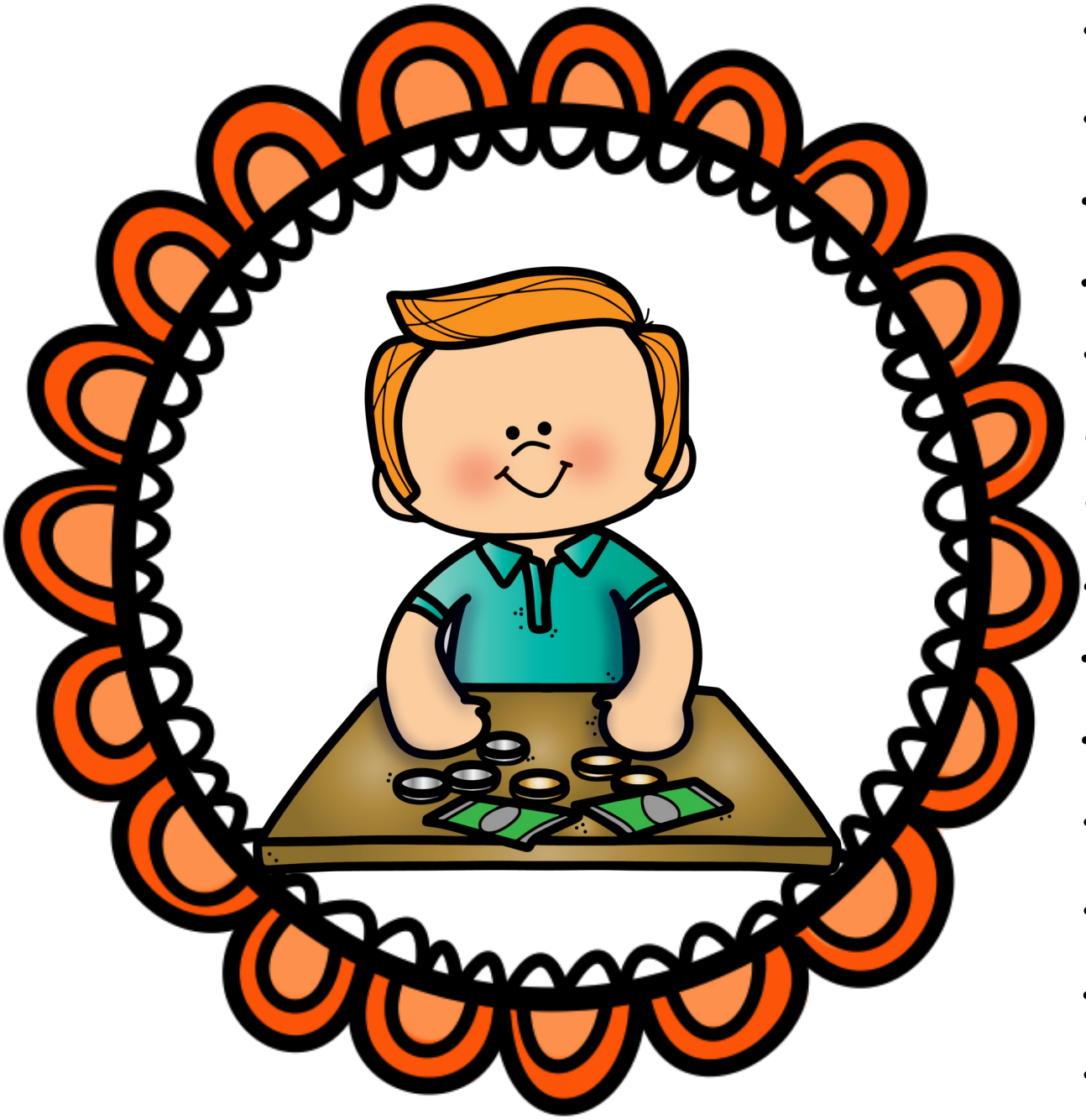

Kleur de verschillende bedragen.

€6 en 5 cent

€4 en 20 cent

€2 en 15 cent

€3 en 10 cent

€5 en 5 cent

€7 en 20 cent

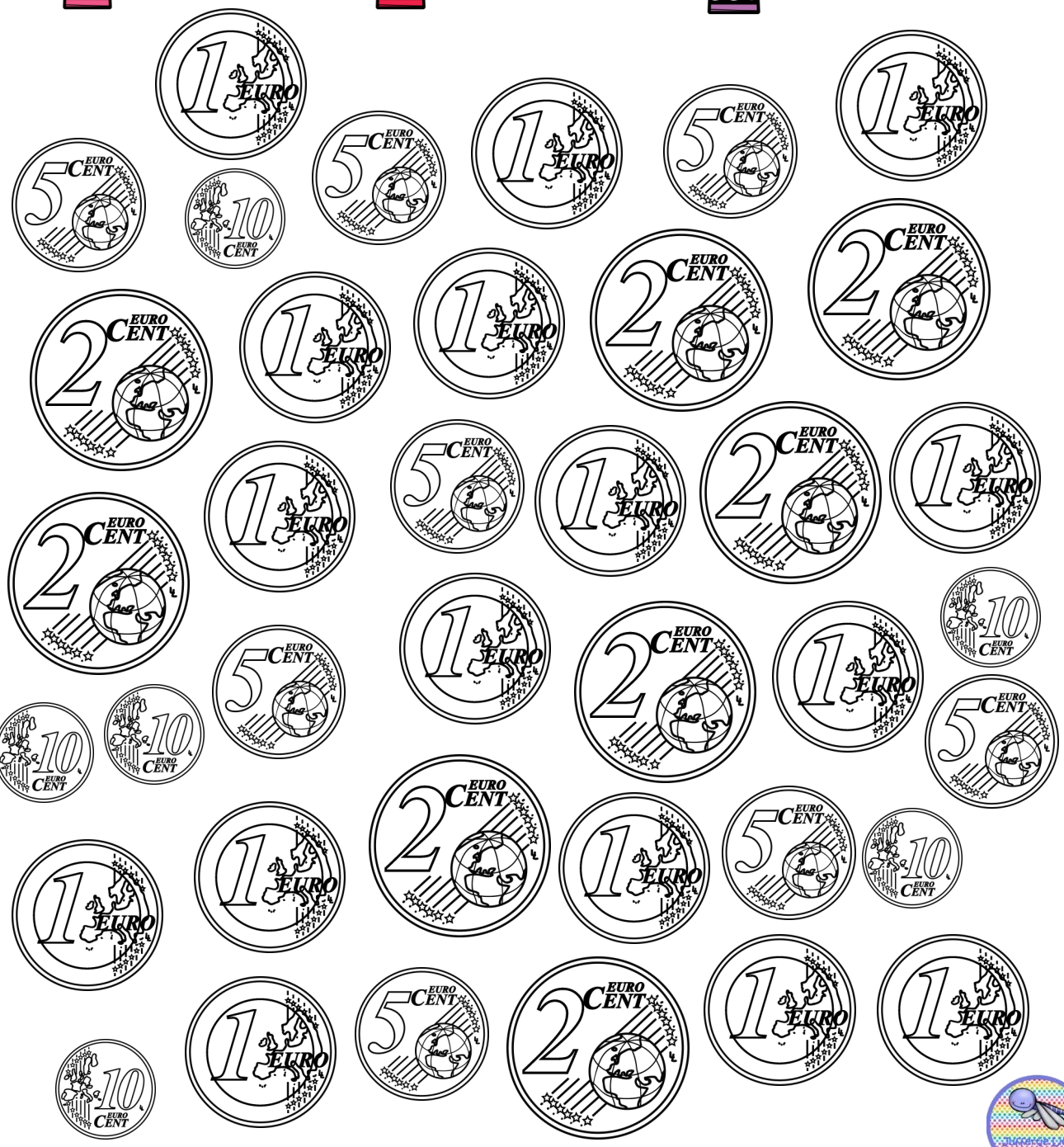

Teken de verschillende bedragen bij het passende plaatje.

€2 en 15 cent

€7 en 10 cent

€13 en 10 cent

€15 en 20 cent

€9 en 15 cent

€20 en 5 cent

Hoeveel geld zit in de spaarvarkens?

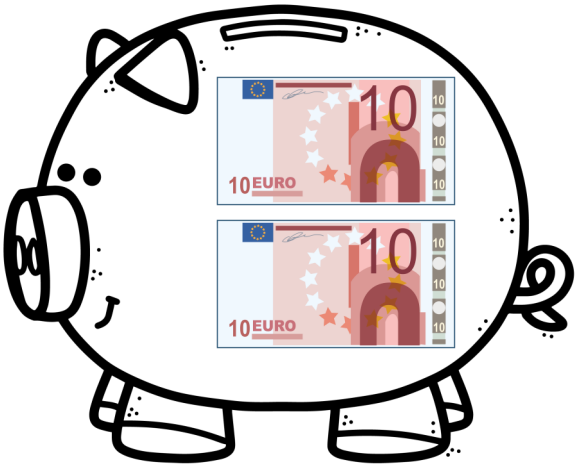

€ .....

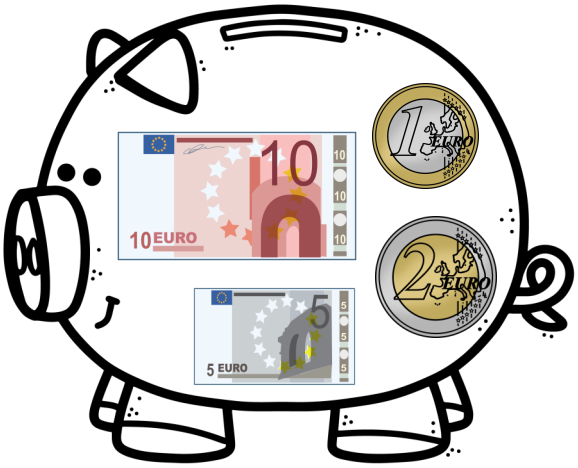

€ .....

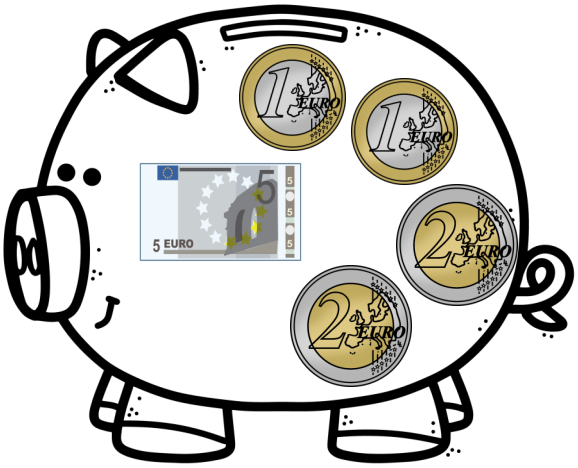

€ .....

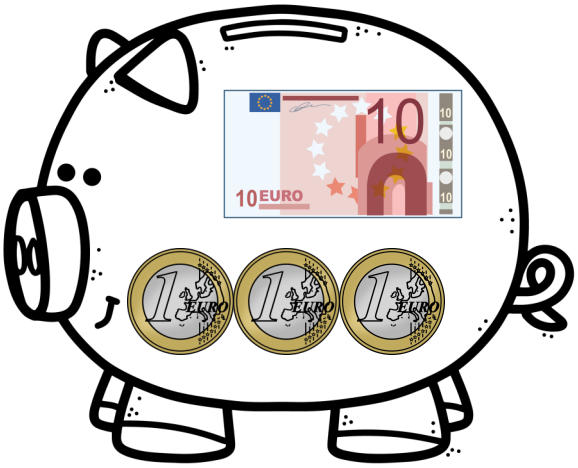

€ .....

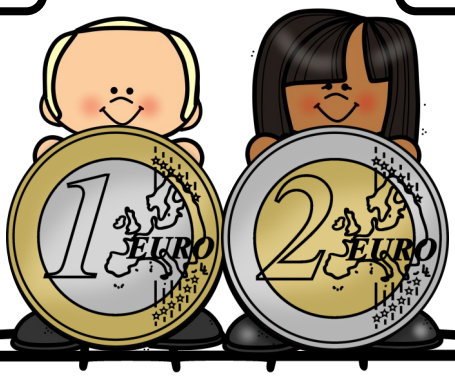

Hoeveel geld zit in de spaarvarkens?

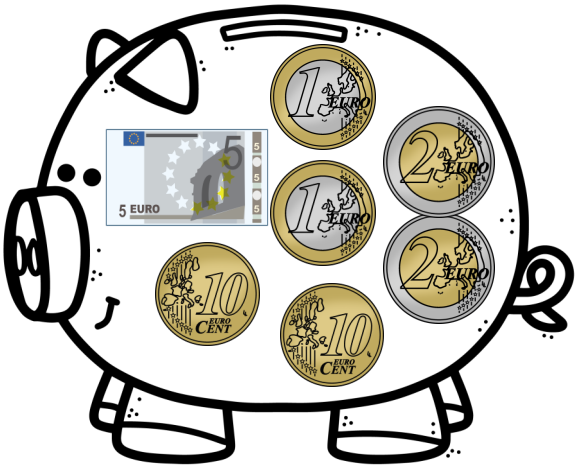

€…… en ……. cent

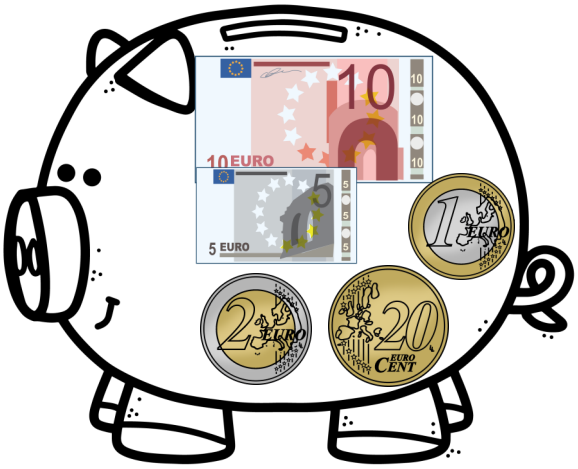

€…… en ……. cent

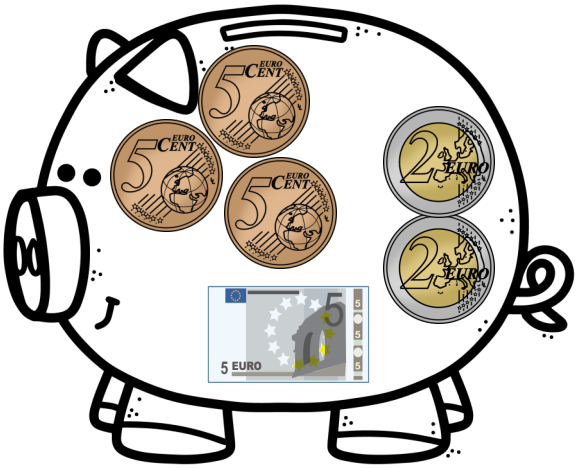

€…… en ……. cent

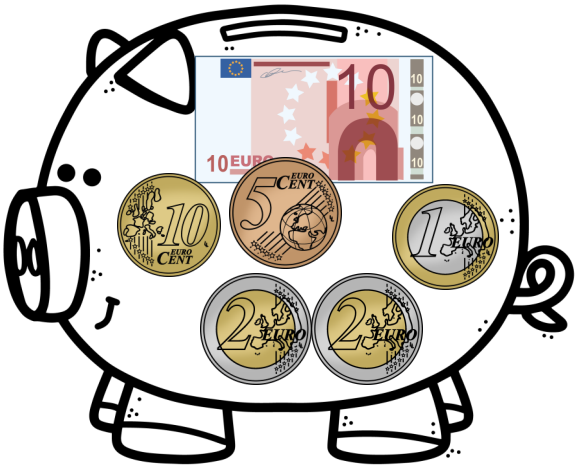

€…… en ……. cent

Hoeveel geld zit in de spaarvarkens?

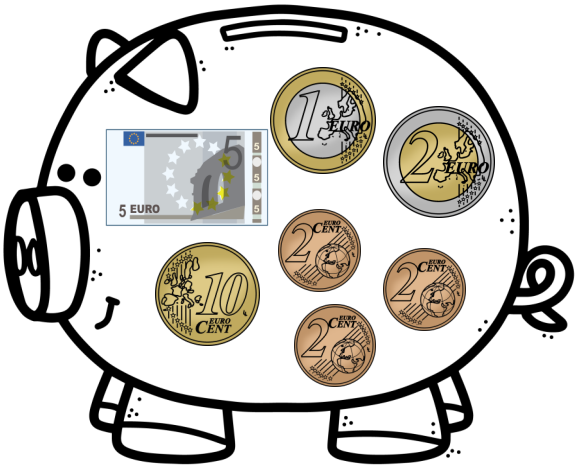

€…… en ……. cent

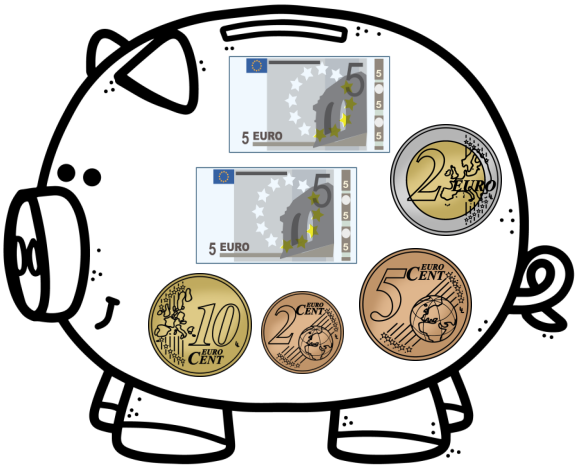

€…… en ……. cent

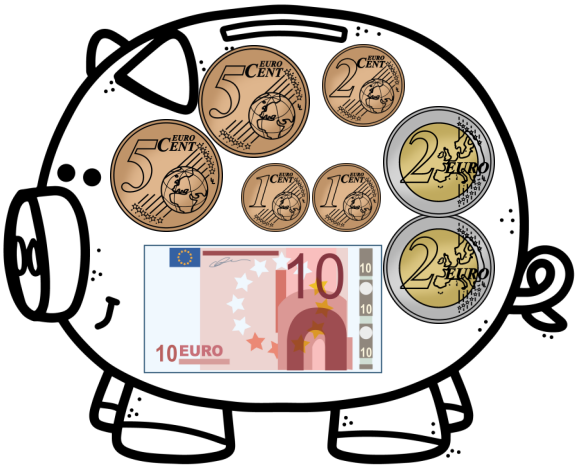

€…… en ……. cent

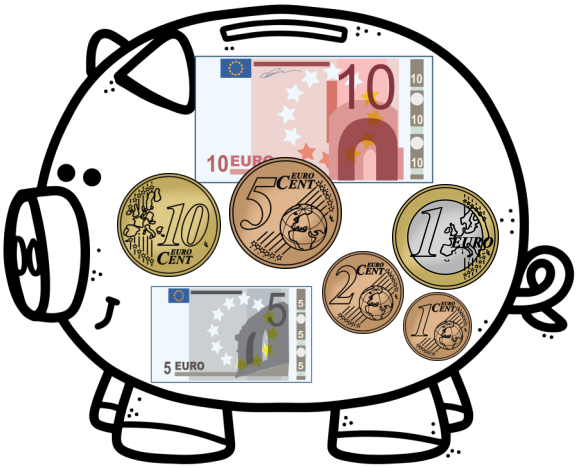

€…… en ……. cent

Tel je even hoeveel geld er telkens in zit?

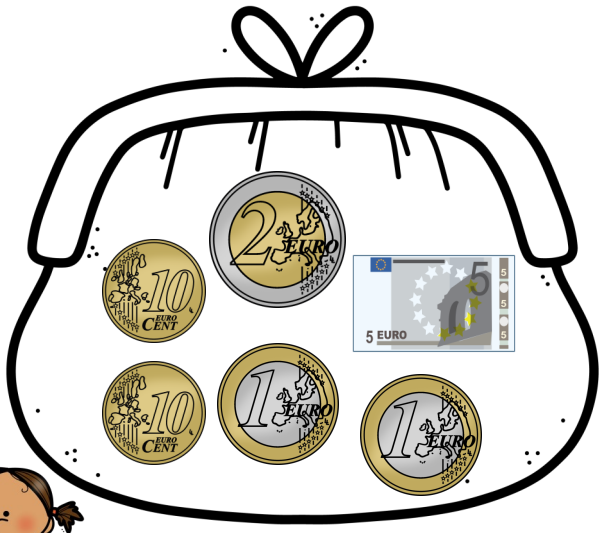

€…… en ……. cent

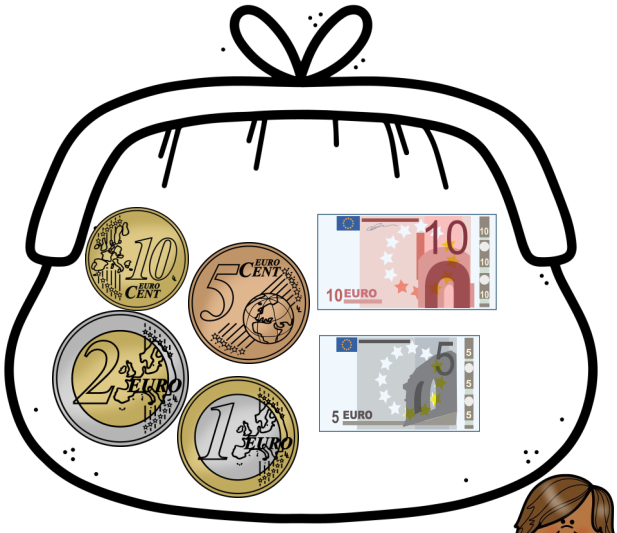

€…… en ……. cent

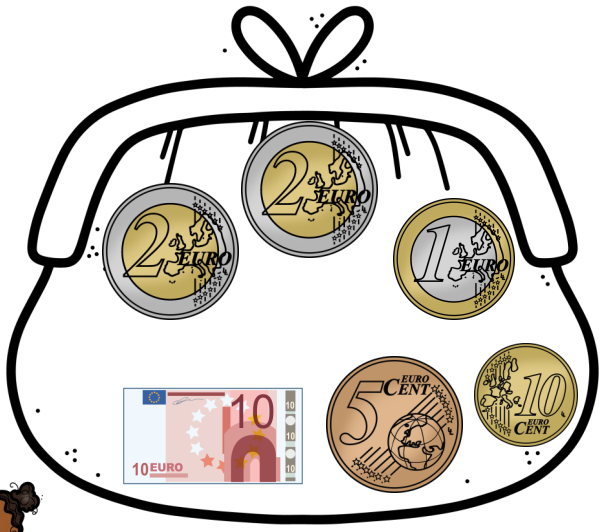

€…… en ……. cent

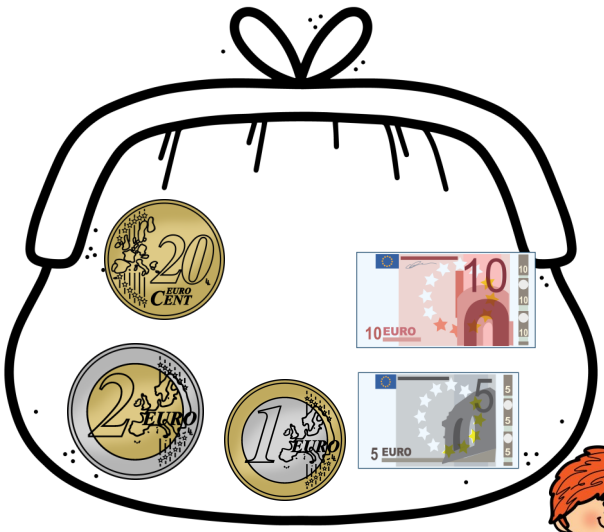

€…… en ……. cent

Tel je even hoeveel geld er telkens in zit?

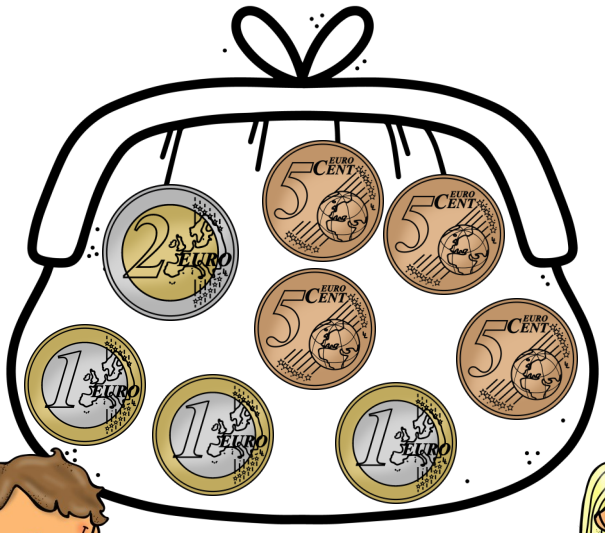

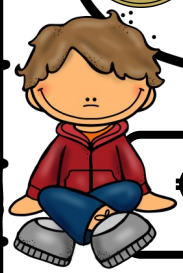

€…… en ……. cent

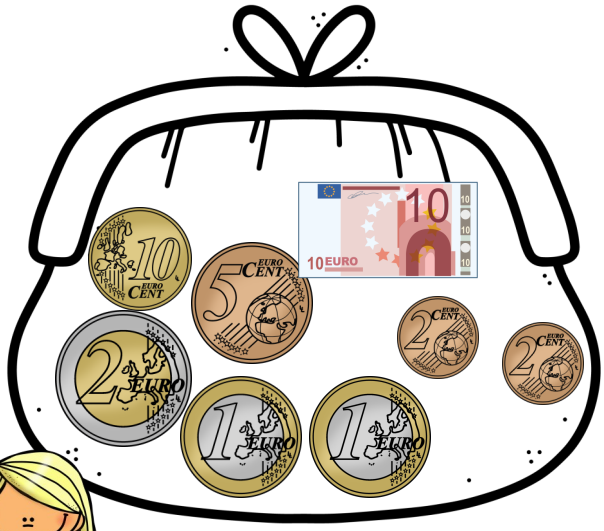

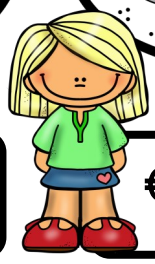

€…… en ……. cent

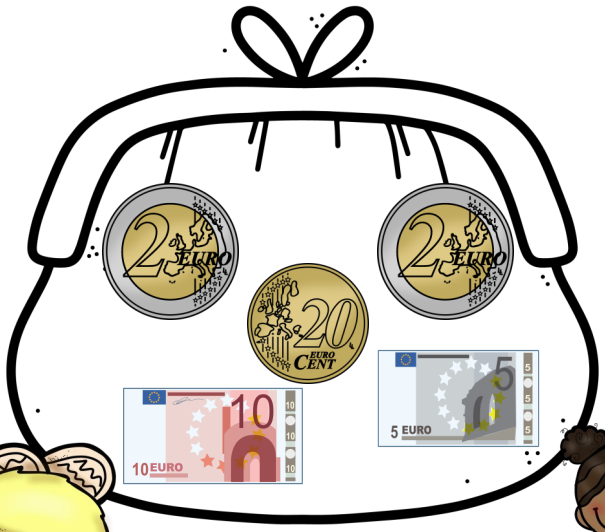

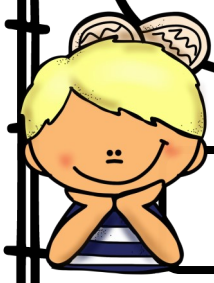

€…… en ……. cent

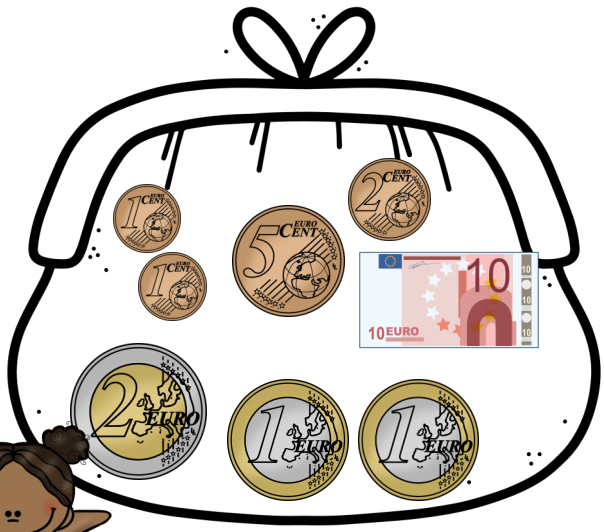

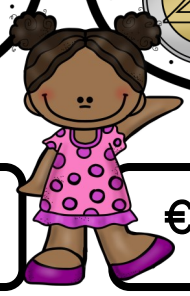

€…… en ……. cent

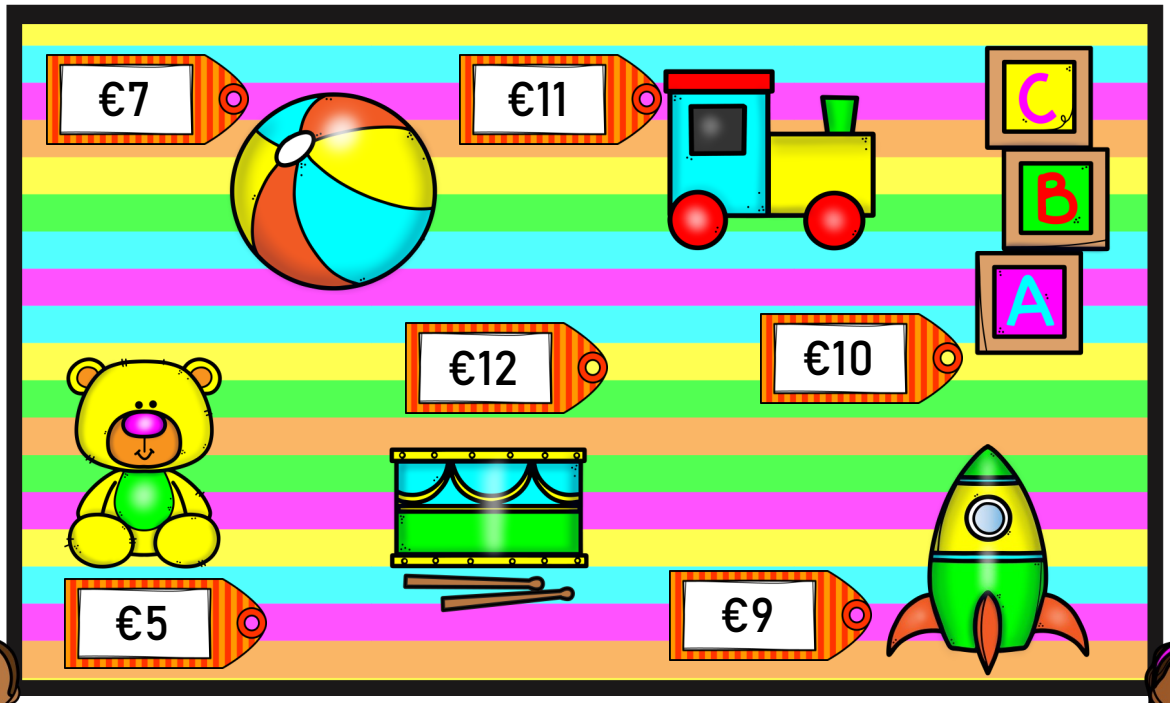

Kijk wat je koopt. Schrijf de bewerking erbij.

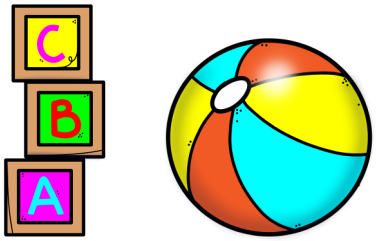

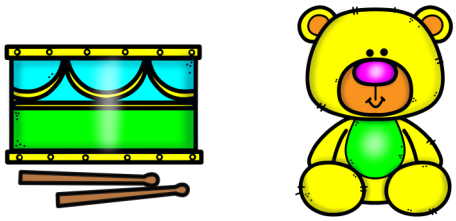

€..... + €..... = € .....

€..... + €..... = € .....

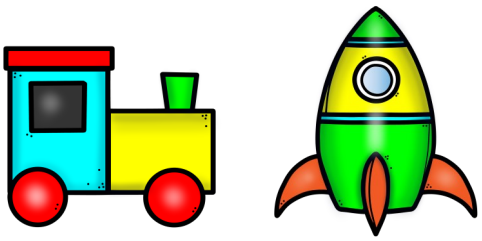

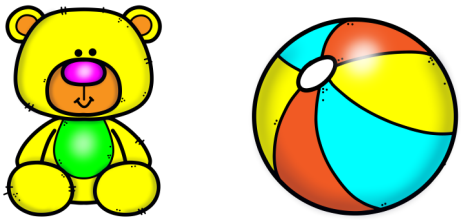

€..... + €..... = € .....

€..... + €..... = € .....

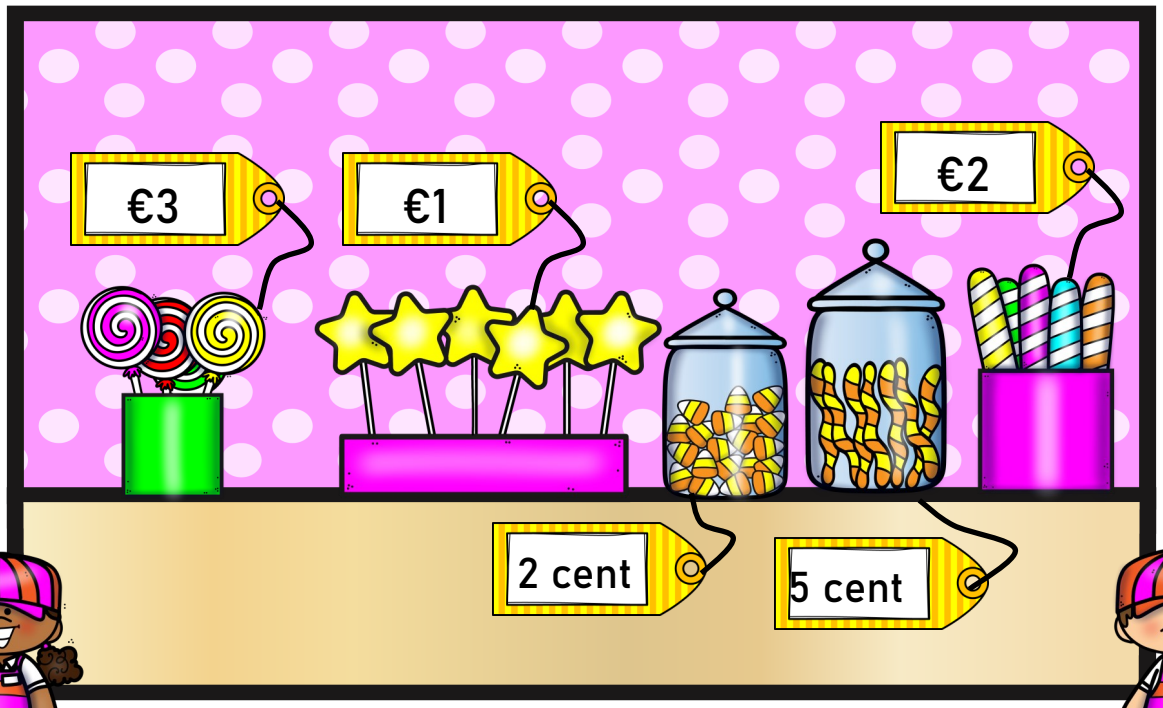

Kijk wat je koopt. Schrijf de bewerking erbij.

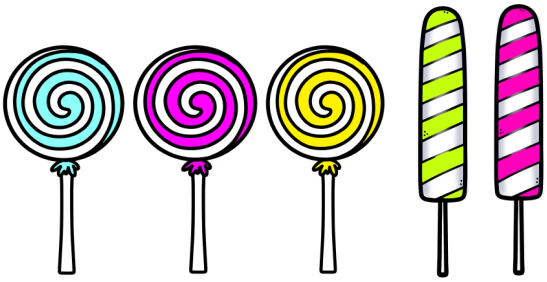

€..... + €..... = € .....

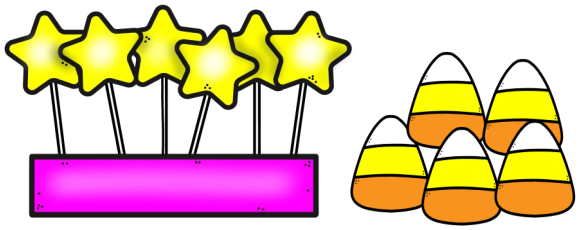

€..... + ...cent = €.....en .....cent

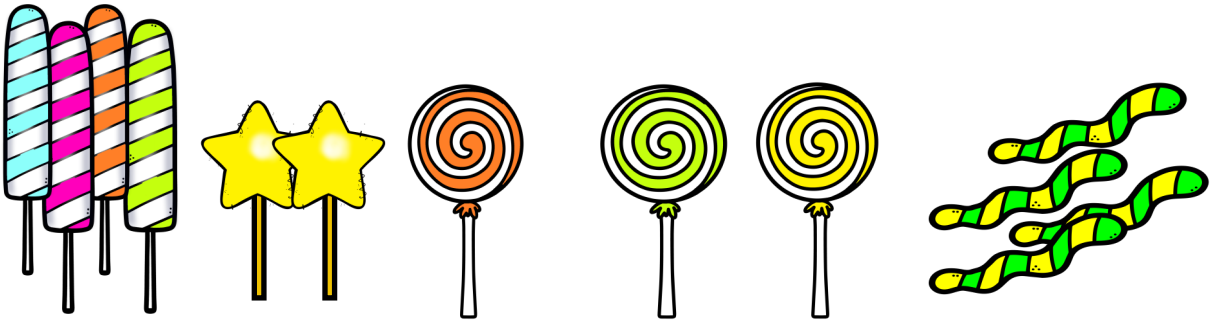

€..... + €.....+ €..... = € .....

€..... + ...cent = €.....en .....cent

Wat krijgen ze terug? Oefen het met geld.

Mien koopt een snoepje.

Ze betaalt met 20 cent.

Hoeveel krijgt ze terug?

..... cent - ..... cent = ... cent

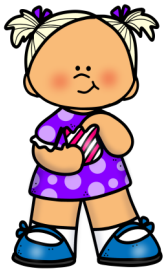

16 cent

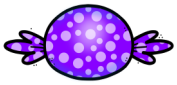

Ben koopt een robot.

Hij betaalt met 20 euro.

Hoeveel krijgt hij terug?

€..... - €..... = €.....

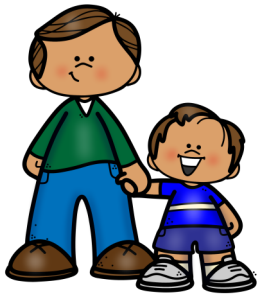

€13

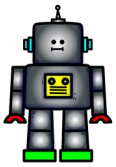

Mira koopt een pop.

Ze betaalt met 10 euro.

Hoeveel krijgt ze terug?

€..... - €..... = €.....

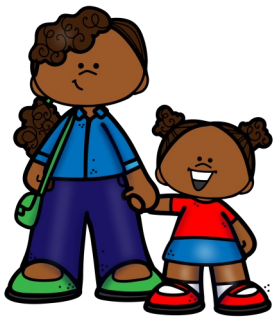

€8

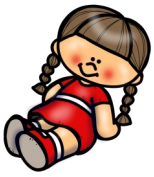

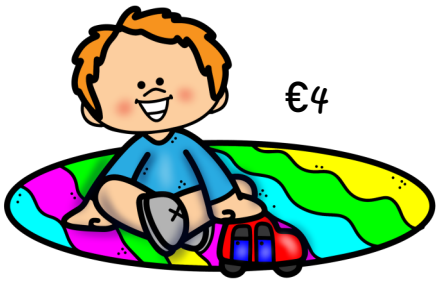

Pim koopt een auto.

Hij betaalt met 20 euro.

Hoeveel krijgt hij terug?

€..... - €..... = €.....

€4

Wat krijgen ze terug? Oefen het met geld.

Papa gaat naar de doe-het-zelf-zaak.

Hij koopt een tang en betaalt met €20.

Hoeveel krijgt hij terug?

€..... - €..... = €.....

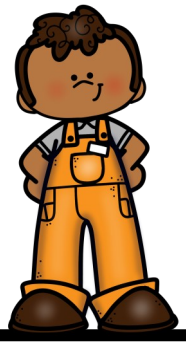

€14

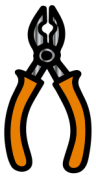

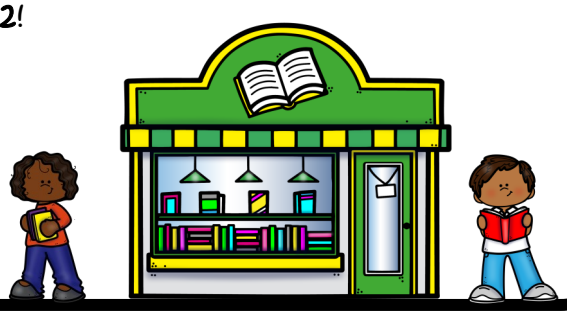

Wat een leuk boek voor maar €12!

Ik geef 15 euro.

Hoeveel krijg ik terug?

€..... - €..... = €.....

Mama koopt een prach-tig boeket.

Ze betaalt met 20 euro.

Hoeveel krijgt ze terug?

€..... - €..... = €.....

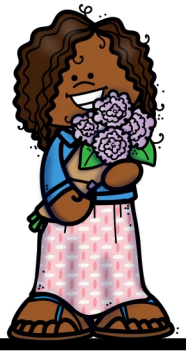

€18

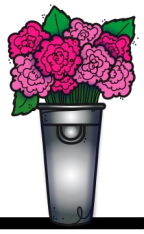

Bas koopt 3 lolly's.

Hij betaalt met 10 cent.

Hoeveel krijgt hij terug?

.....cent - .....cent = ...cent

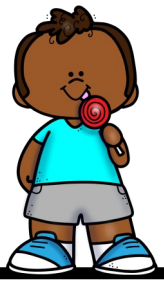

2 cent

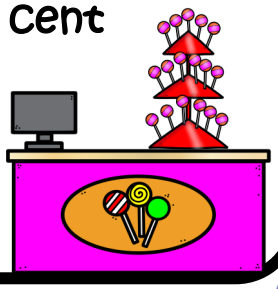

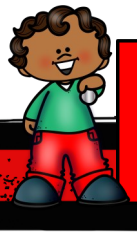

Opdrachtkaarten: Leg het gevraagde bedrag.

euro | cent

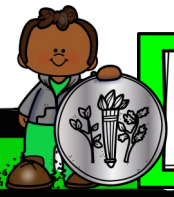

€12 en 5 cent

euro | cent

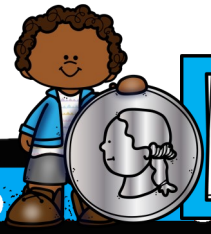

€9 en 20 cent

euro	cent

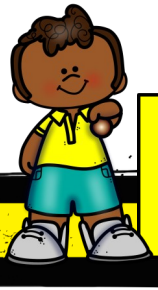

€14 en 9 cent

euro	cent

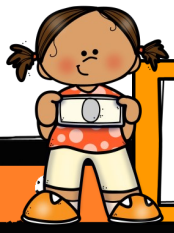

€8 en 17 cent

euro | cent

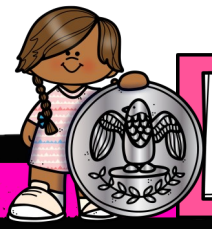

€11 en 3 cent

euro | cent

€19 en 6 cent

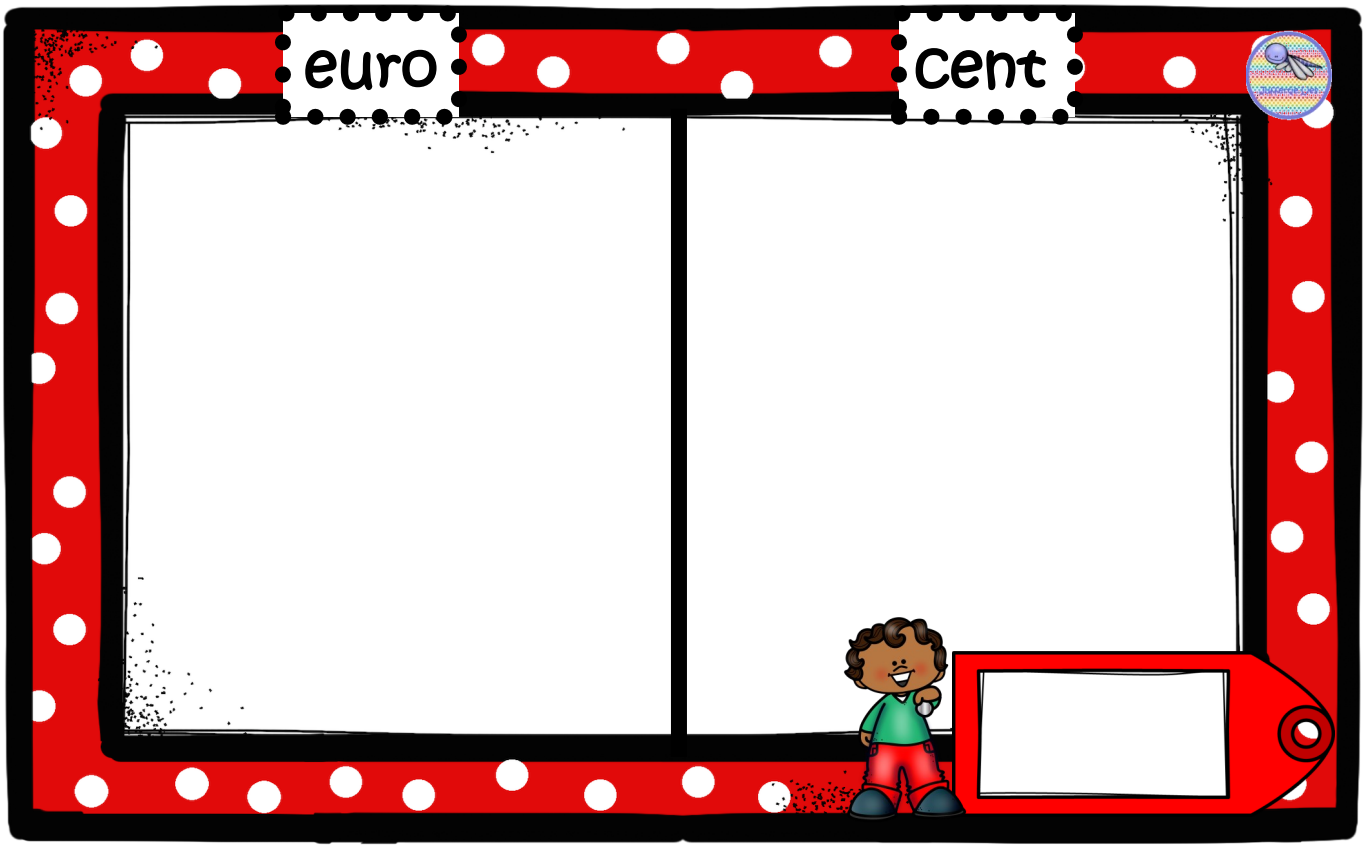

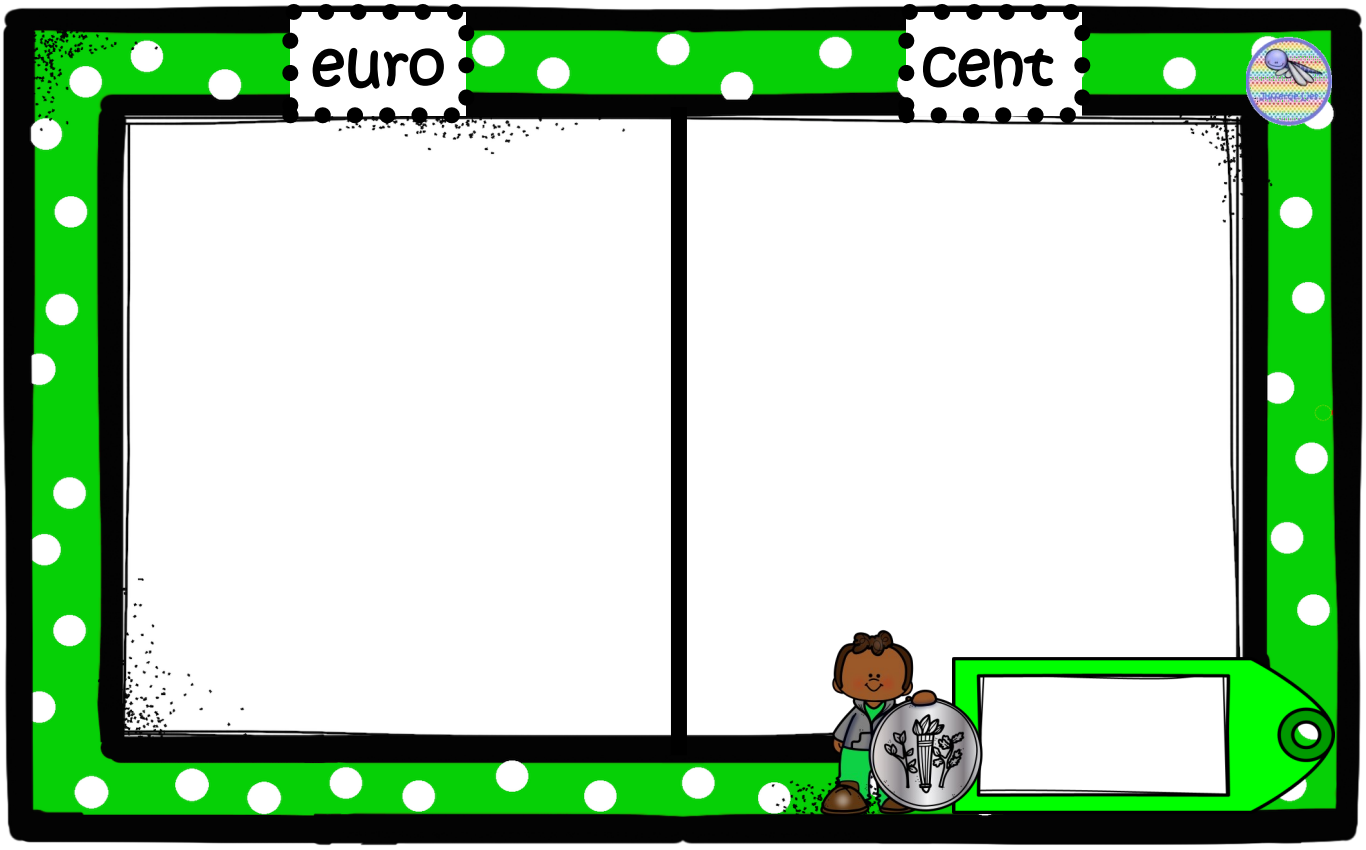

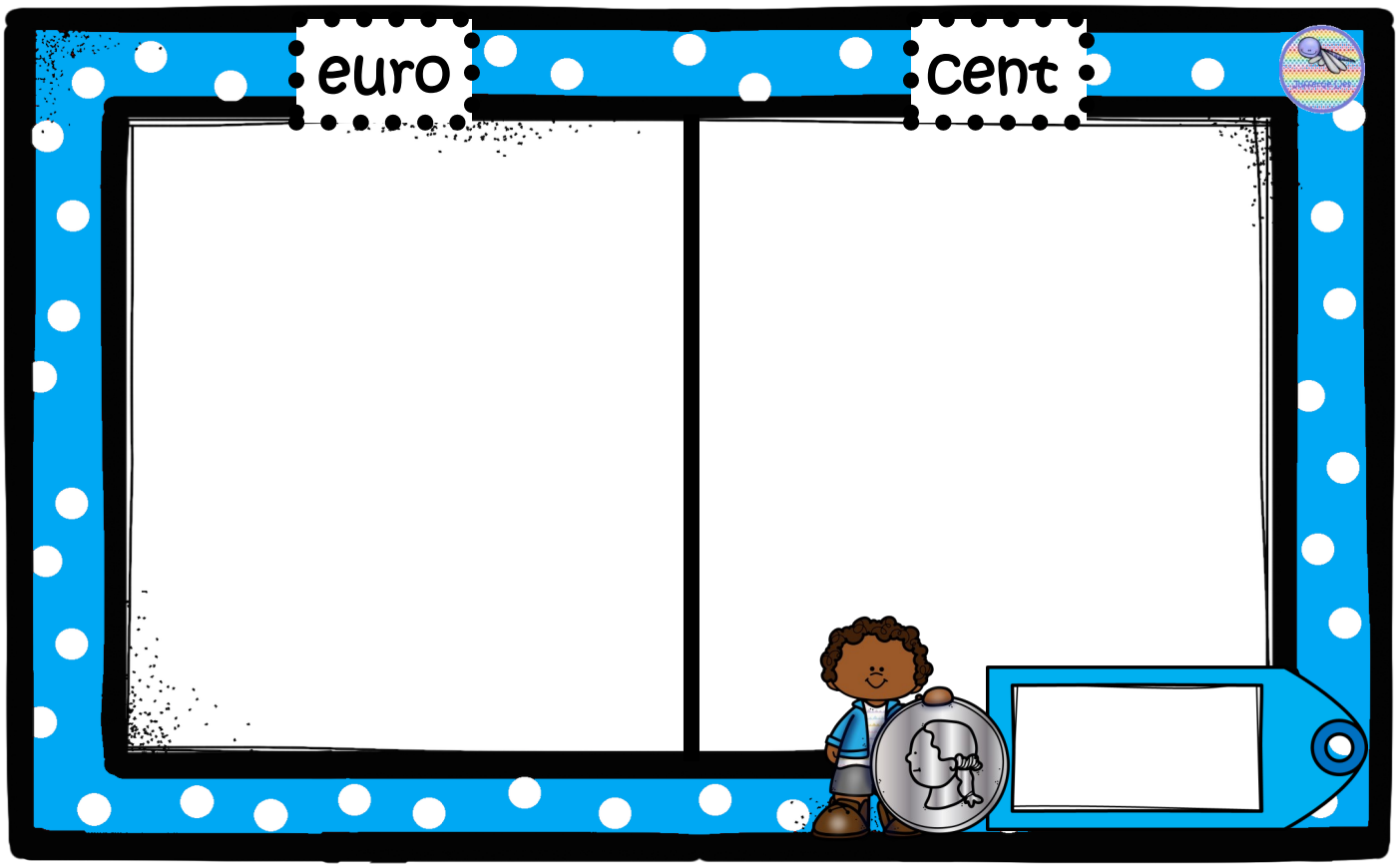

Lege opdrachtkaarten: Leg het gevraagde bedrag.

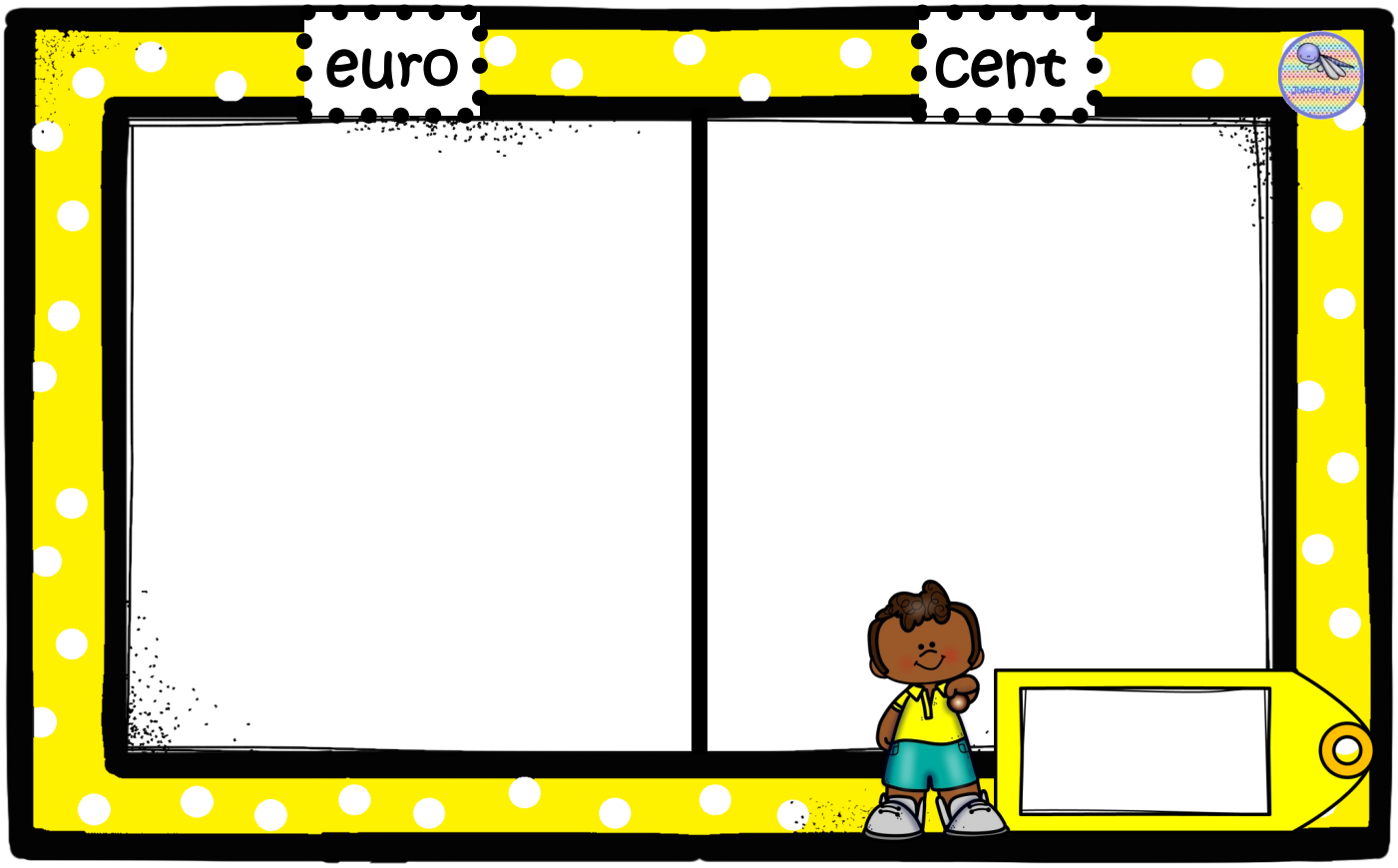

euro
cent

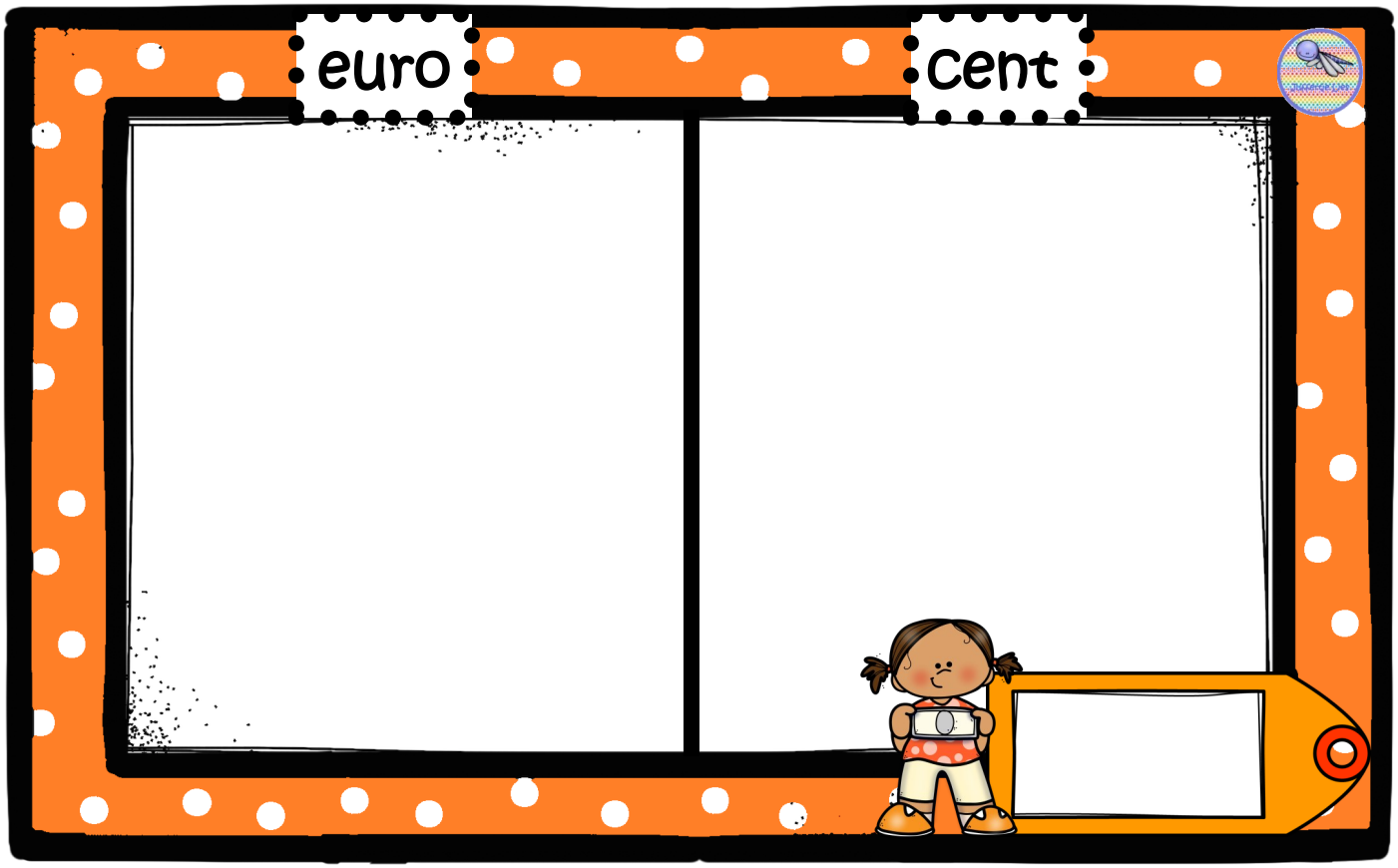

euro
cent

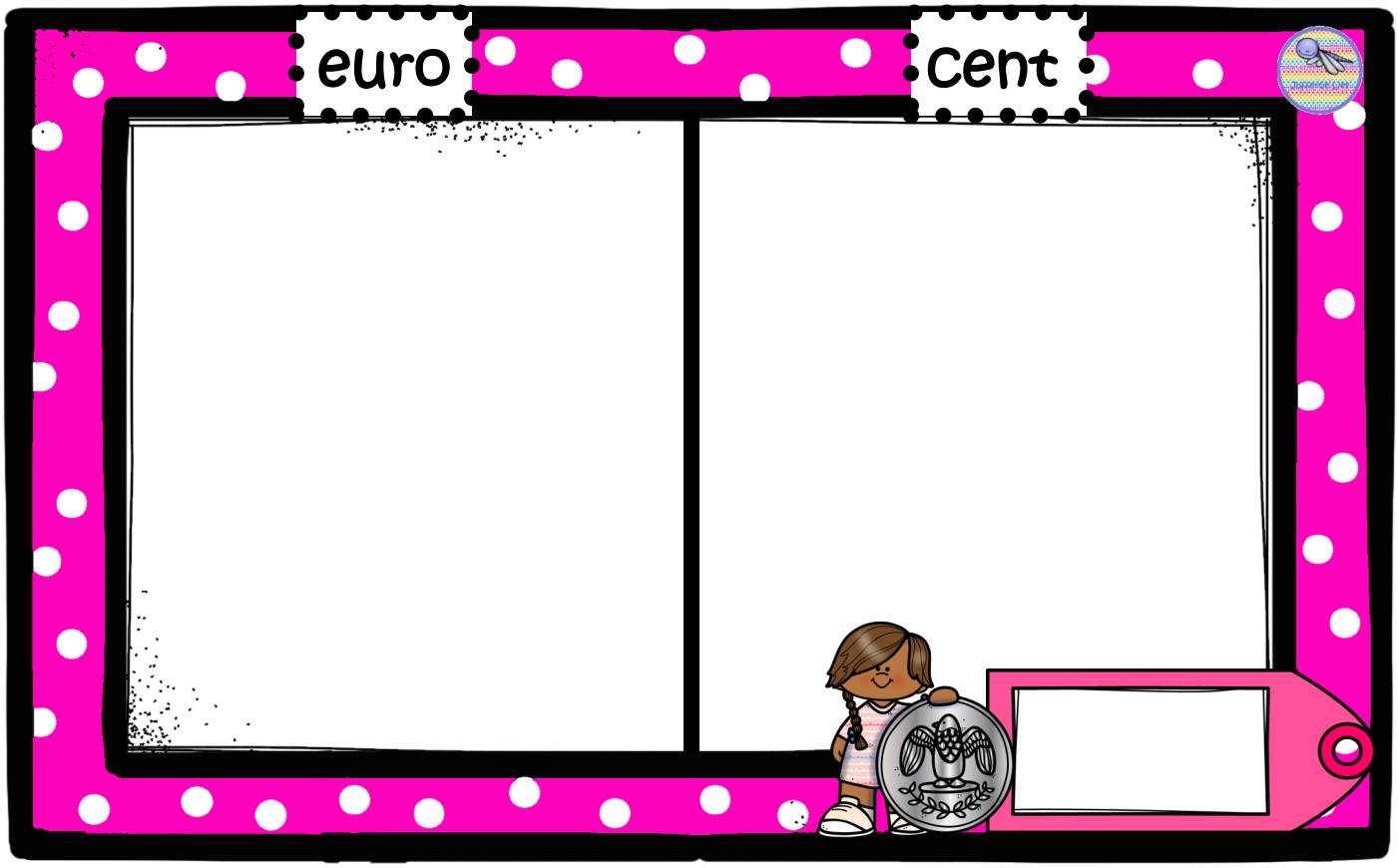

euro
cent

euro
cent

Tijd

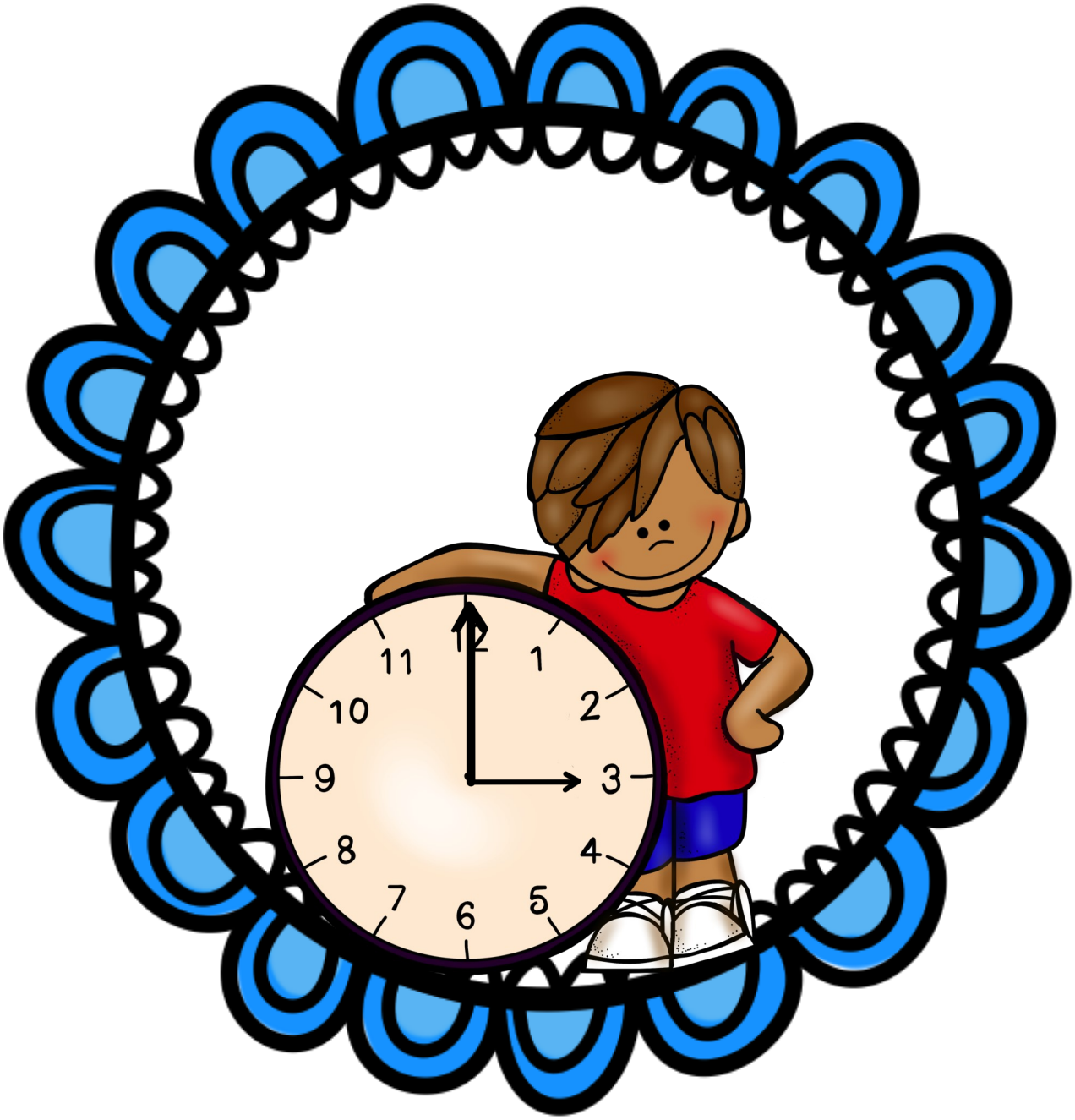

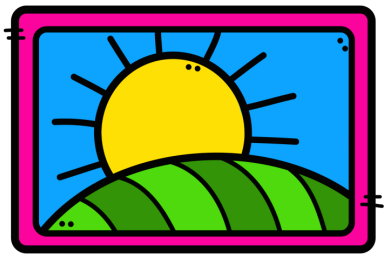

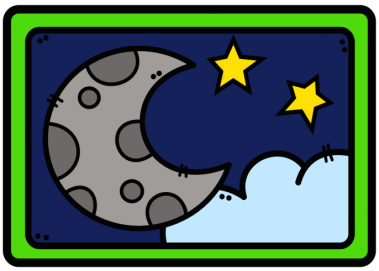

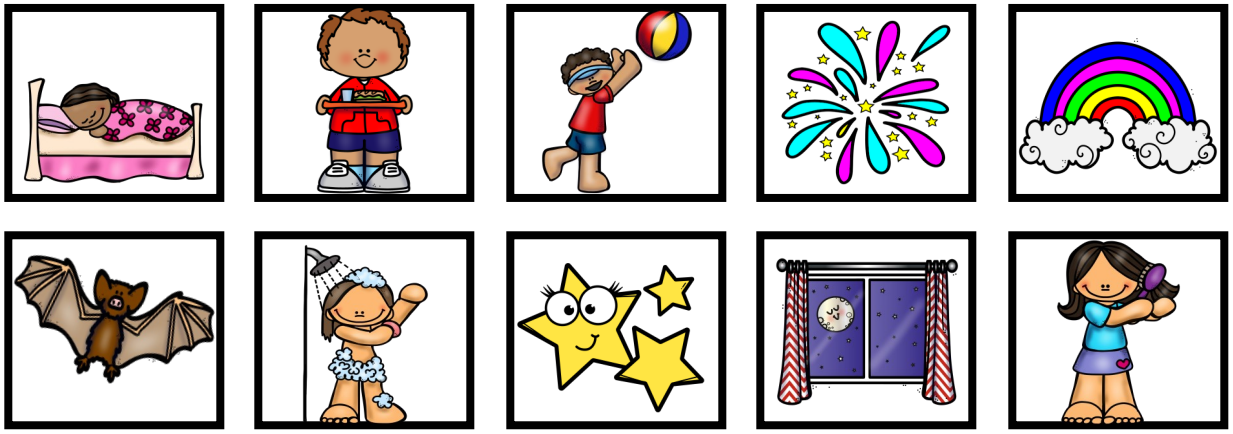

Waar past het plaatje? Bij dag of nacht?

Hoe laat is het?

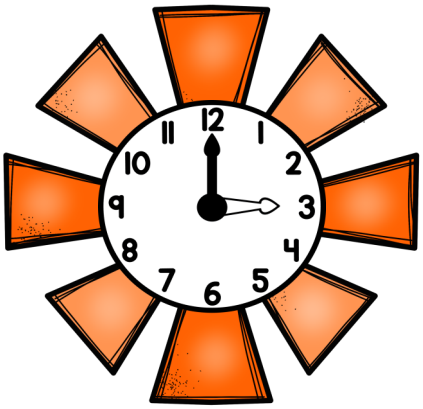

Het is .....

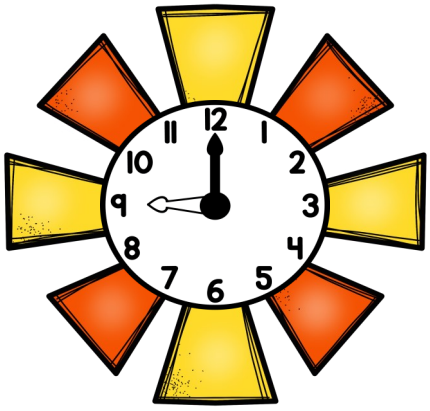

Het is .....

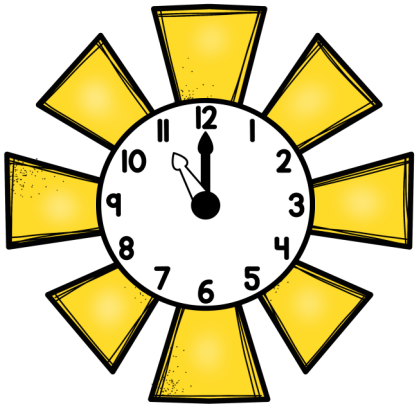

Het is .....

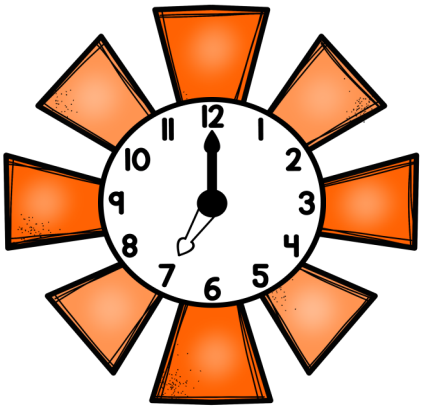

Het is .....

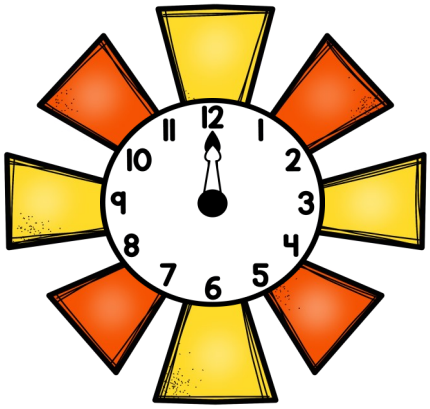

Het is .....

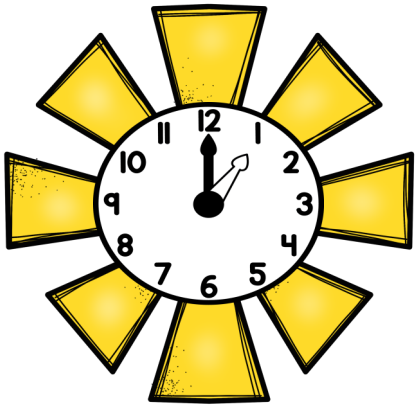

Het is .....

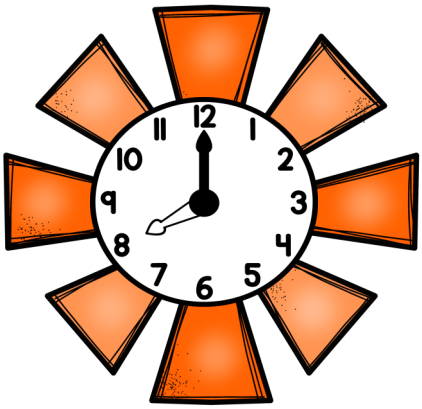

Het is .....

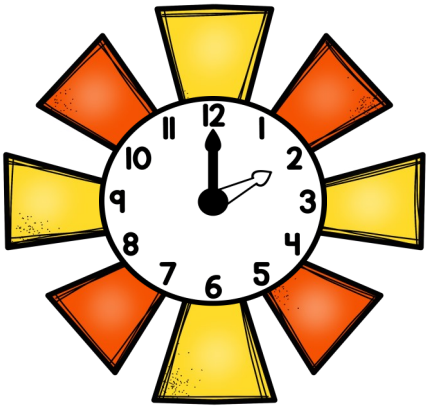

Het is .....

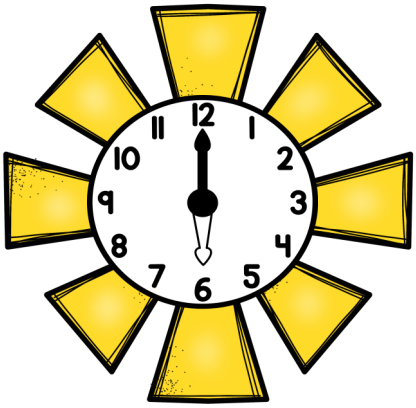

Het is .....

Hoe laat is het?

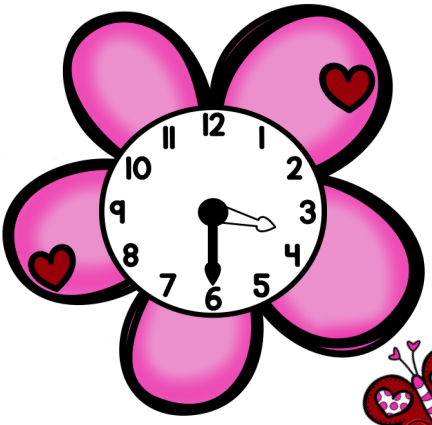

Het is .....

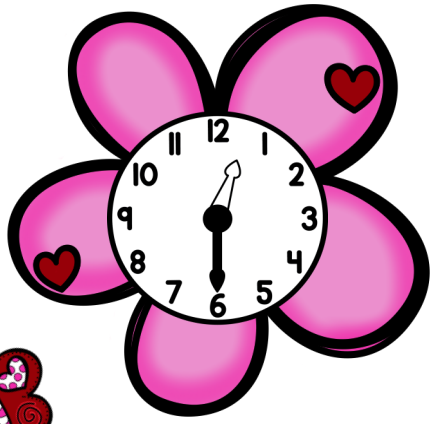

Het is .....

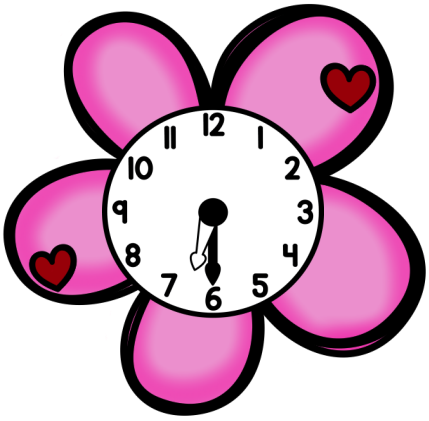

Het is .....

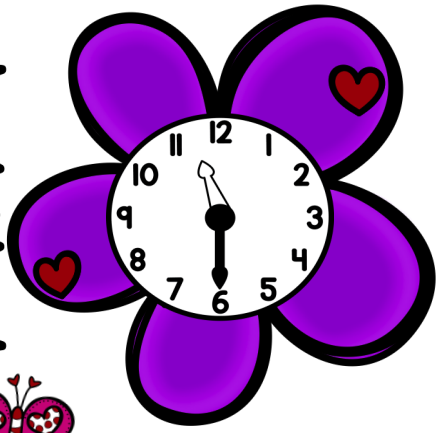

Het is .....

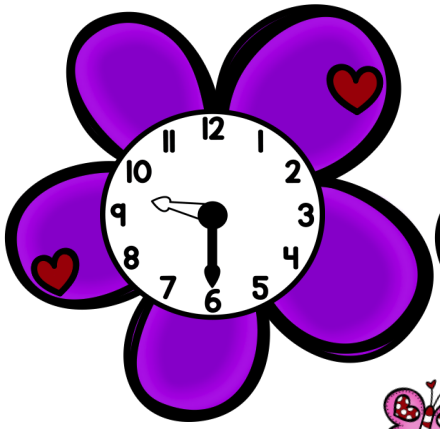

Het is .....

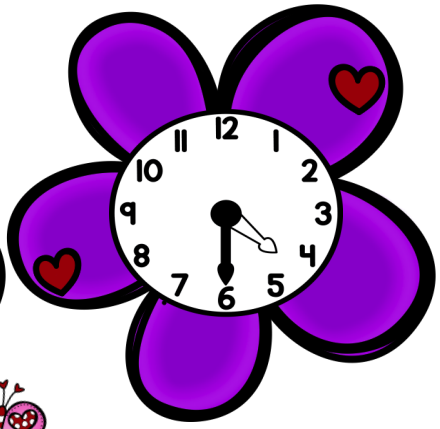

Het is .....

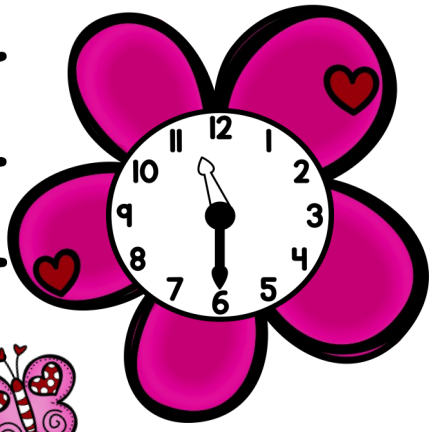

Het

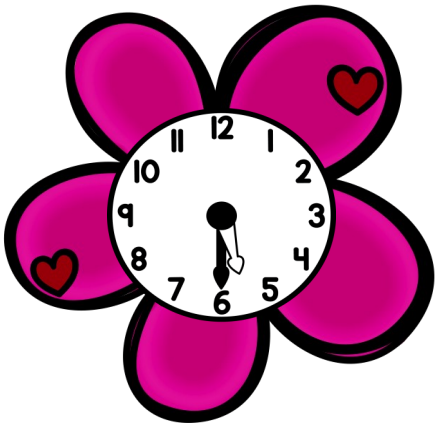

Het is .....

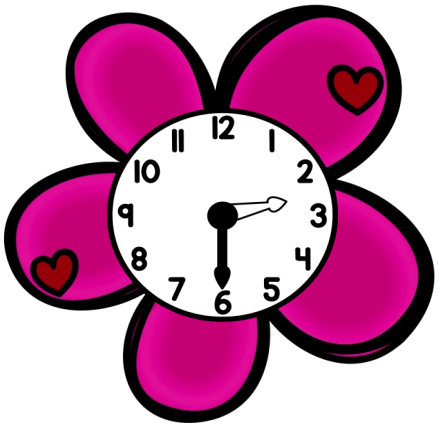

Het is .....

Zet de wijzers op de klokken.

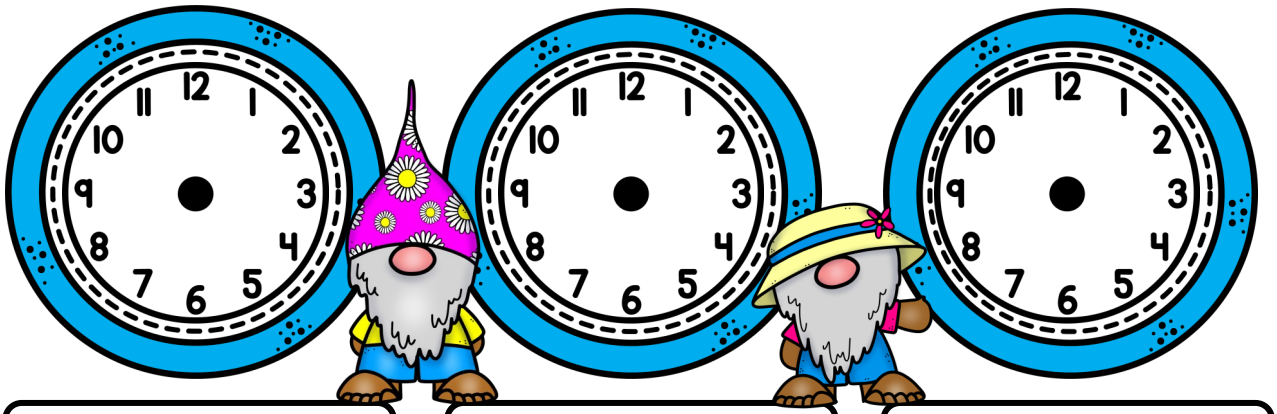

Het is half 9.

Het is half 4.

Het is half 12.

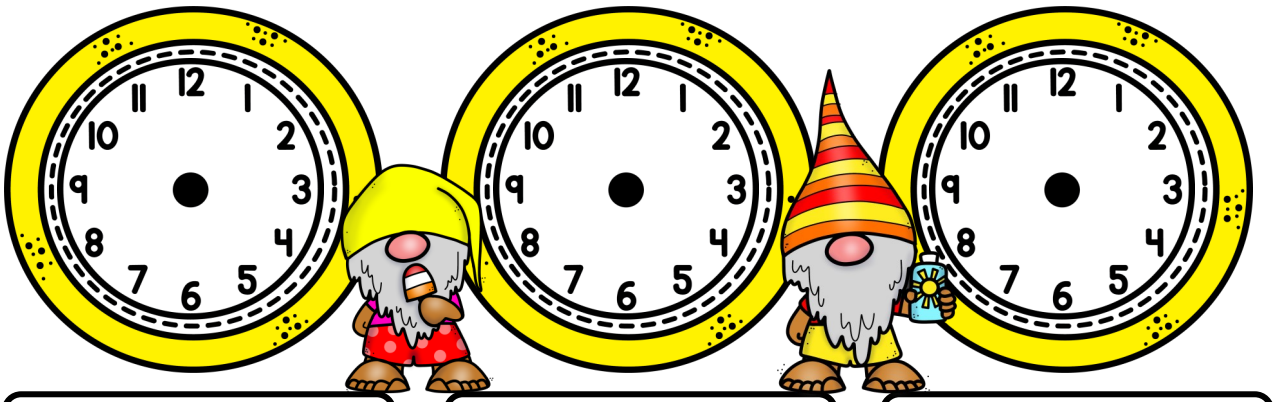

Het is half 5.

Het is half 2.

Het is half 10.

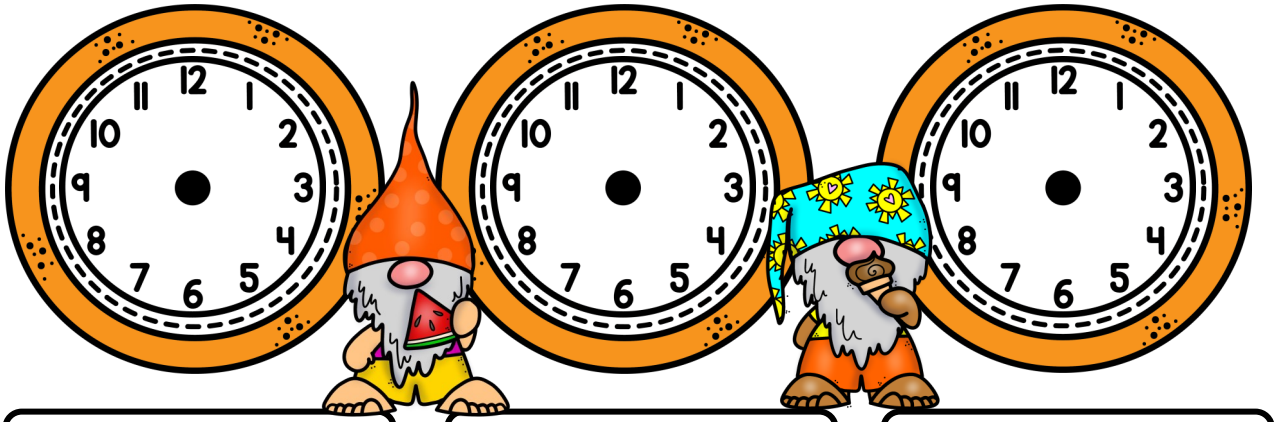

Het is half 3.

Het is half 8.

Het is half 11.

Zet de wijzers op de klokken.

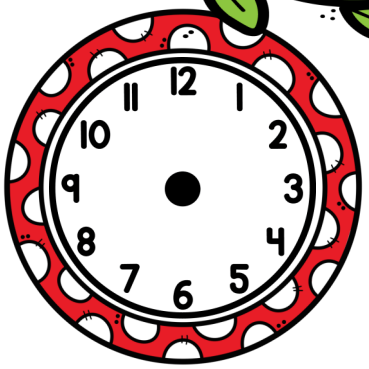

Het is half 2.

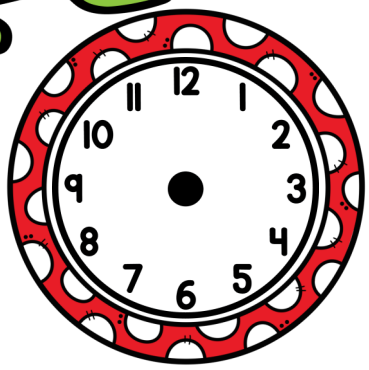

Het is half 11.

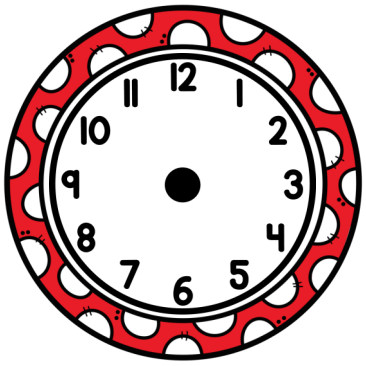

Het is half 6.

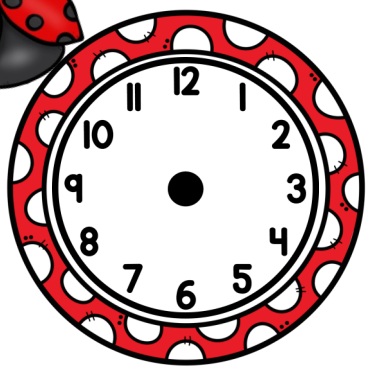

Het is half 9.

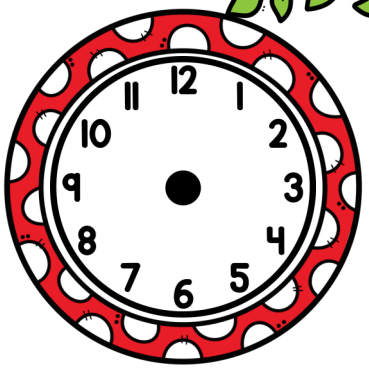

Het is half 12.

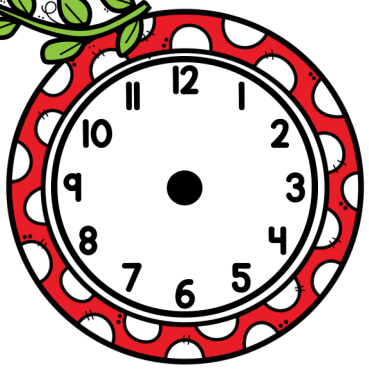

Het is half 1.

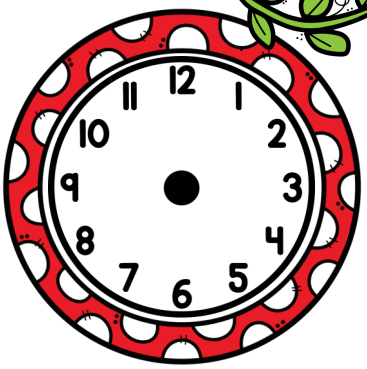

Het is half 7.

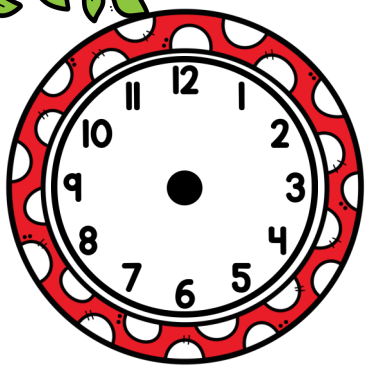

Het is half 10.

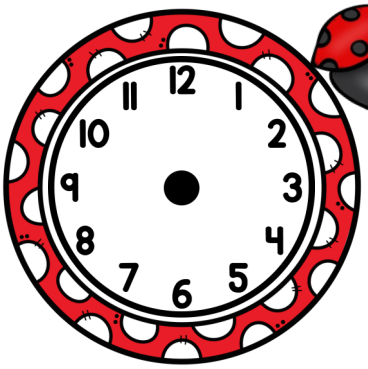

Het is half 3.

Zet de wijzers op de klokken.

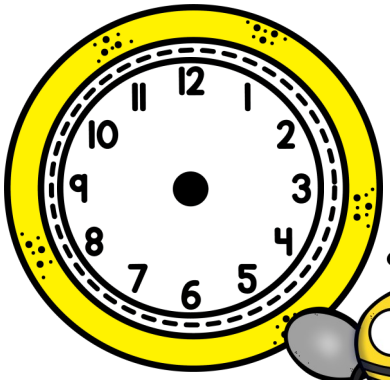

Het is 12 uur.

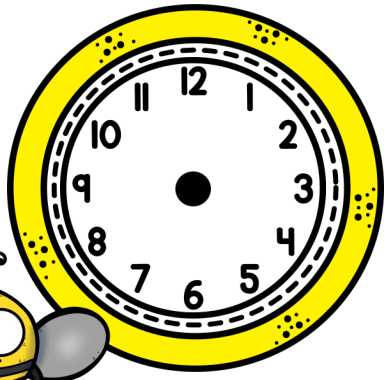

Het is half 9.

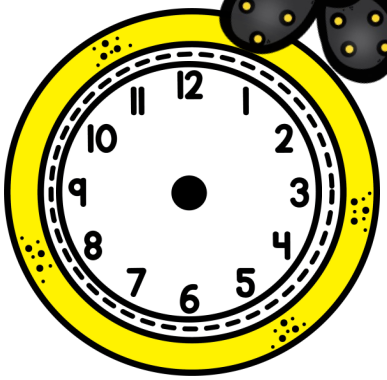

Het is half 2.

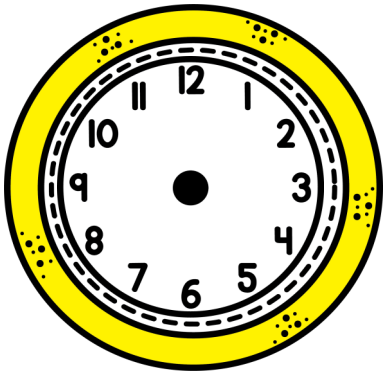

Het is half 7.

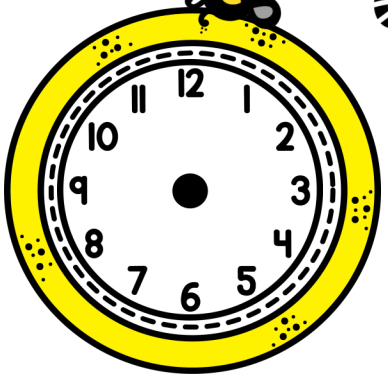

Het is 10 uur.

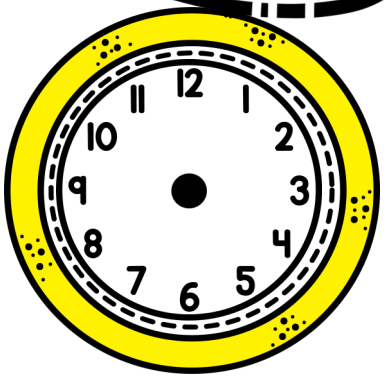

Het is 3 uur.

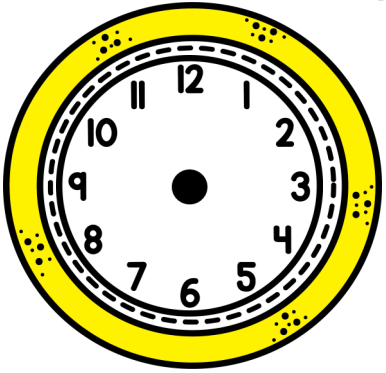

Het is half 1.

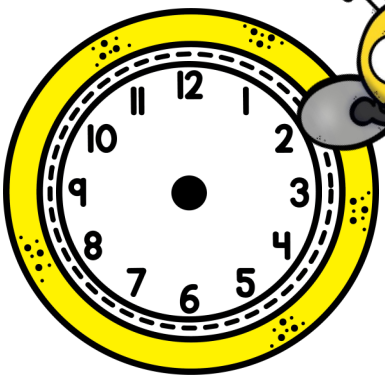

Het is 5 uur.

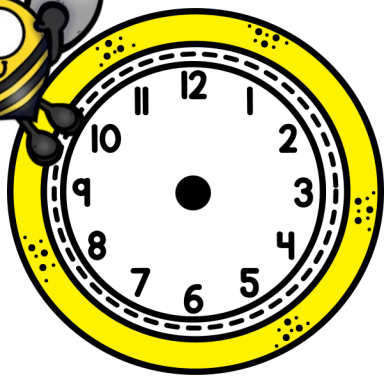

Het is half 6.

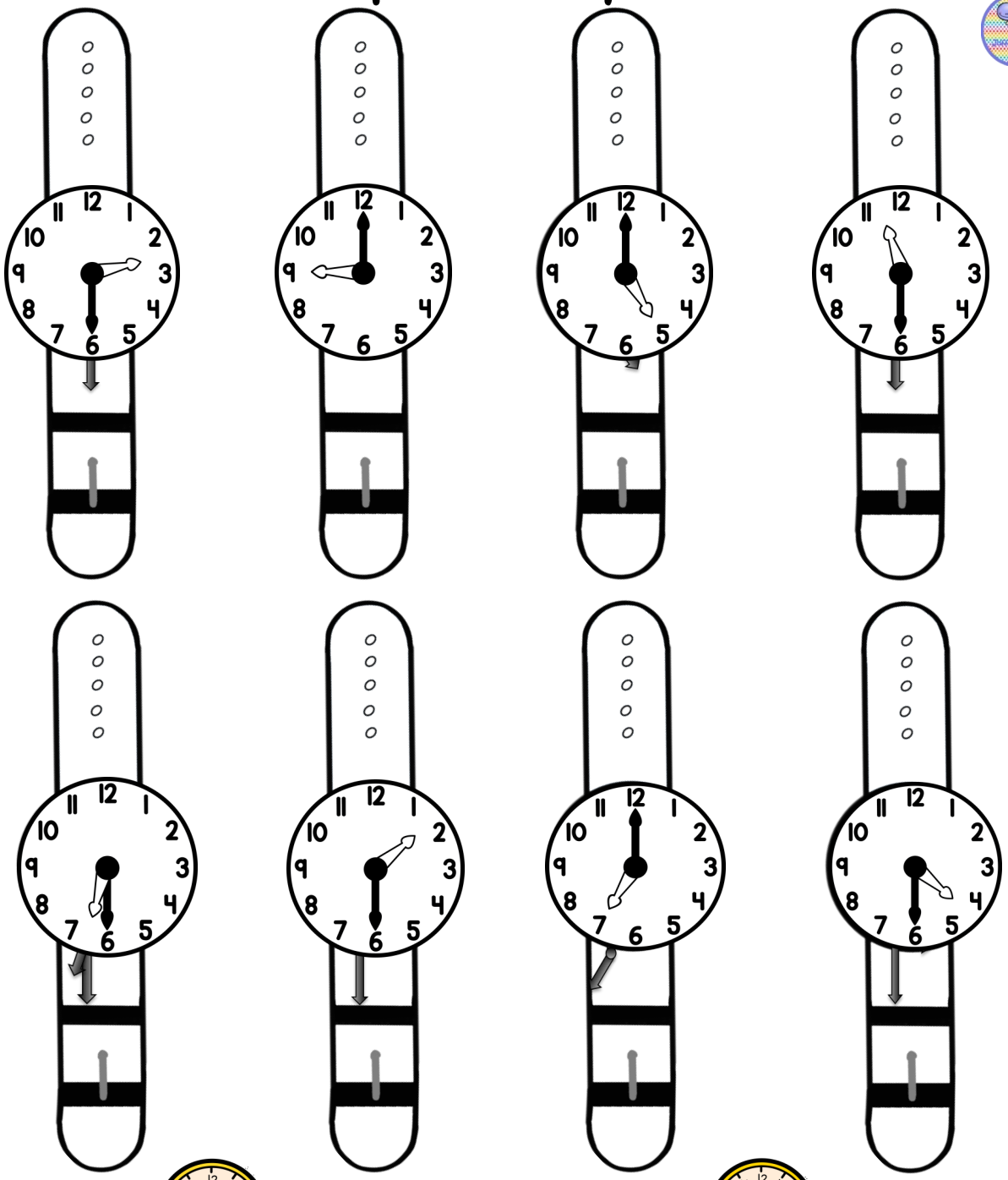

Kleur de klokken.

- Kleur 7 uur groen.
- Kleur half 12 geel.
- Kleur half 2 blauw.
- Kleur half 5 blauw.
- Kleur 9 uur paars.
- Kleur 5 uur oranje.
- Kleur half 7 wit.
- Kleur half 3 grijs.

Mijn ochtend: Zet het uur op de klok.

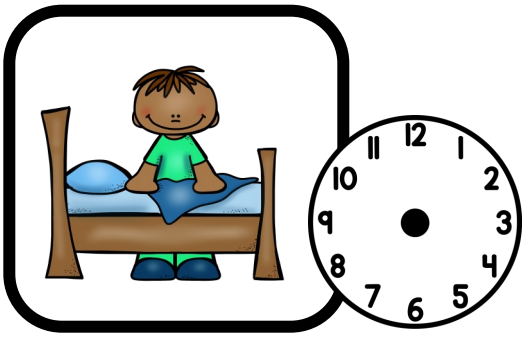

Ik sta op om 7 uur.

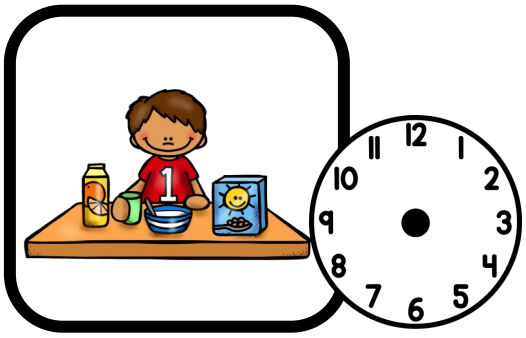

Ik eet om half 8.

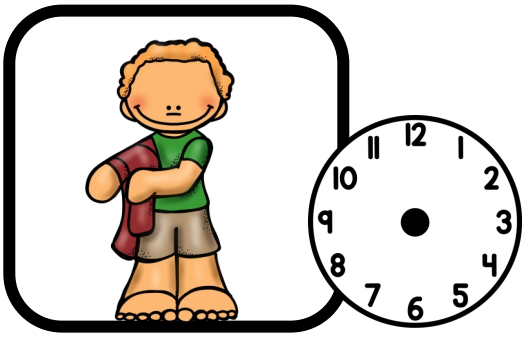

Ik kleed me aan om 8 uur.

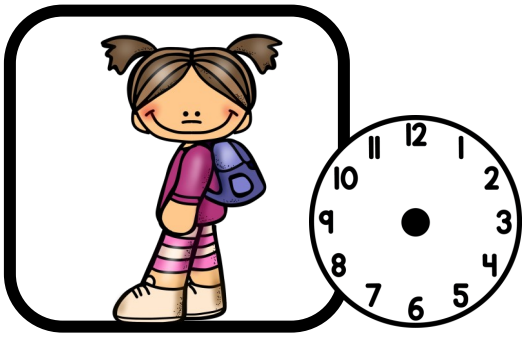

Het is half 9. Naar school!

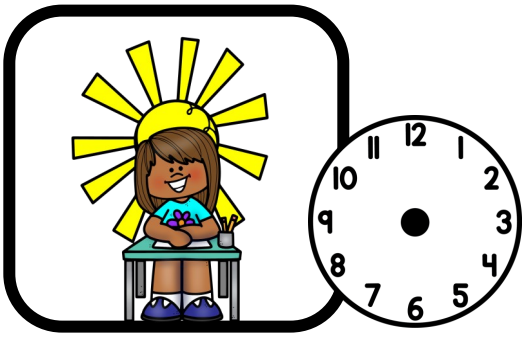

Om 9 uur start de les.

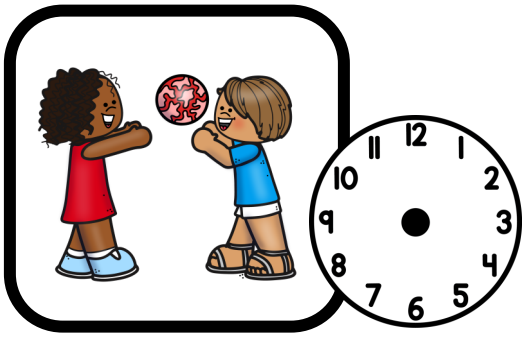

Half 11...Joepie! Speeltijd!

Na schooltijd: Zet het uur op de klok.

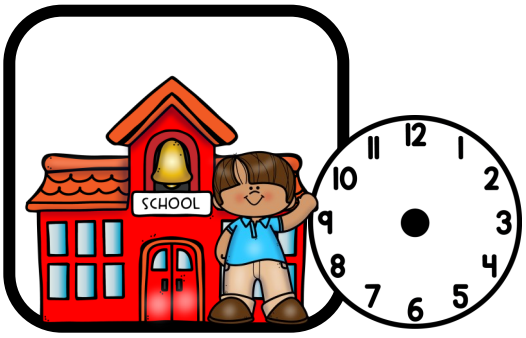

Tringggg! Half 4...De school is uit!

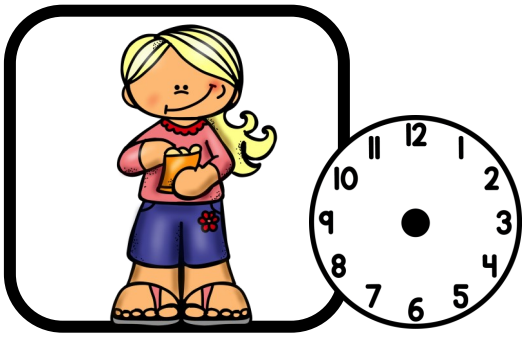

Ik heb honger na school. Om 4 uur eet ik nog een snack.

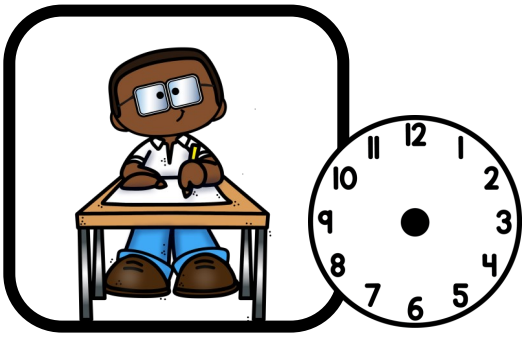

Ik maak meteen mijn huis-werk. Op de klok staat 5 uur.

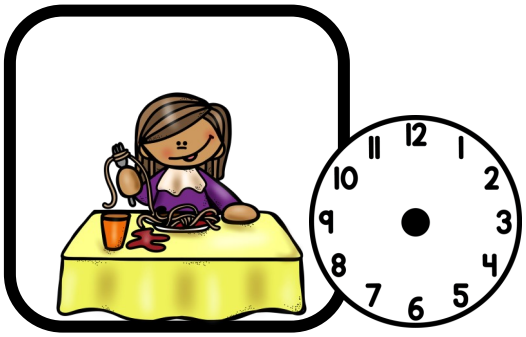

Het is half 6. Tijd om te eten! Smakelijk!

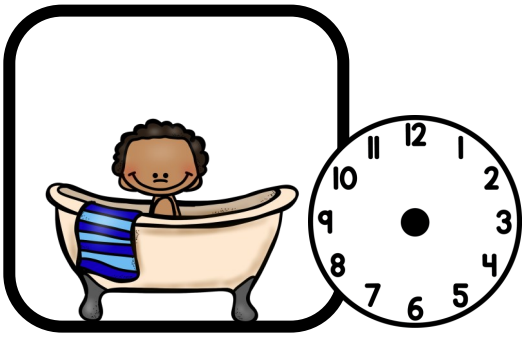

Om half 7 neem ik een bad. Soms ga ik in de douche.

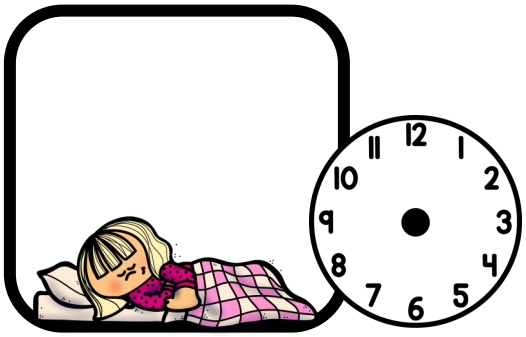

Na 7 uur is het bijna tijd om te gaan slapen!

De tijd: woordzoeker.

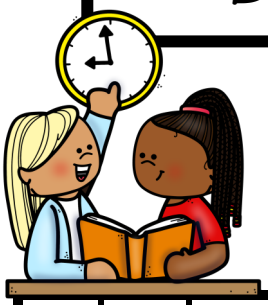

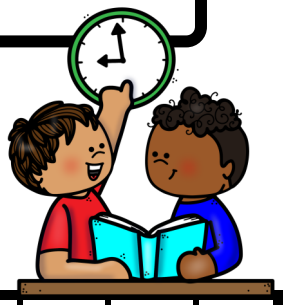

m	h	z	a	t	e	r	d	a	g
a	g	b	r	z	s	l	w	t	d
a	v	k	l	o	k	j	o	k	o
n	w	p	d	n	m	t	e	a	n
d	i	n	s	d	a	g	n	l	d
a	h	f	j	a	a	r	s	e	e
g	r	l	b	g	n	m	d	n	r
v	a	f	n	e	d	u	a	d	d
w	v	r	i	j	d	a	g	e	a
z	k	h	p	w	e	e	k	r	g

- ☐ maandag
- ☐ vrijdag
- ☐ maand
- ☐ dinsdag
- ☐ zaterdag
- ☐ jaar
- ☐ woensdag
- ☐ zondag
- ☐ kalender
- ☐ donderdag
- ☐ week
- ☐ klok

De tijd: De dagen van de week.

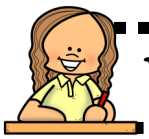

Vul de dagen aan en teken de symbooltjes.

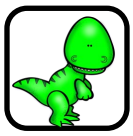

maandag

_____ dag

_____ dag

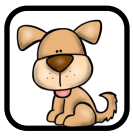

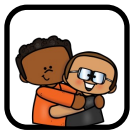

donder dag

_____ dag

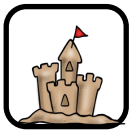

zater dag

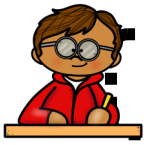

_____ dag

Vul in.

Vandaag is het ..... dag.

Gisteren was het ..... dag.

Eergisteren was het ..... dag.

Morgen is het ..... dag.

Overmorgen is het ..... dag.

De tijd: De dagen van de week.

1

2

3

4

5

6

7

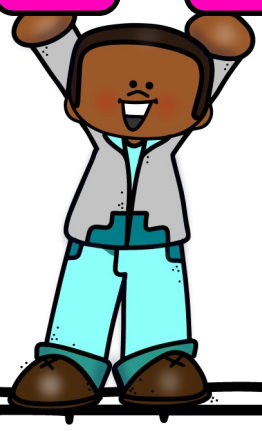

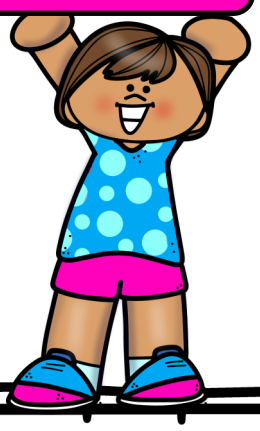

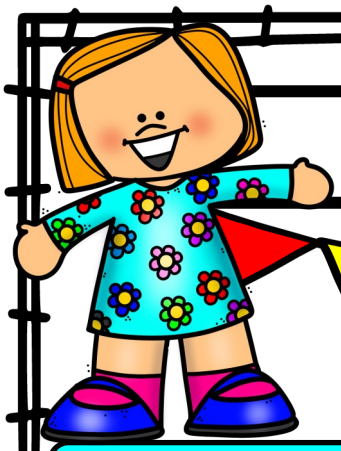

Welke dag ontbreekt?

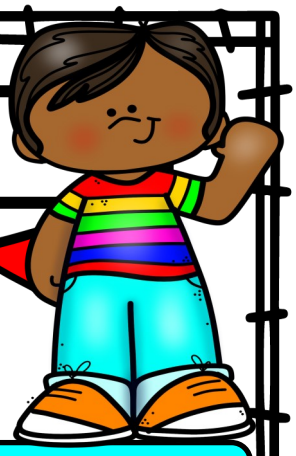

zaterdag	zondag	
woensdag	donderdag	
maandag	dinsdag	
donderdag	vrijdag	
vrijdag	zaterdag	
zondag	maandag	
dinsdag	woensdag	

Welke dag ontbreekt?

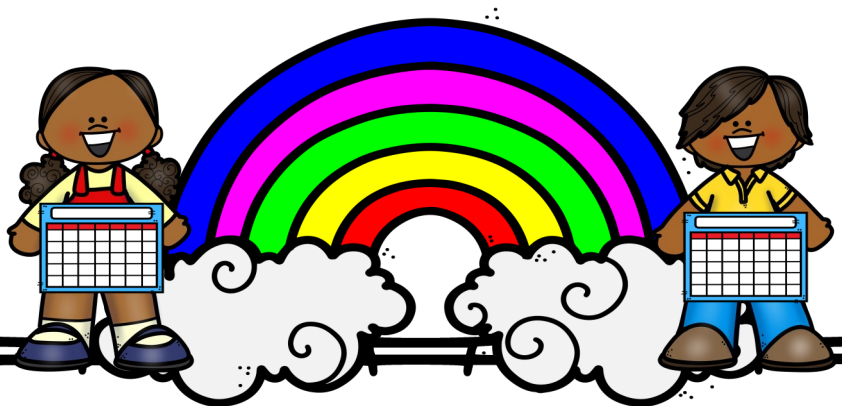

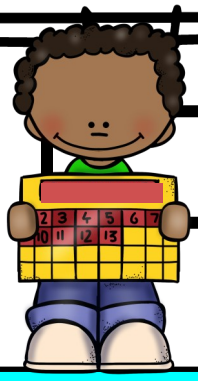

woensdag		vrijdag
vrijdag		zondag
maandag		woensdag
donderdag		zaterdag
zaterdag		maandag
zondag		dinsdag
dinsdag		donderdag

De tijd: Welke dag komt er na?

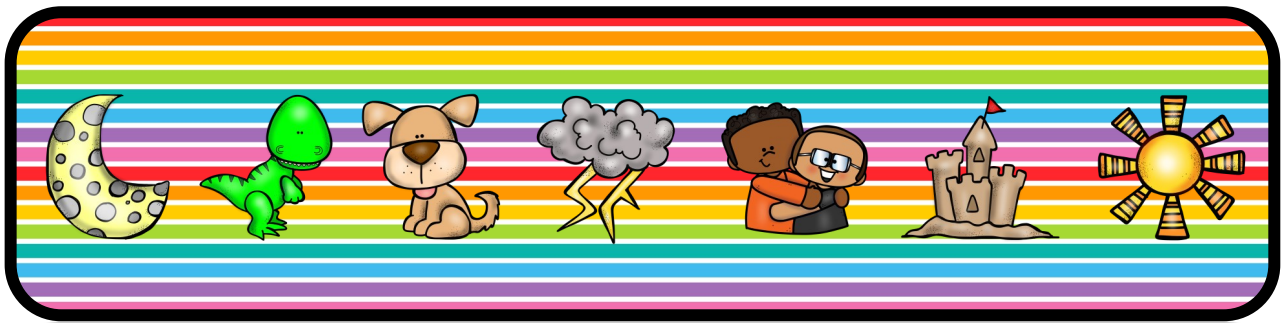

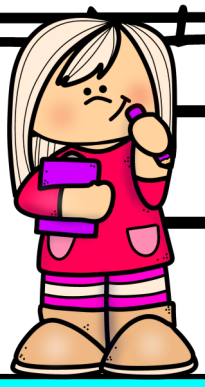

woensdag →

zondag →

vrijdag →

dinsdag →

zaterdag →

maandag →

donderdag →

De tijd: Welke dag komt er voor?

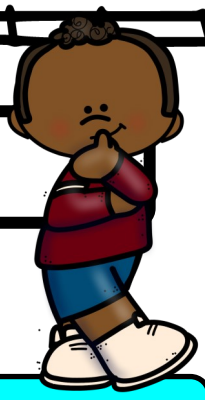

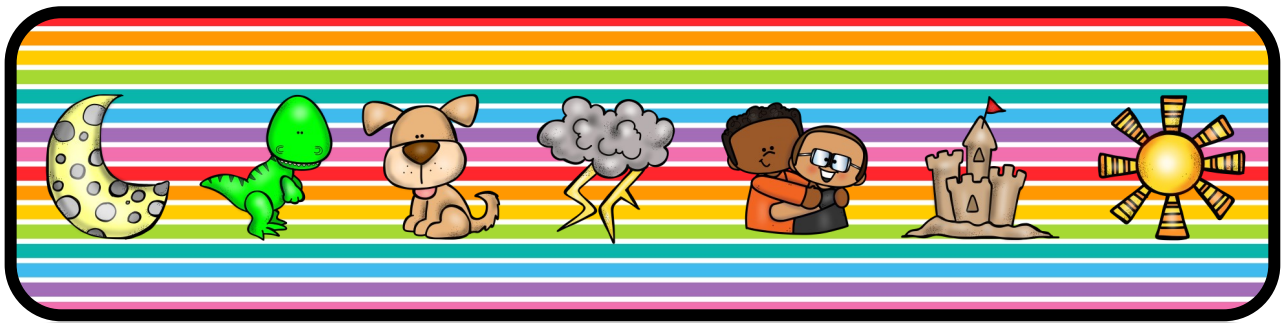

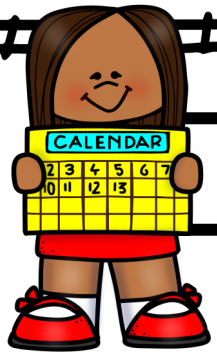

vrijdag

maandag

woensdag

zaterdag

dinsdag

donderdag

zondag

Welke dag ben ik?

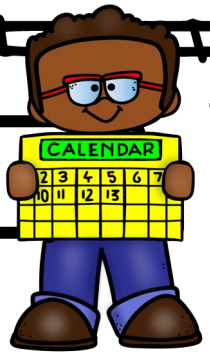

Ik moet maar een halve dag naar school.

Op deze dag start de nieuwe week.

De laatste dag van de week.

Deze dag komt na woensdag.

Welke dag komt voor zondag?

De dag net voor het weekend begint.

De dag tussen maandag en woensdag.

maandag	maandag	maandag
dinsdag	dinsdag	dinsdag
woensdag	woensdag	woensdag
donderdag	donderdag	donderdag
vrijdag	vrijdag	vrijdag
zaterdag	zaterdag	zaterdag
zondag	zondag	zondag

maandag	maandag	maandag
dinsdag	dinsdag	dinsdag
woensdag	woensdag	woensdag
donderdag	donderdag	donderdag
vrijdag	vrijdag	vrijdag
zaterdag	zaterdag	zaterdag
zondag	zondag	zondag

Lamineer deze kaartjes en de opdrachtkaarten. Knip de kaartjes uit. Bevestig een velcrostrip aan de achterzijde. Laat de kaartjes op de juiste plaats plakken bij de opdrachtkaarten.

Allerlei

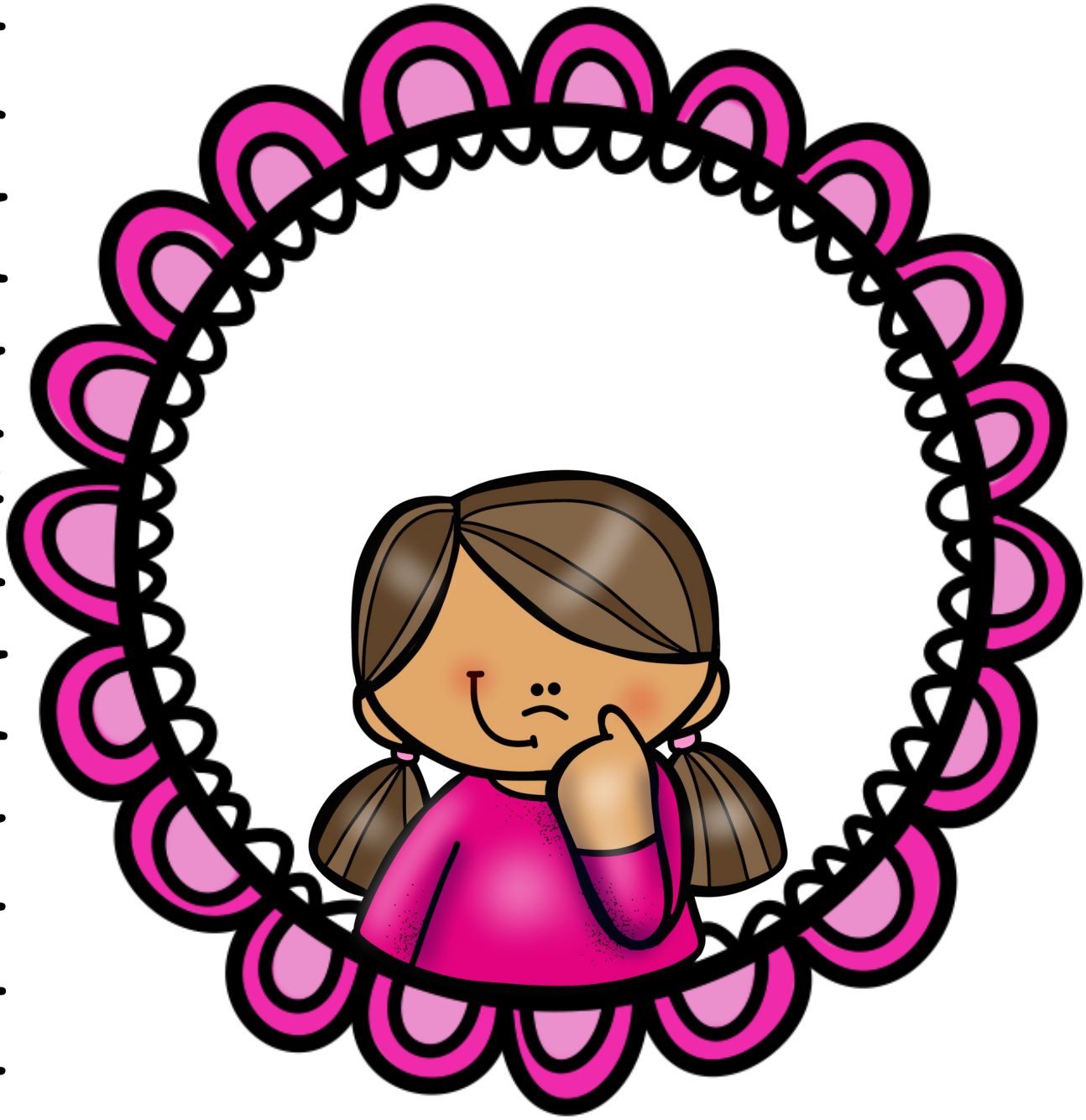

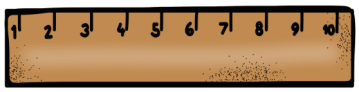

meter

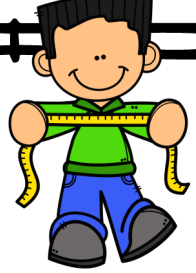

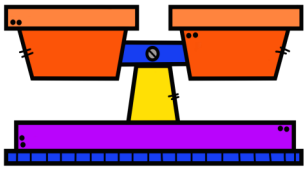

Kilogram

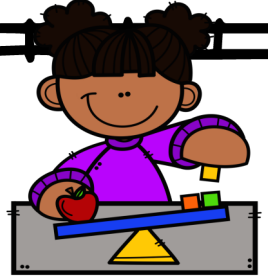

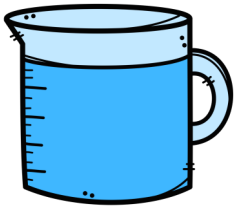

liter

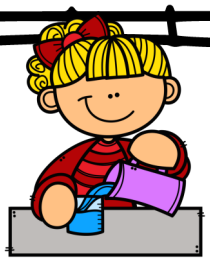

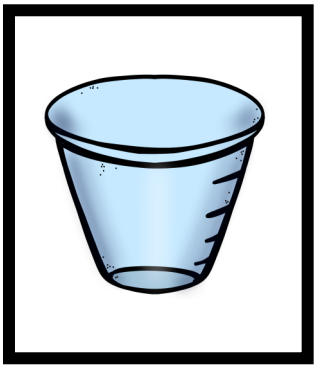
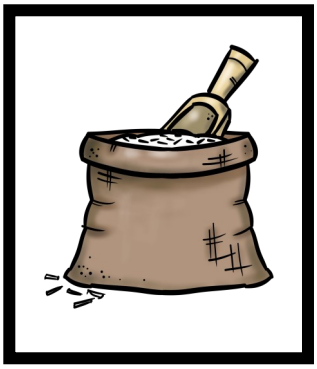
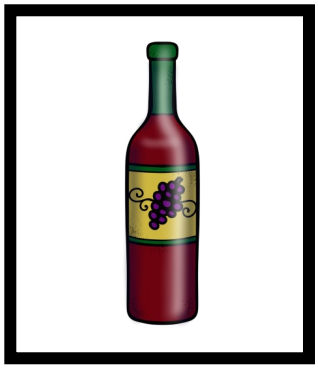
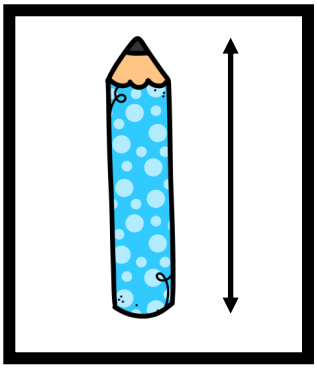
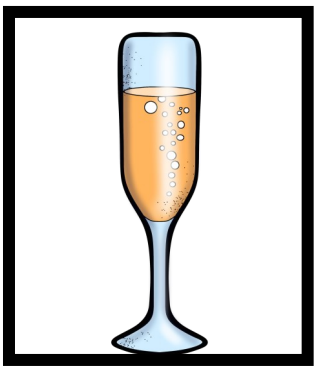
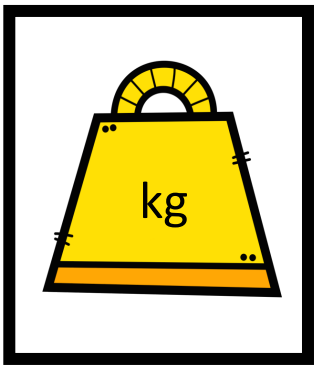
kg
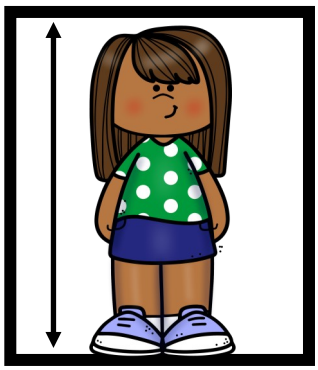
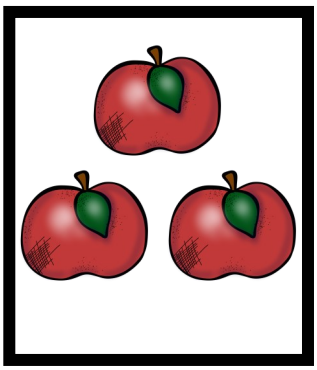
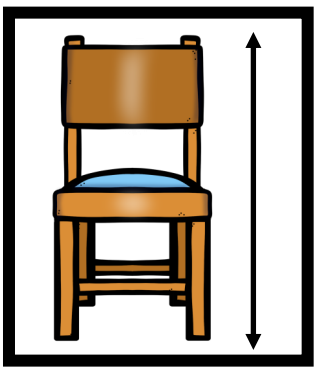
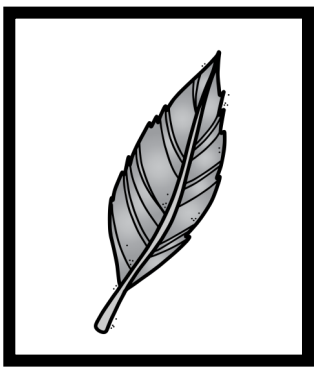
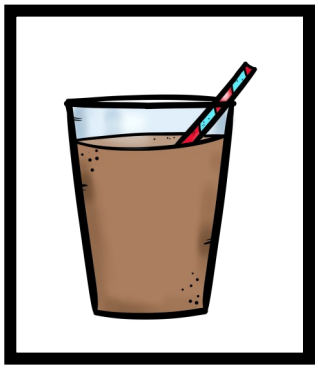
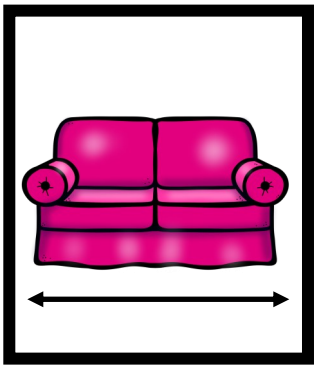
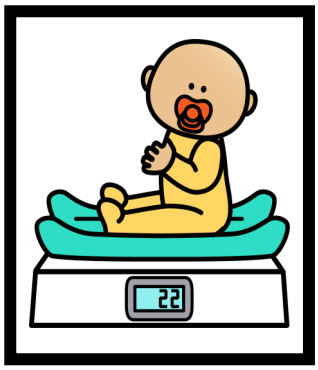
22
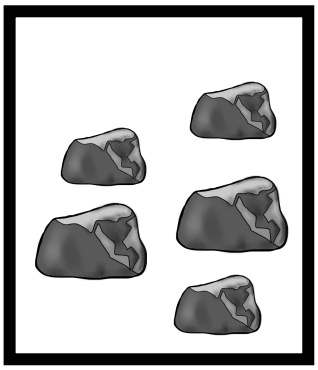
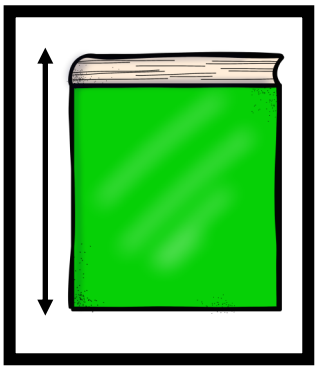
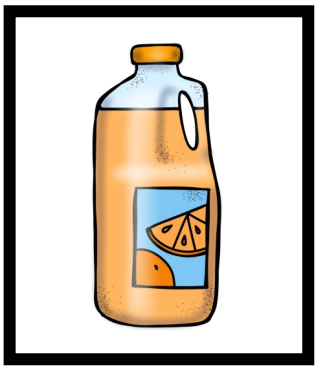
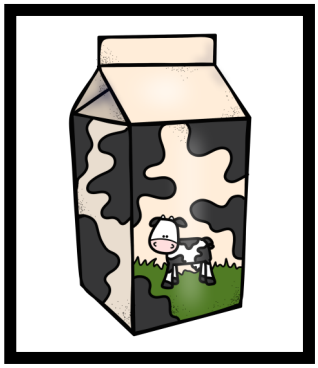
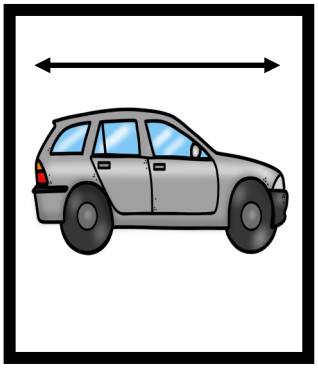
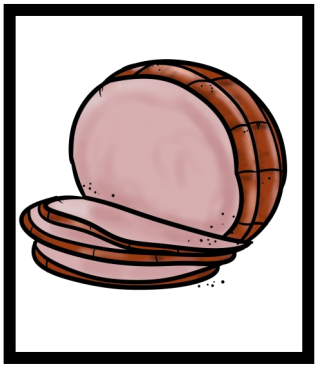
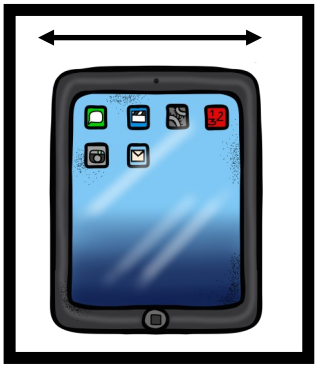

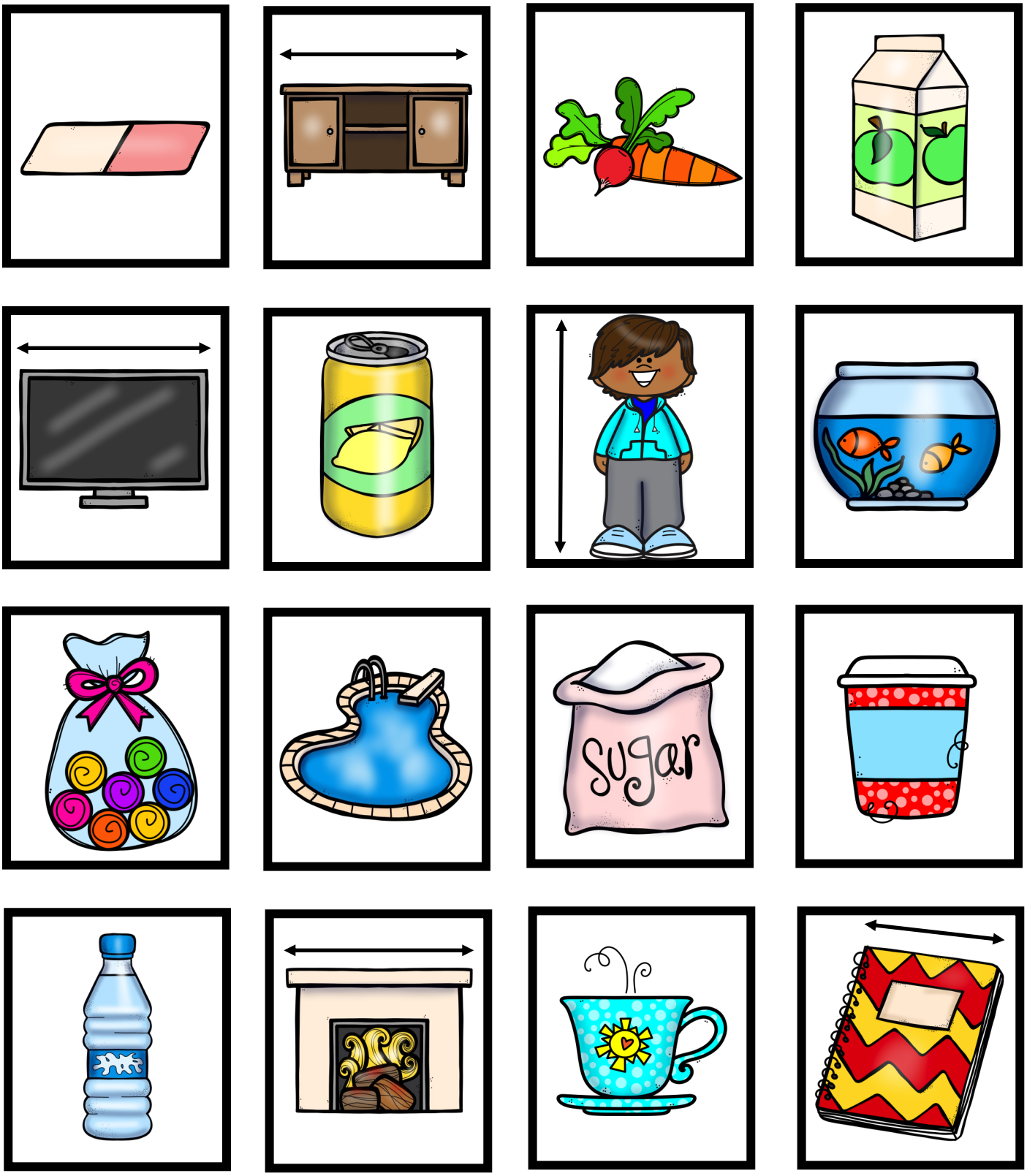

Wat hoort bij welke maateenheid? Sorteer de kaartjes. Je kan de grote en kleine kaarten lamineren en werken met velcrostickers zodat je het telkens opnieuw kan gebruiken.

Meetinstrumenten.

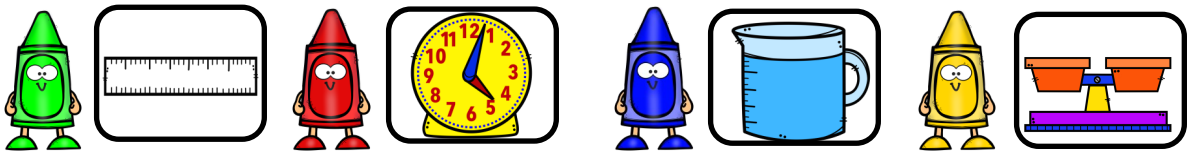

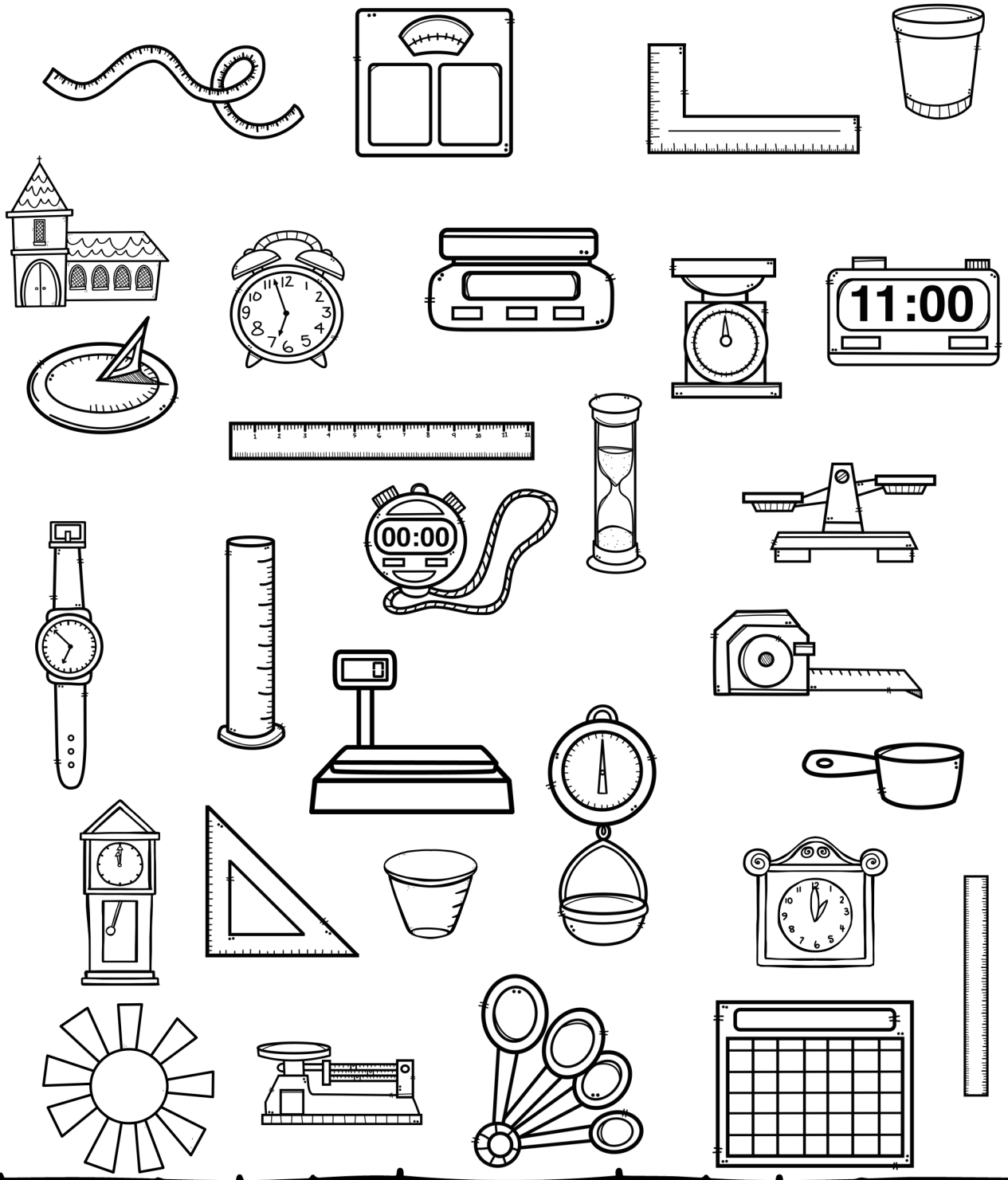

Welke maateenheid klopt? Kleur het rondje.

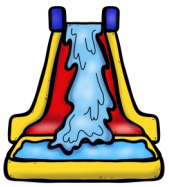	O < 1l	O = 1l	O > 1l
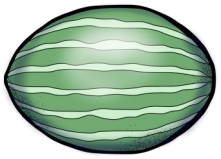	O < 1kg	O = 1kg	O > 1kg
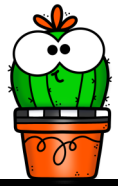	O < 1m	O = 1m	O > 1m
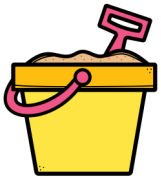	O < 1l	O = 1l	O > 1l
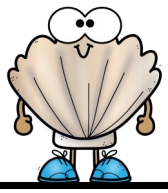	O < 1kg	O = 1kg	O > 1kg
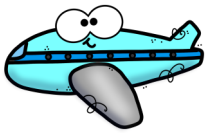	O < 1m	O = 1m	O > 1m
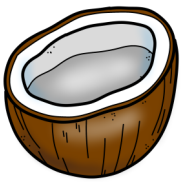	O < 1l	O = 1l	O > 1l
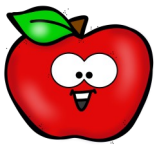	O < 1kg	O = 1kg	O > 1kg

Meetkunde

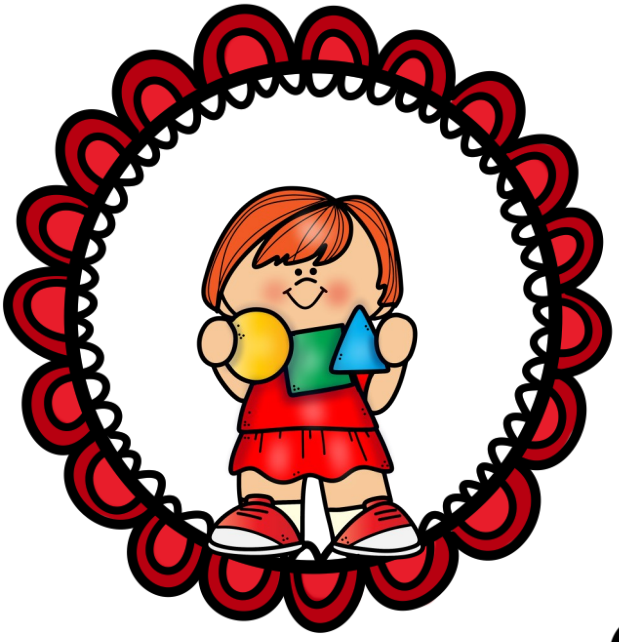

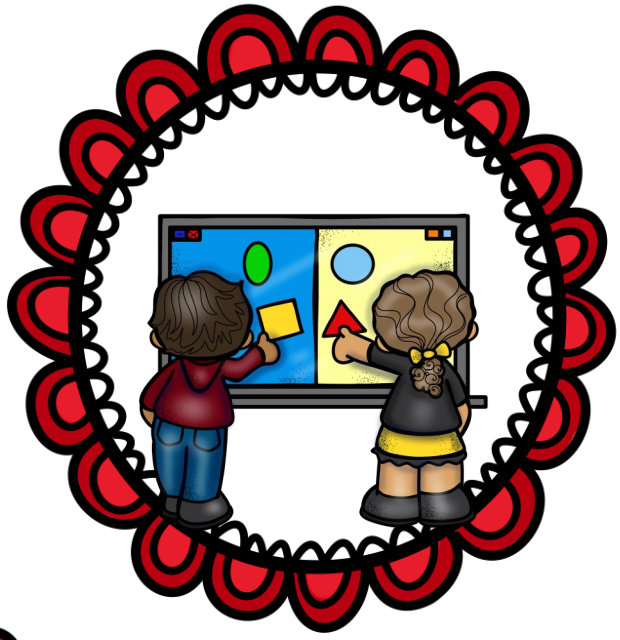

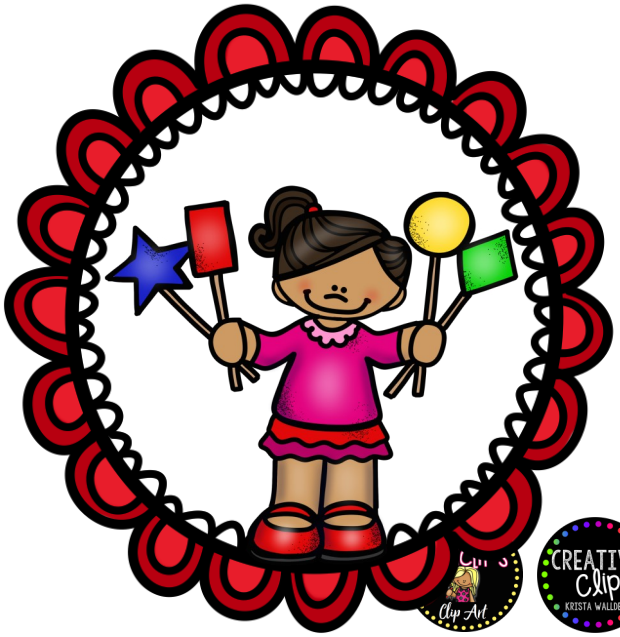

Herken je de figuren? Geef ze dezelfde kleur.

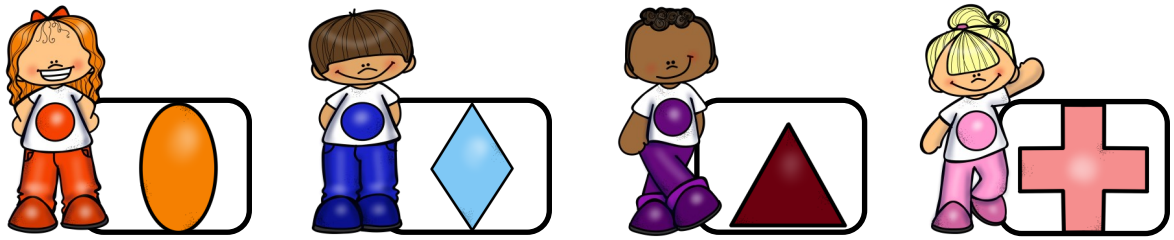

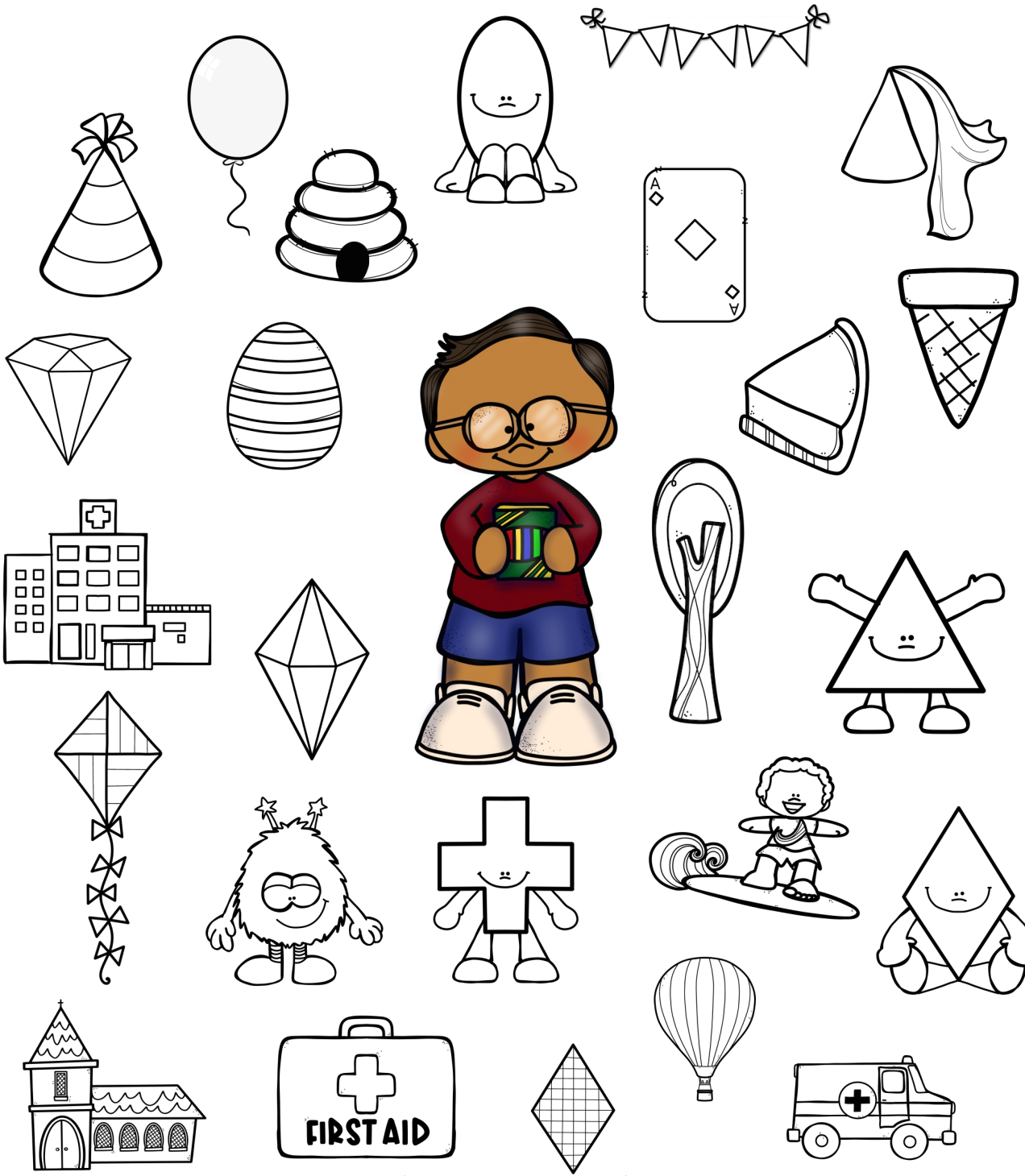

Vormen sorteren.

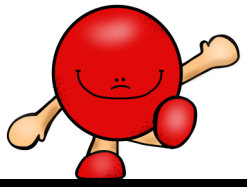	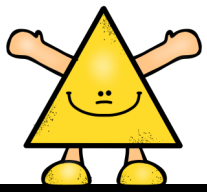	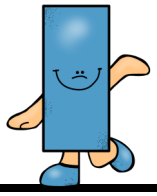	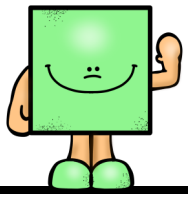

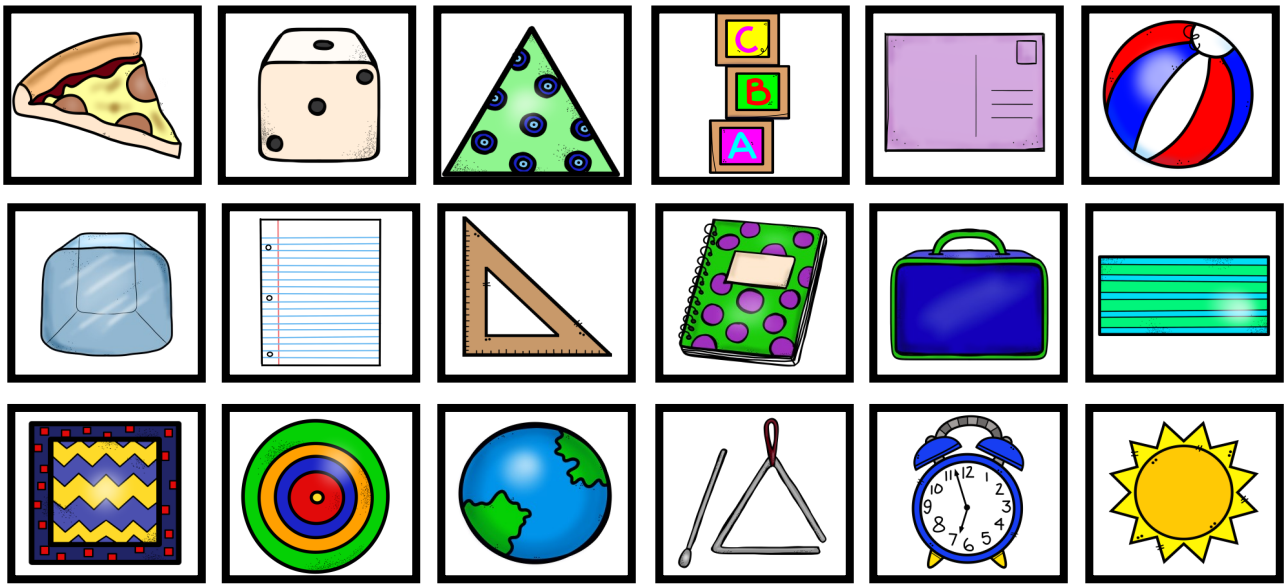

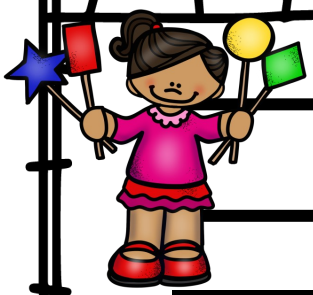

Overtrek de vormen.

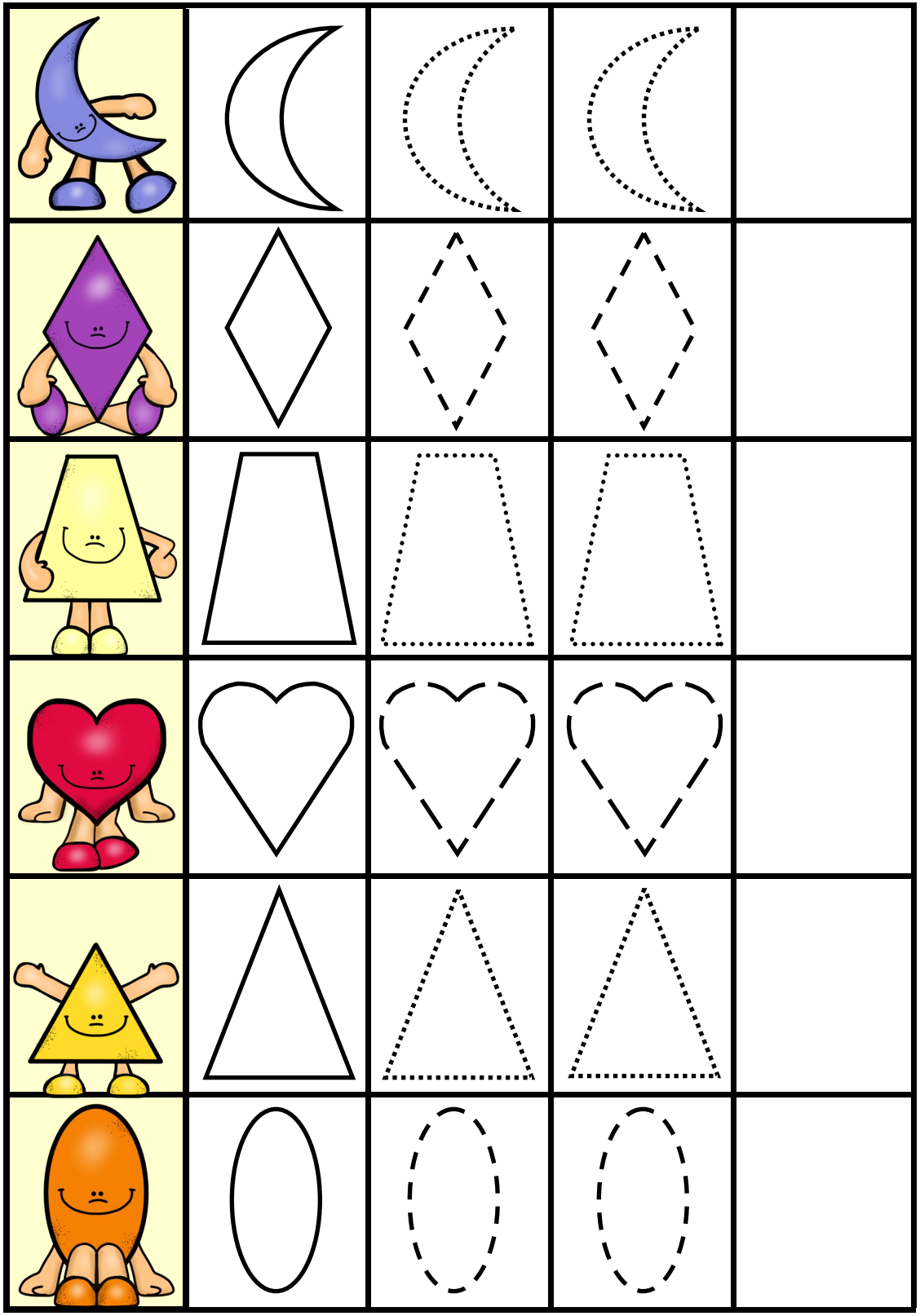

Overtrek de vormen.

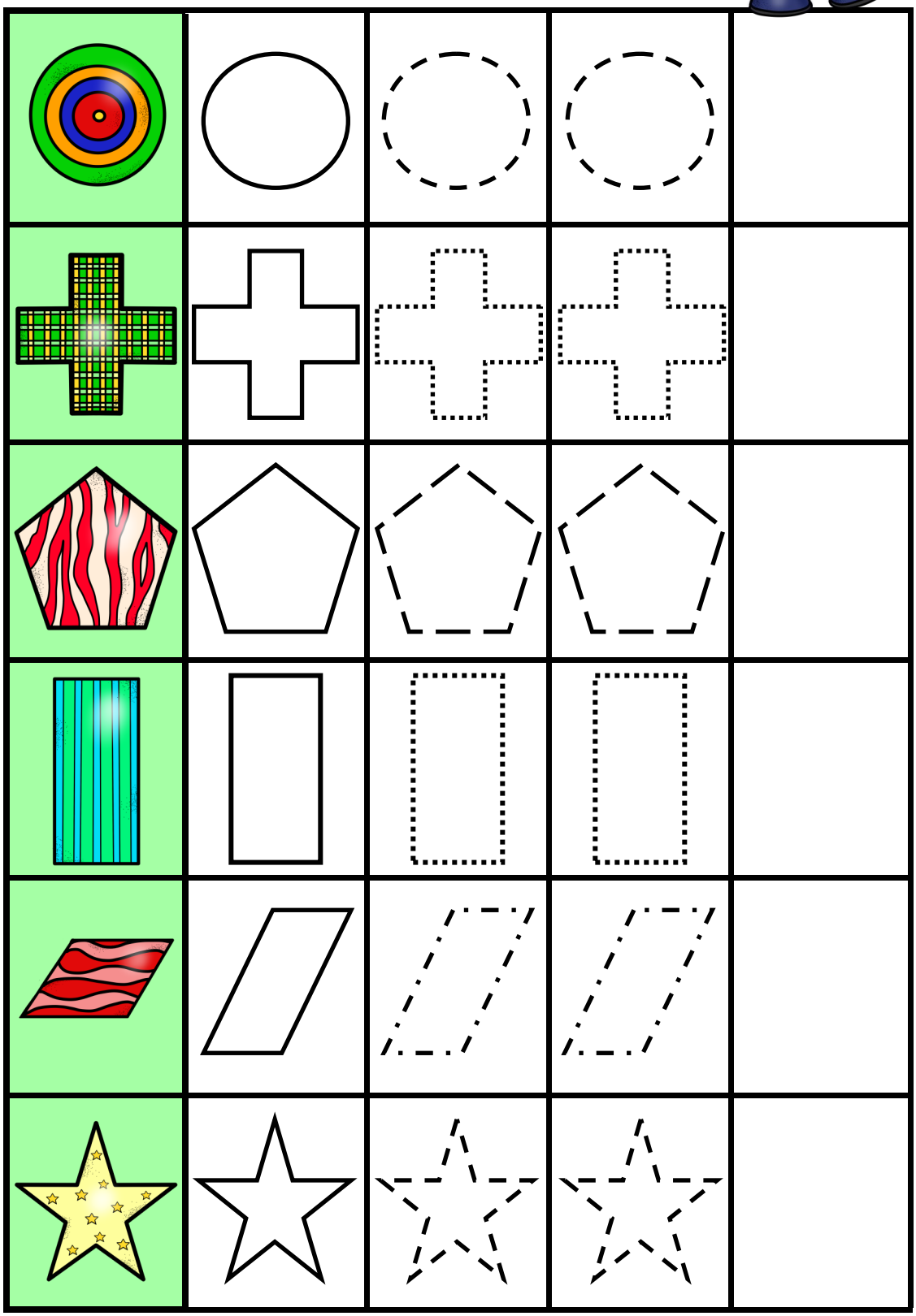

Bouwkaarten

Ik maak een...

met...

Ik maak een...

met...

Ik maak een...

met...

Ik maak een...

met...

Ik maak een...

met...

Ik maak een...

met...

Bouwkaarten

Ik maak een...

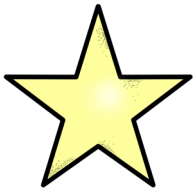

met...

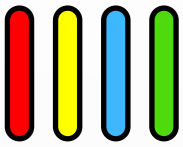

Ik maak een...

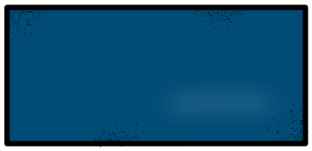

met...

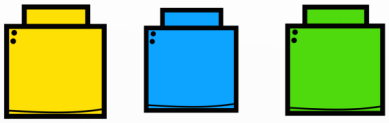

Ik maak een...

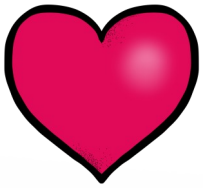

met...

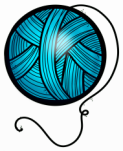

Ik maak een...

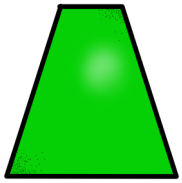

met...

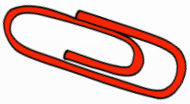

Ik maak een...

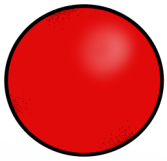

met...

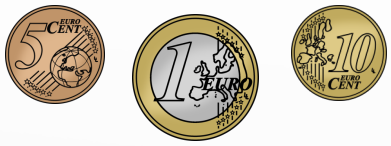

Ik maak een...

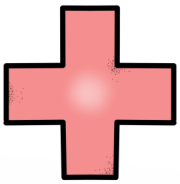

met...

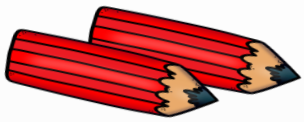

Bouwkaarten

Ik maak een...

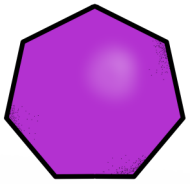

met...

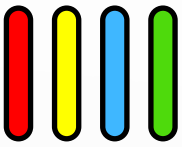

Ik maak een...

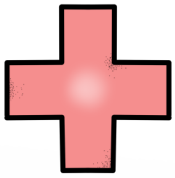

met...

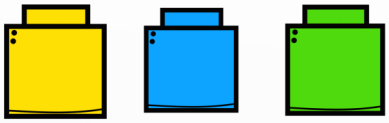

Ik maak een...

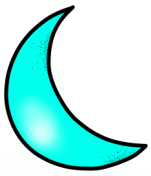

met...

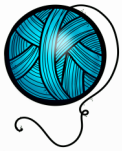

Ik maak een...

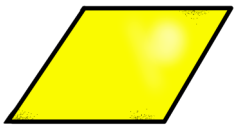

met...

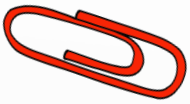

Ik maak een...

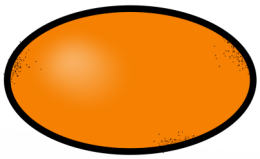

met...

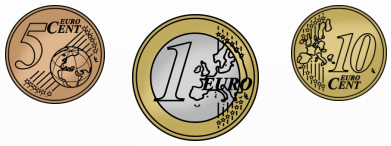

Ik maak een...

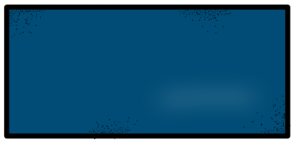

met...

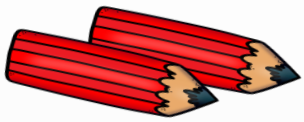