paasbundel

- Rekenen
- Taal
- Schrijven
- spelletjes

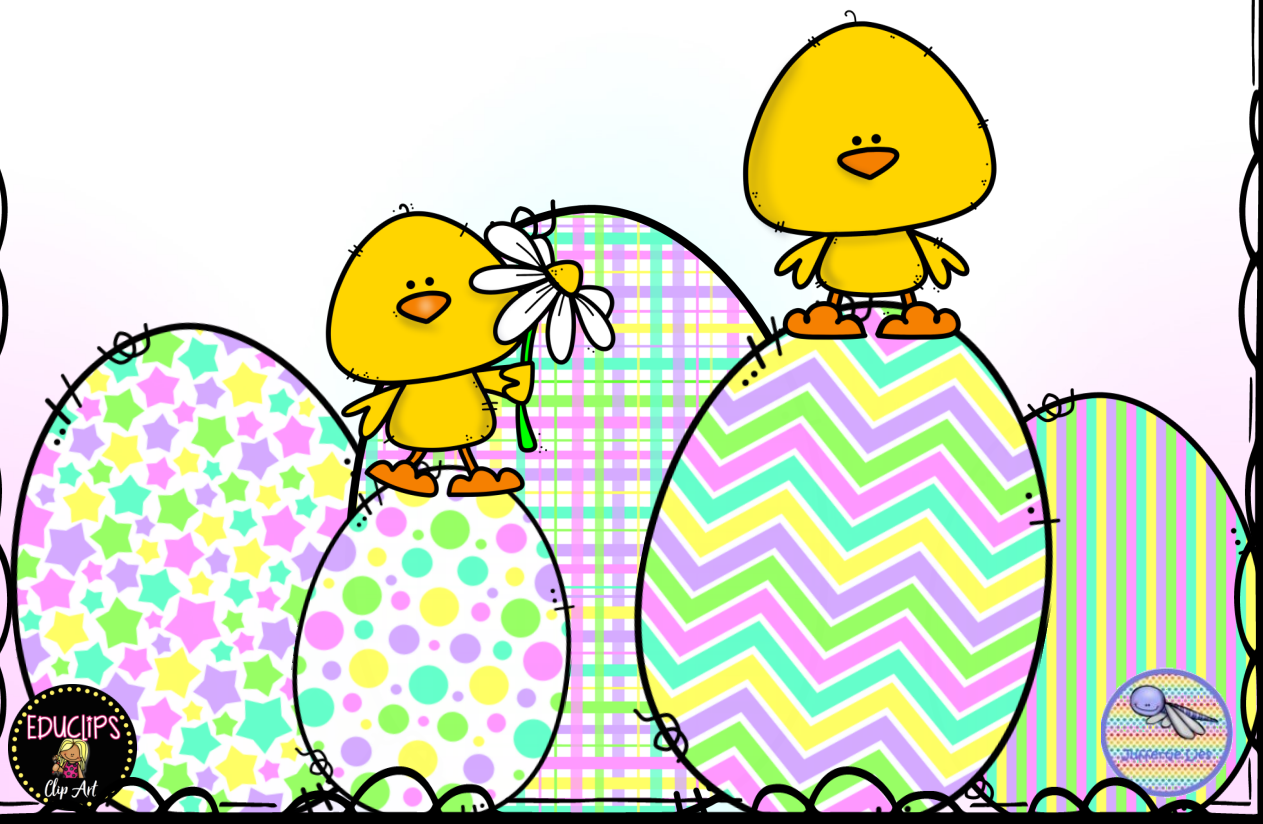

naam:.....

teken wat ontbreekt.

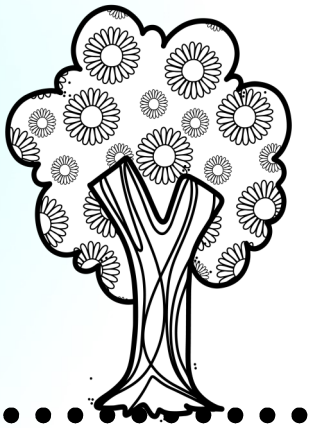

De boom staat in het gras.

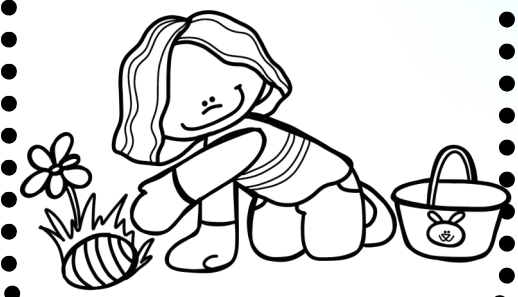

De mand van loes is vol.

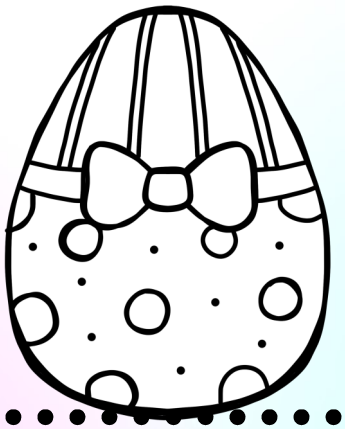

Het ei breekt in twee.

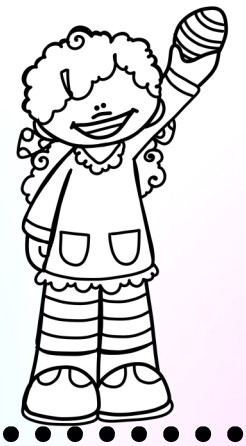

Het ei valt stuk op de grond.

Zoek de 11 verschillen.

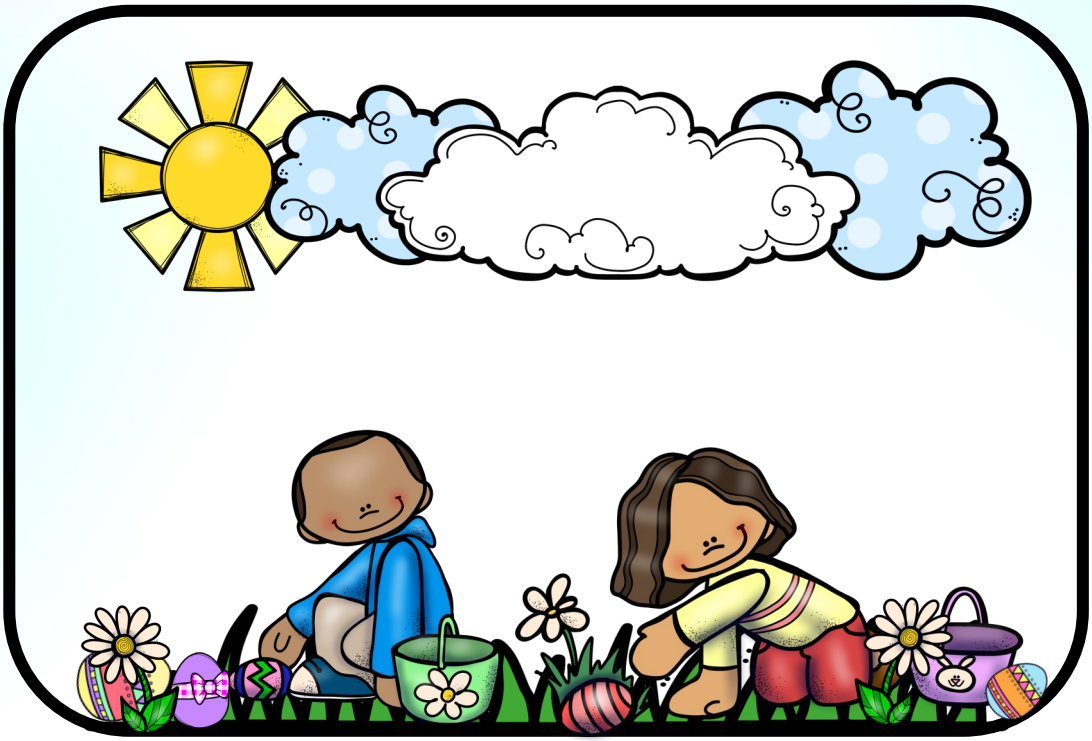

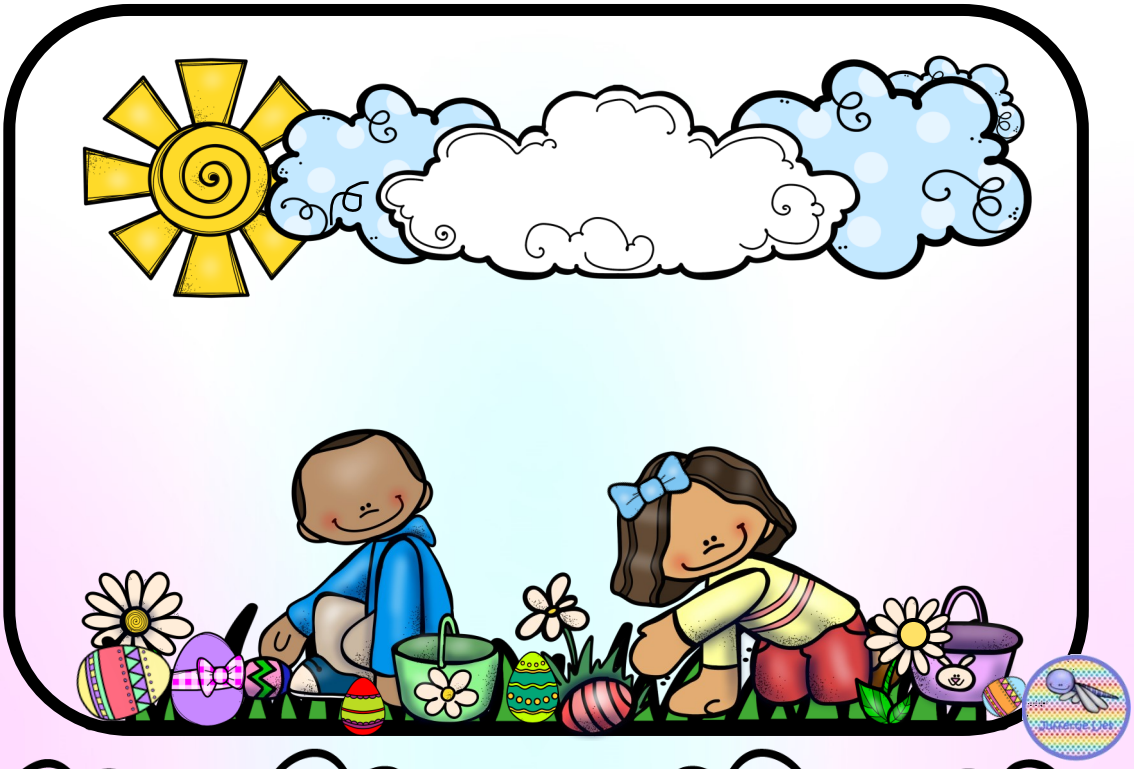

Sommen tot 100

86 - 20 = ...
84 + 2 = ...
75 - 5 = ...
66 + 33 = ...
3 + 45 = ...

98 - 4 = ...
56 + 14 = ...
77 - 7 = ...
6 + 42 = ...
23 + 52 = ...

89 - 52 = ...
4 + 46 = ...
99 - 71 = ...
2 + 87 = ...
100 - 5 = ...

54 - 24 = ...
22 + 63 = ...
72 - 2 = ...
31 + 7 = ...
86 - 13 = ...

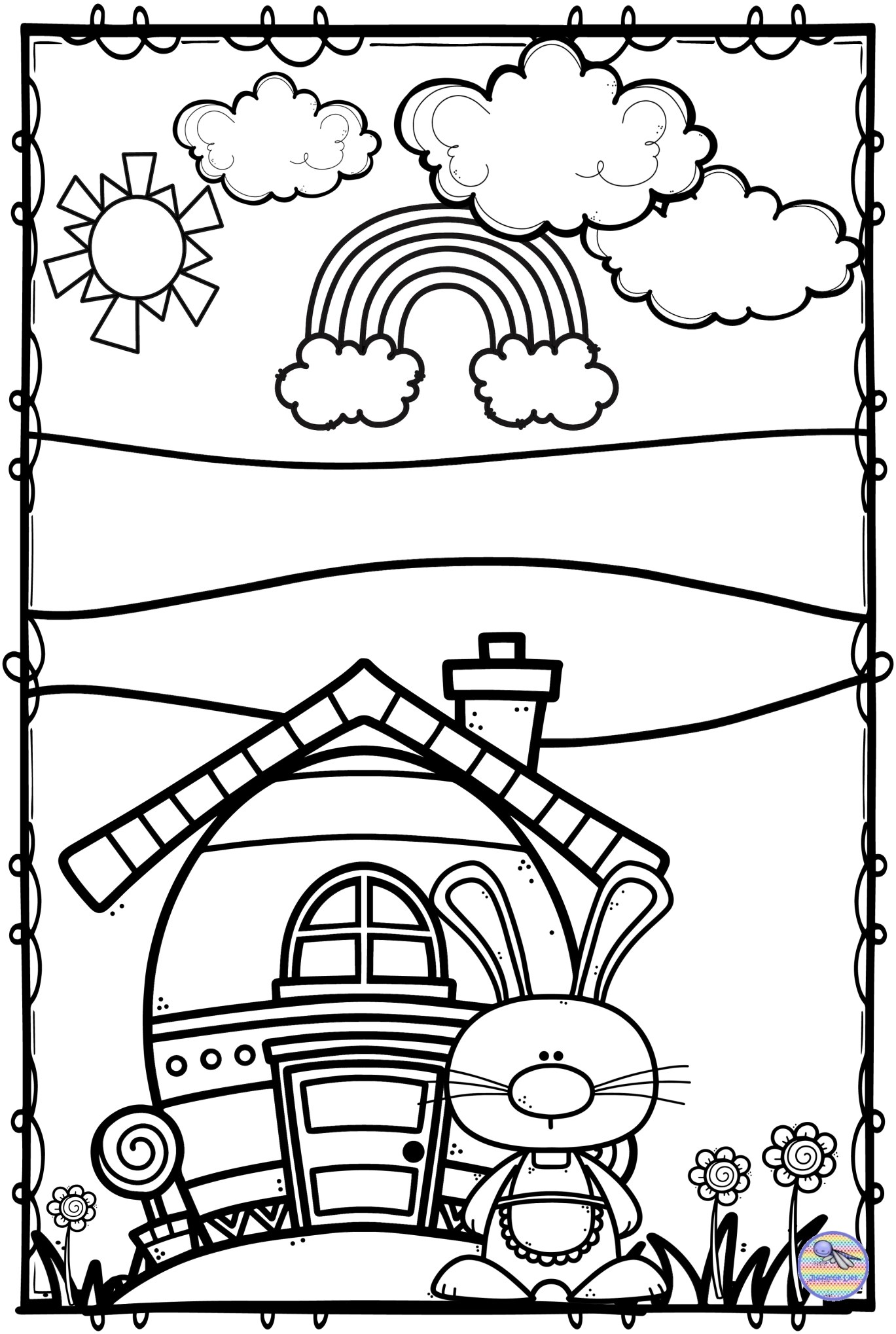

Schrijf het woord.

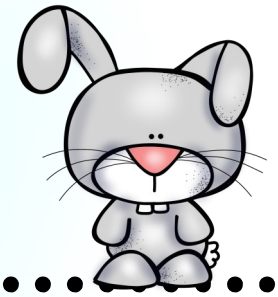

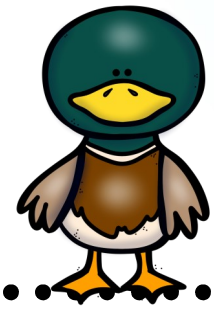

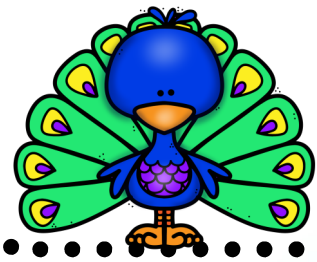

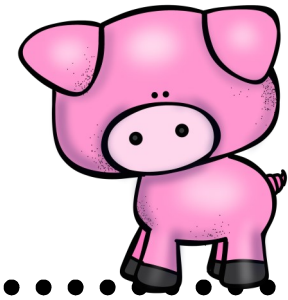

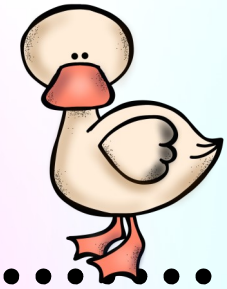

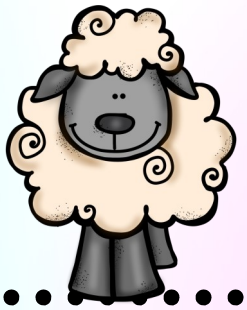

naam:.....

naam:.....

Woordzoeker

w	g	e	u	r	i	g	u	a	p
s	c	h	u	i	f	r	h	c	t
t	h	a	m	s	d	o	v	h	g
i	p	a	n	h	k	e	b	t	w
n	h	i	f	t	d	i	s	p	o
k	j	k	w	t	h	b	z	r	m
b	r	o	e	r	r	a	g	p	z
s	w	l	b	e	k	n	o	z	i
v	d	m	n	i	d	g	n	l	n
a	u	t	o	s	f	h	g	j	k

- schuif
- acht
- zink
- bang
- broer
- haai
- auto
- reis
- groei
- geur
- stink
- gong

Zoek de buren.

84 | | | 87 | | 89

| | 43 | | | 46 |

| | 66 | 67 | | |

| | | | 98 | 99

Vind je het woord? Schrijven maar!

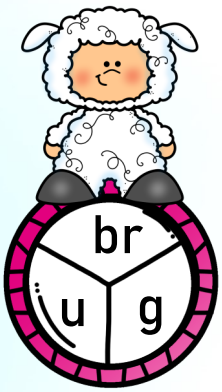

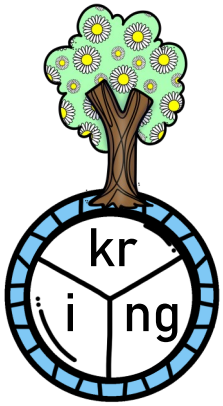

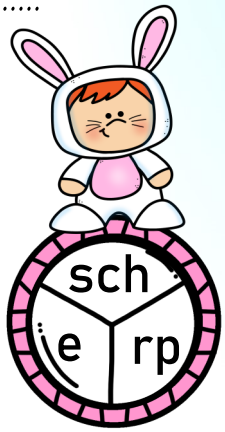

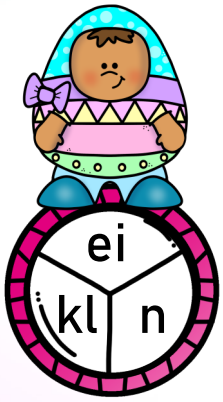

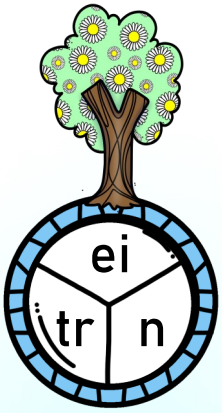

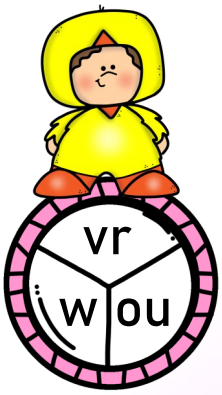

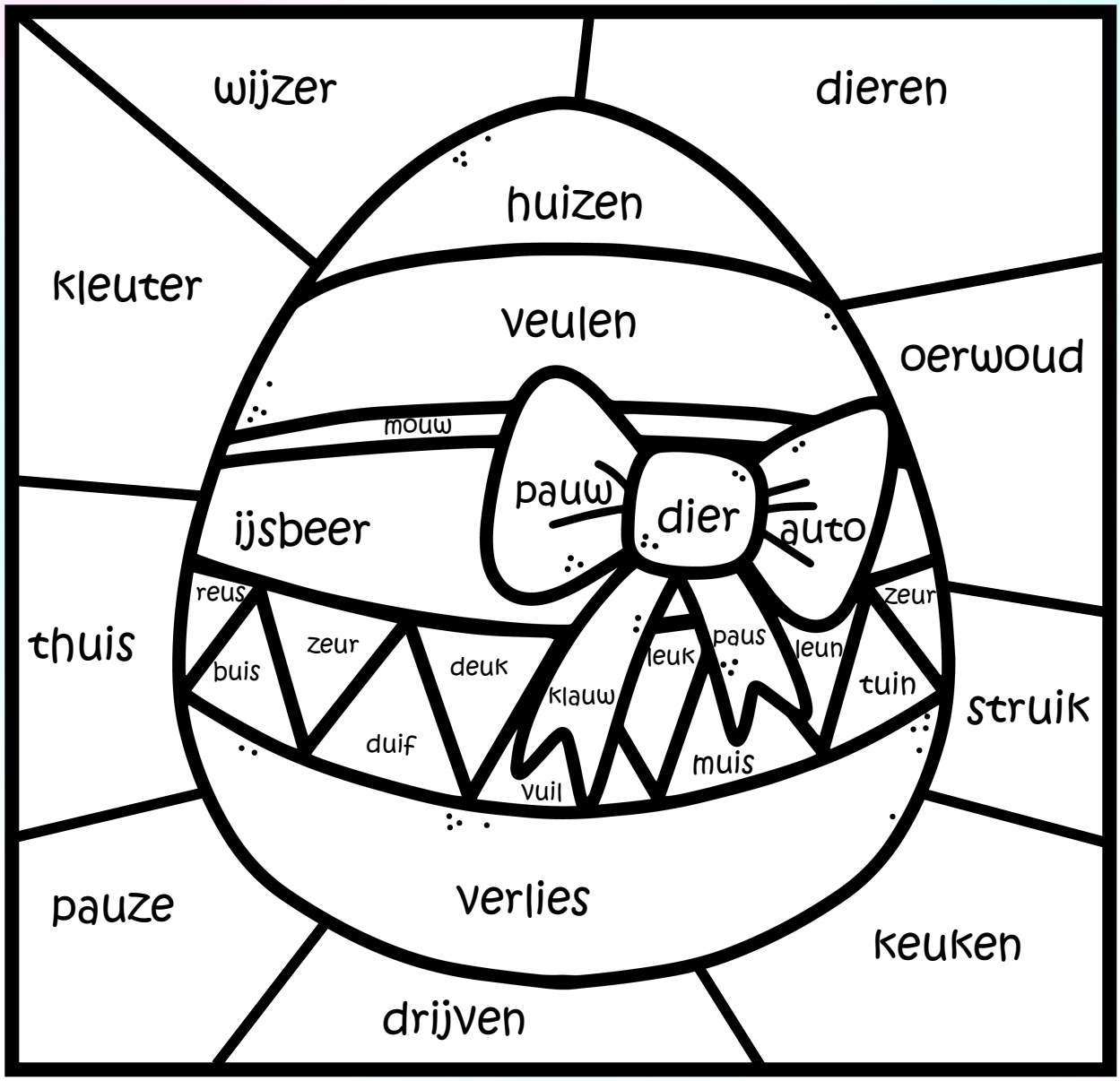

naam:.....

wijzer
dieren
huizen
kleuter
veulen
oerwoud
mouw
pauw
dier
auto
ijsbeer
reus
zeur
thuis
buis
zeur
deuk
leuk
paus
leun
tuin
struik
klauw
duif
muis
vuil
pauze
verlies
keuken
drijven

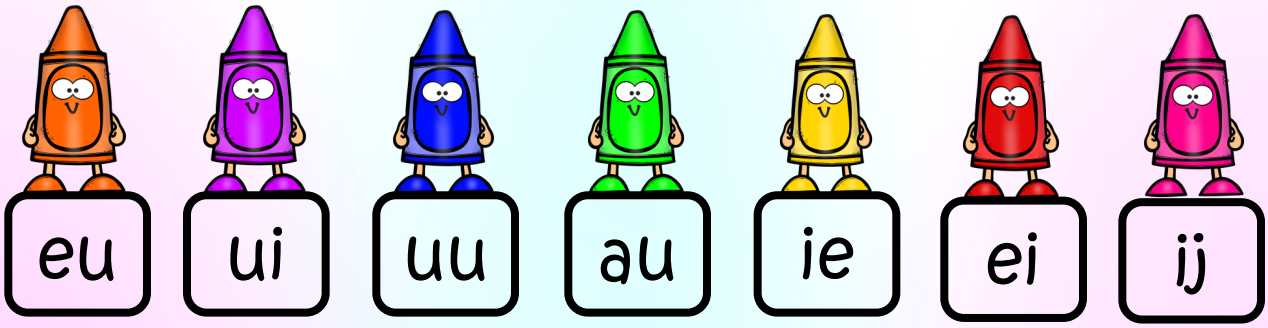
eu
ui
uu
au
ie
ei
ij

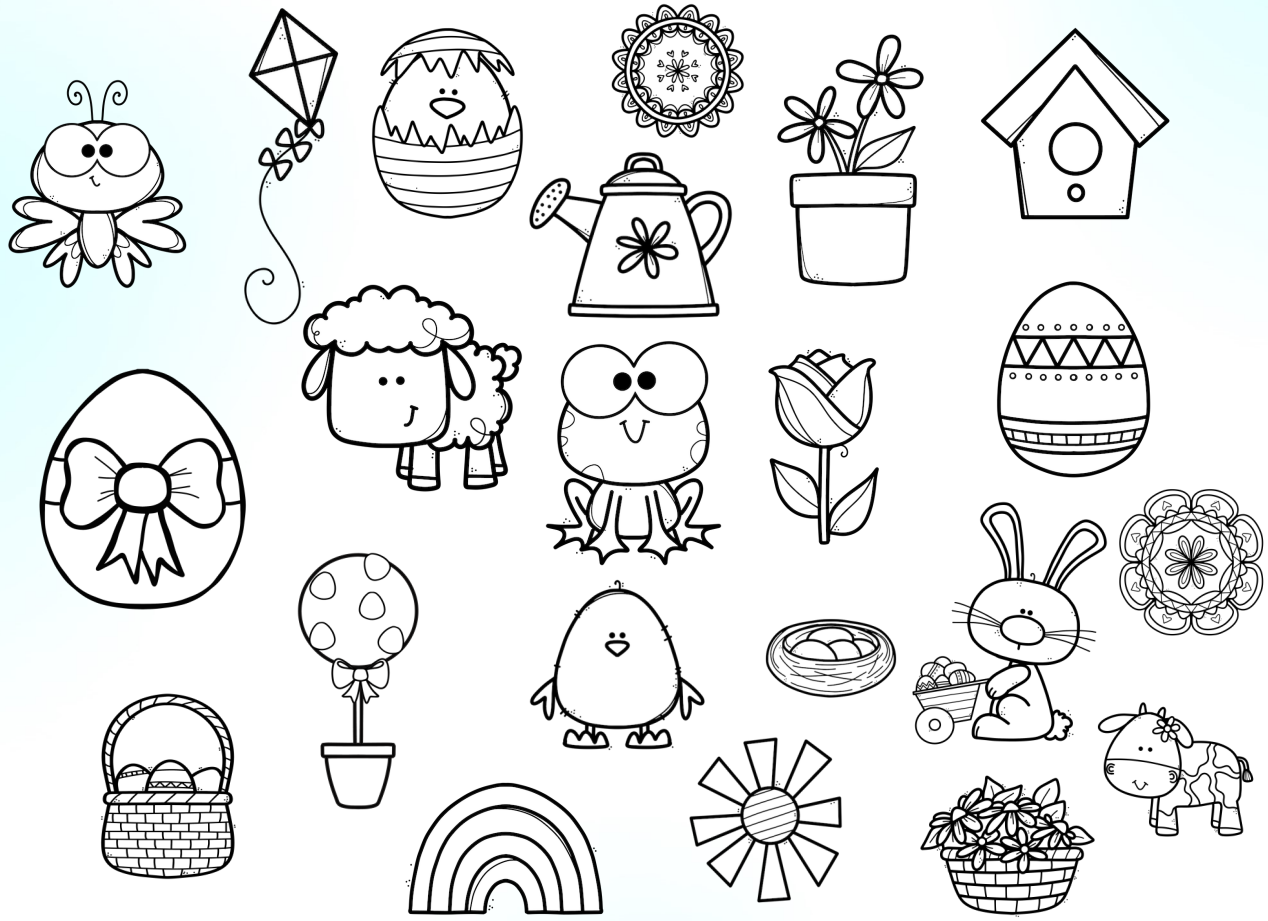

Kleur het woord en het plaatje in dezelfde kleur.

naam:.....

- ☐ vlinder
- ☐ mand
- ☐ tulp
- ☐ vlieger
- ☐ kuiken
- ☐ gieter
- ☐ kikker
- ☐ lam

Zoek de juiste weg!

62	+	7	=		-	5	=	
								+
				8	-			14
				=		=		=
						20	-	
				+				
				40				
				=				
					-	5	=	
								+
								10
=								
5								
-								
=								
8	+		=	3	-		=	

Zoek de juiste weg!

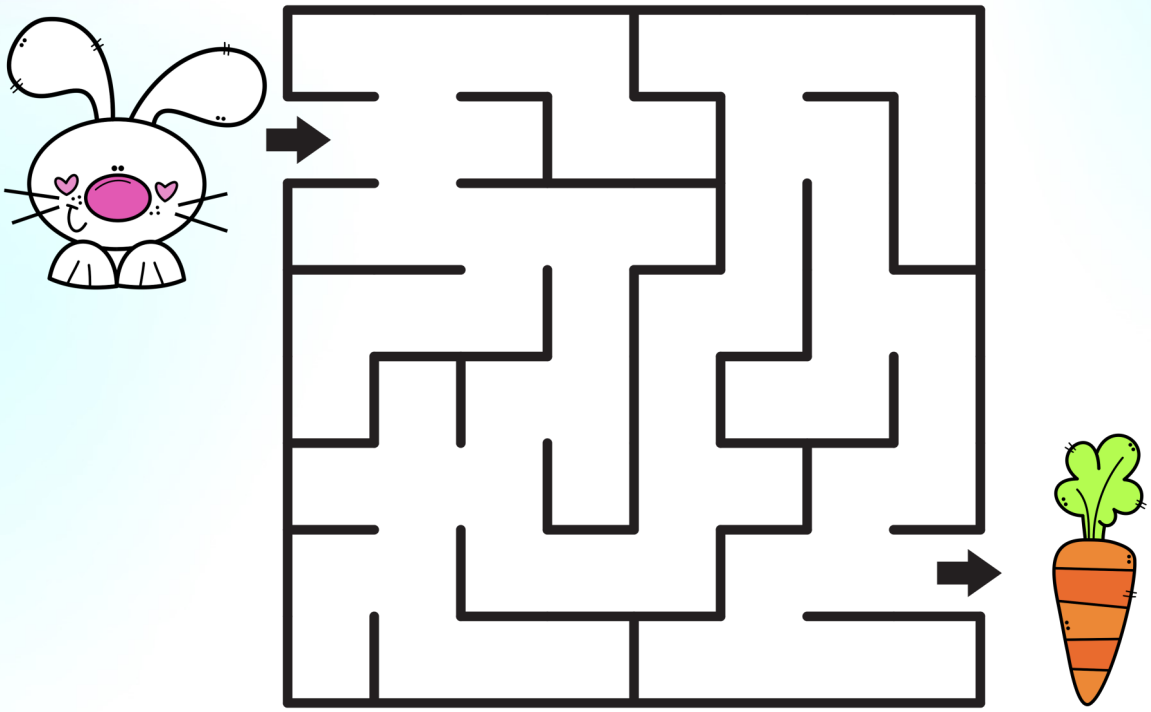

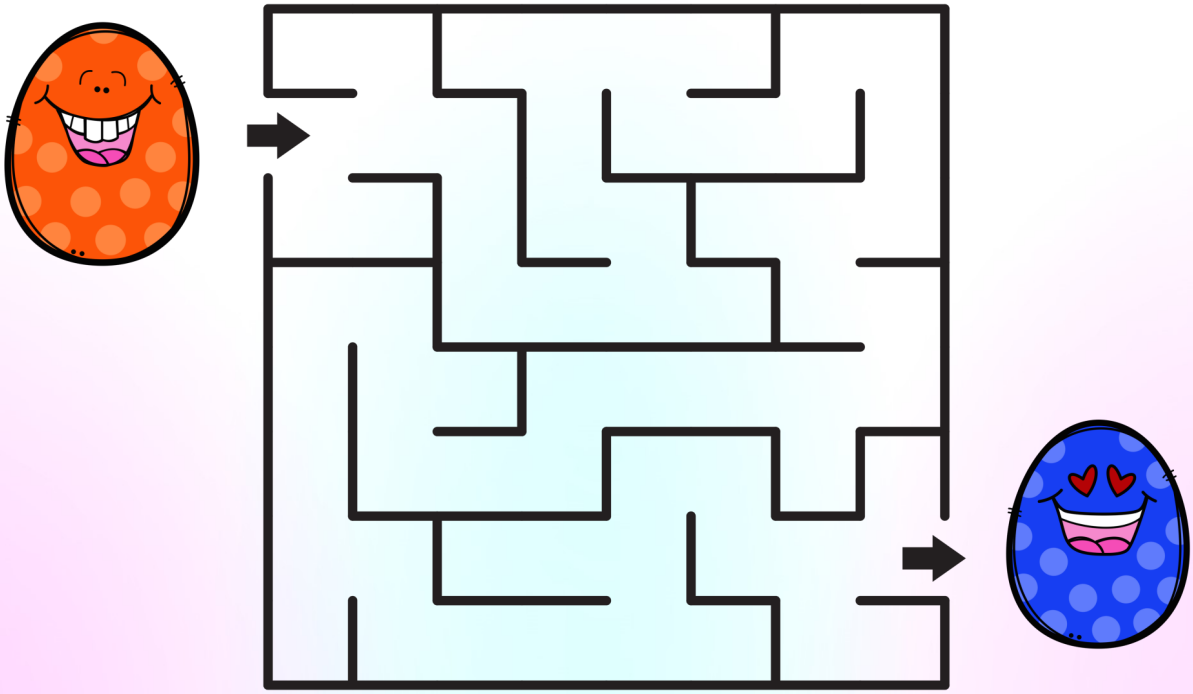

Lees en kleur.

naam:.....

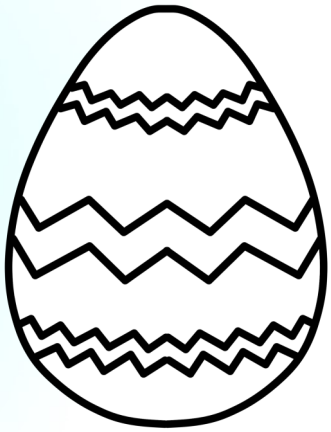

Het ei is groen
en blauw.

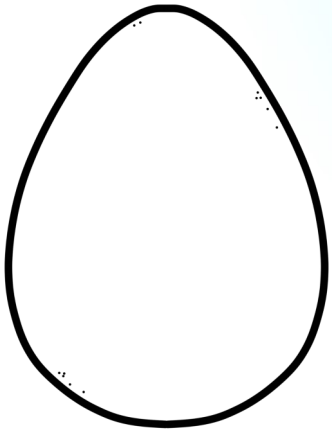

Het ei is oranje
met een wit hart.

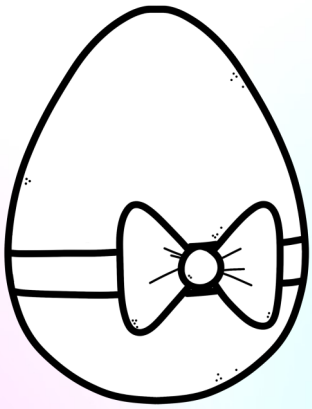

Het ei is bruin en
de strik is paars.

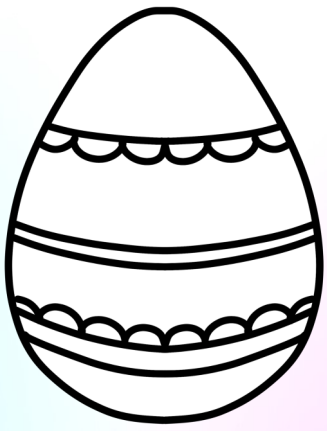

Het ei is geel
en roze.

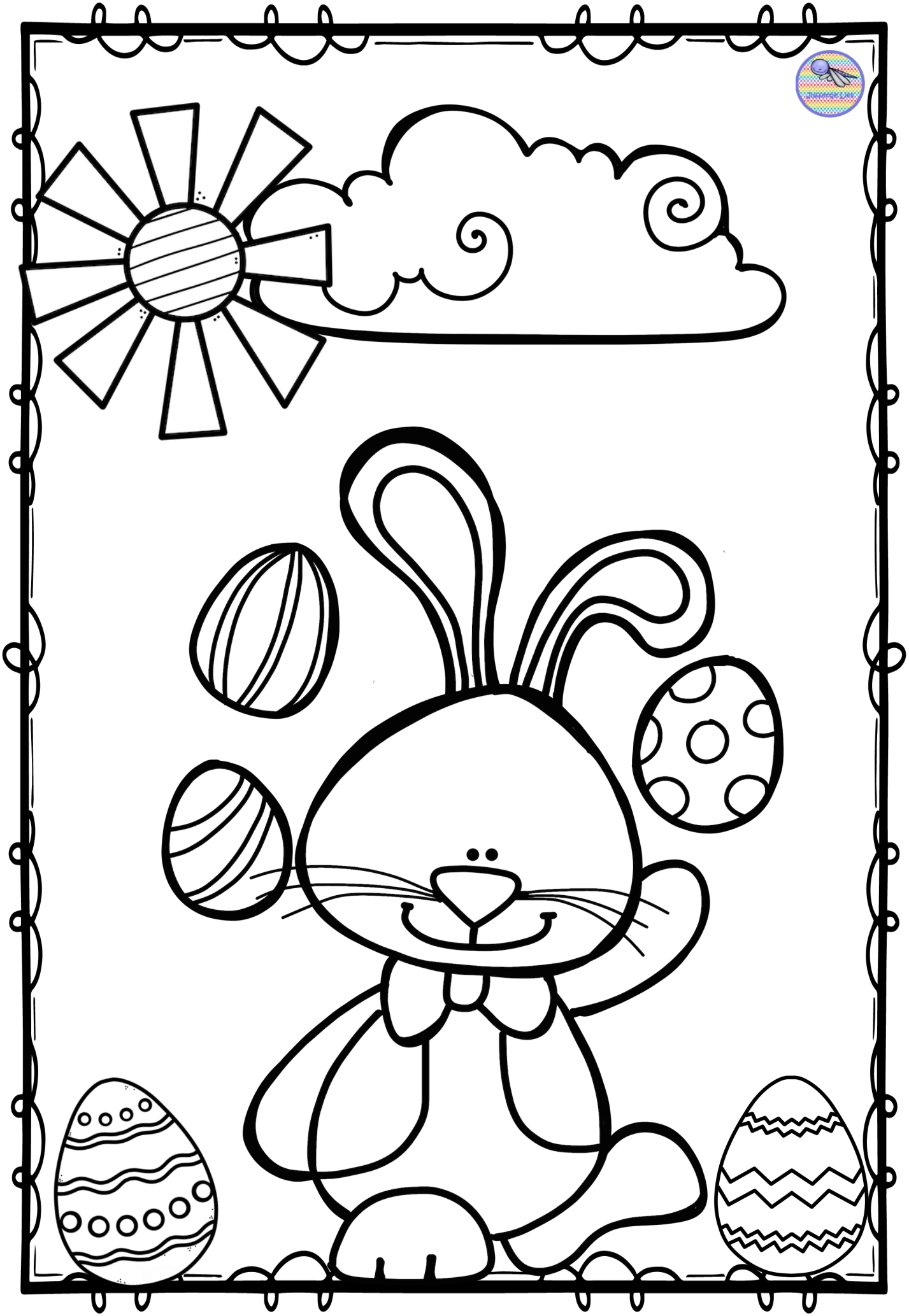

tafels

6 x 4 = ...
5 x 3 = ...
8 x 5 = ...

9 x 2 = ...
8 x 3 = ...
6 x 4 = ...

5 x 2 = ...
9 x 3 = ...
8 x 5 = ...

9 x 2 = ...
2 x 3 = ...
8 x 4 = ...

9 x 4 = ...
7 x 3 = ...
4 x 5 = ...

7 x 4 = ...
5 x 5 = ...
3 x 4 = ...

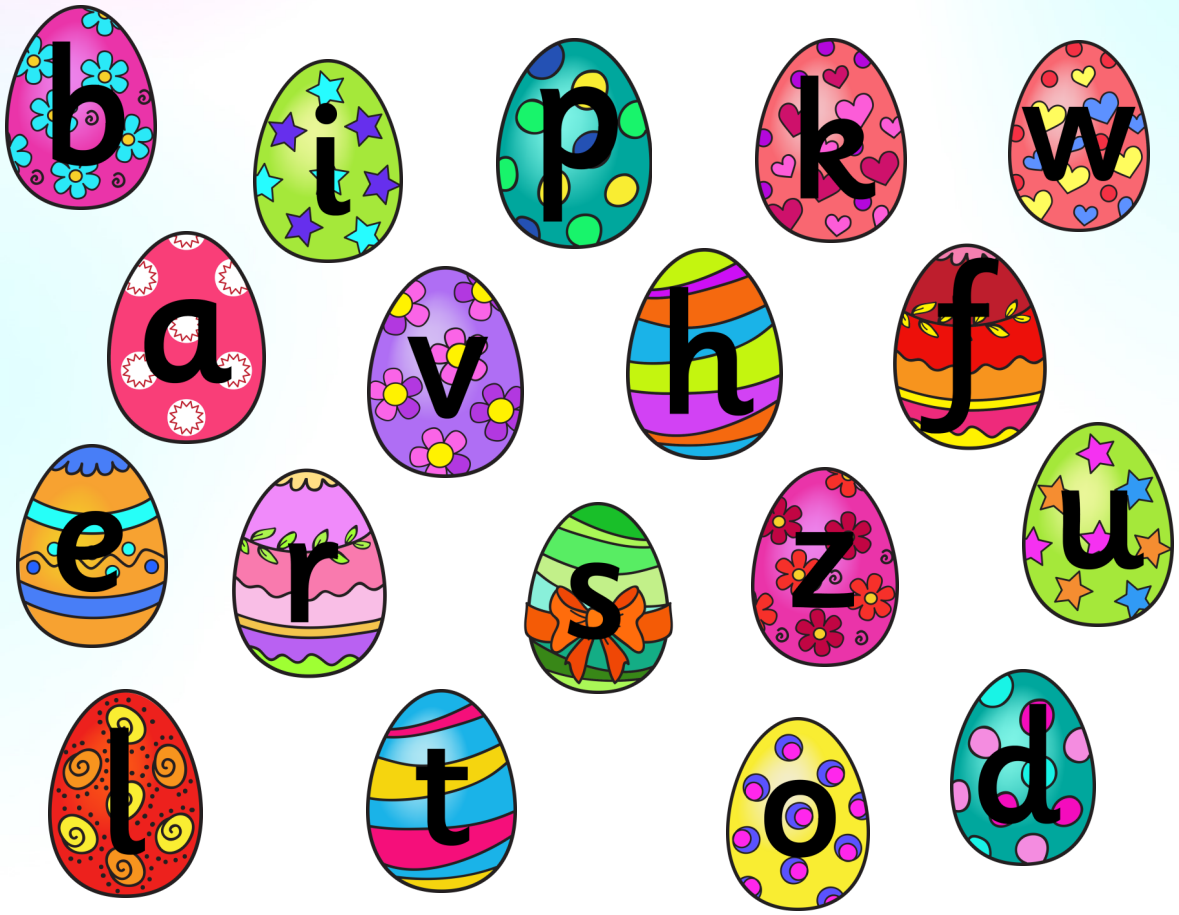

Maak woorden met 4 of 5 letters.

Sommen tot 100

72 + 10 = ...
5 + 24 = ...
40 + 60 = ...
74 + 3 = ...
88 + 12 = ...

55 + 5 = ...
7 + 31 = ...
60 + 10 = ...
42 + 27 = ...
20 + 25 = ...

juist na 77 komt .....
juist voor 56 komt .....
tussen 66 en 68 ligt .....
juist na 34 is .....
tussen 84 en 86 ligt .....
juist voor 100 is .....

ei

eu of ui? Schrijf de letter.

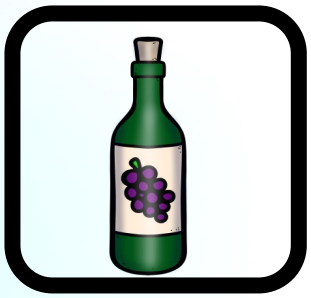

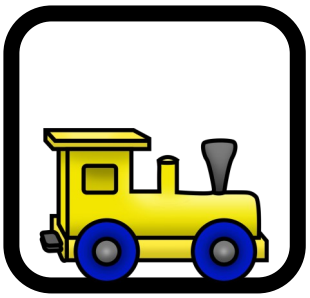

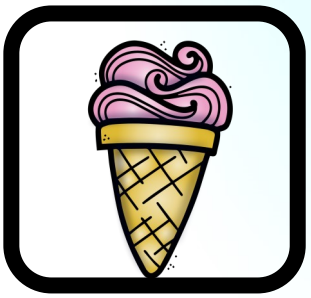

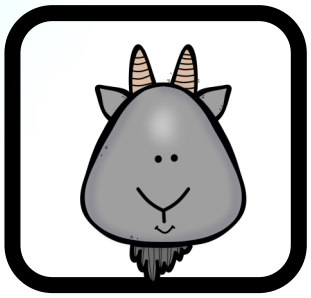

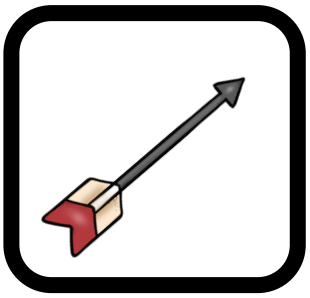

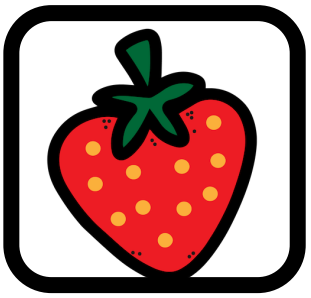

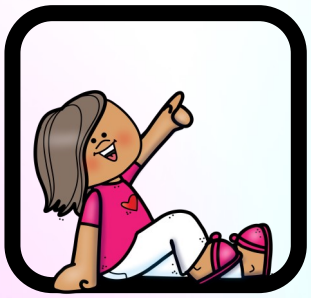

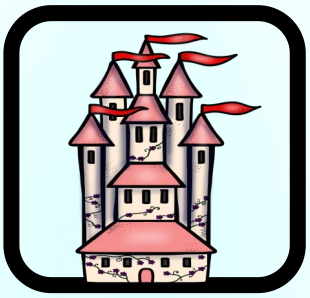

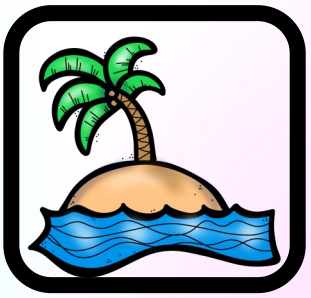

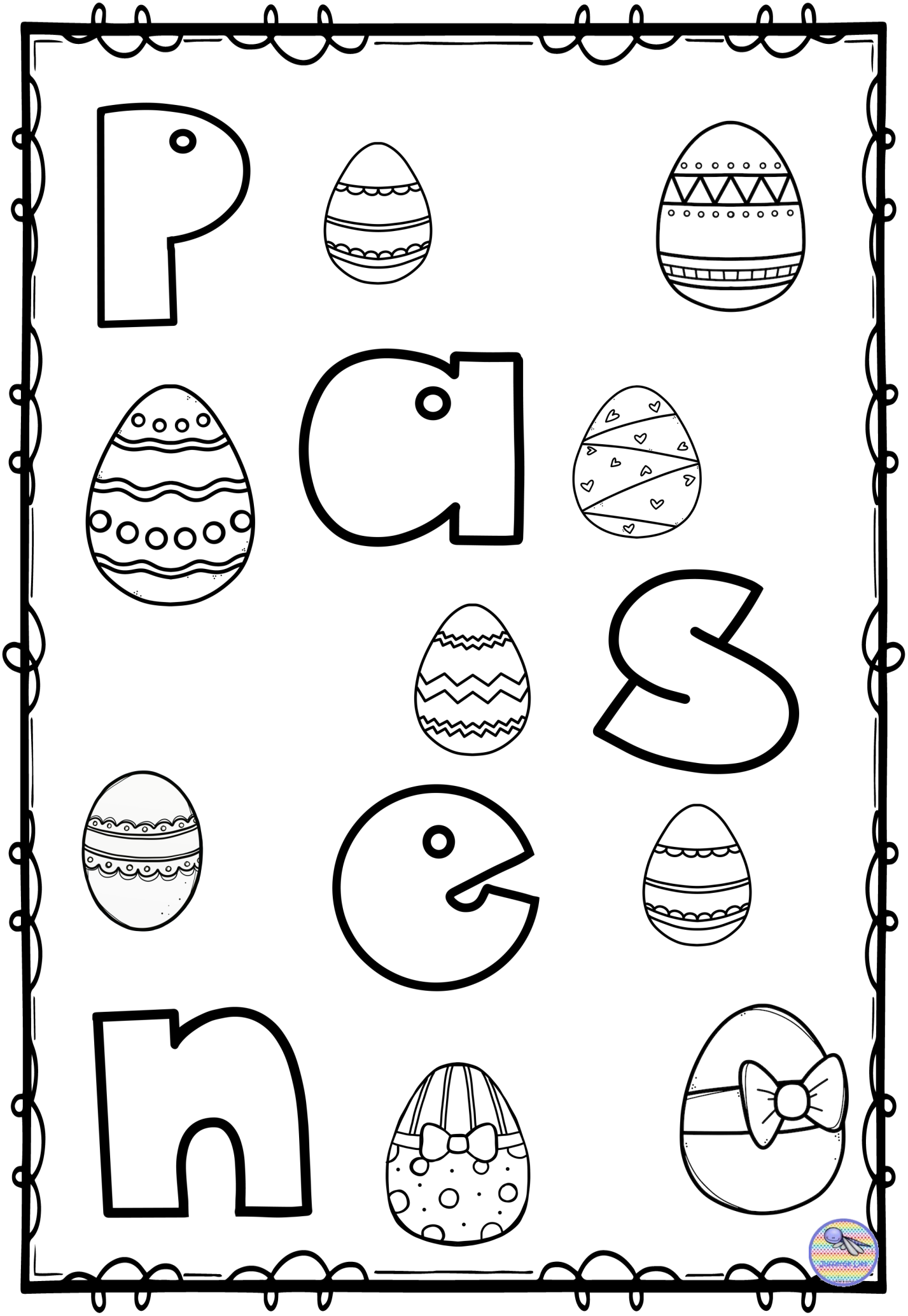

ij

naam:.....

Pasqueta

naam:.....

Teken wat ontbreekt.

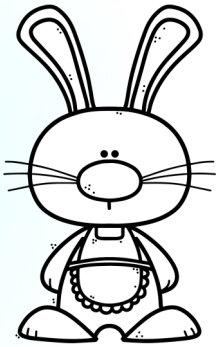

De paashaas staat op een ei met stip-jes.

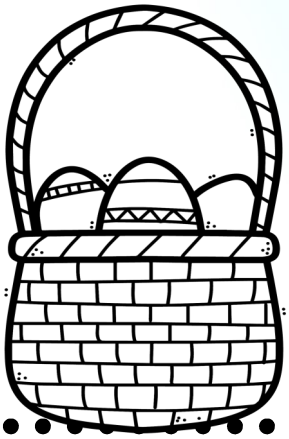

Je ziet zeven eitjes met verschil-lende kleuren.

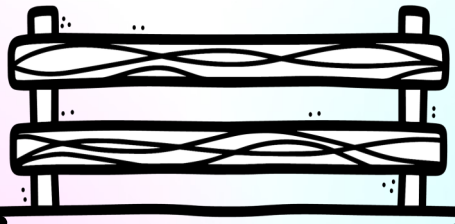

Op het hek staan een kip en een kui-ken.

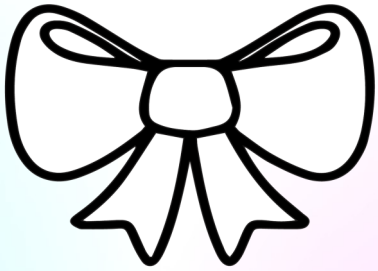

De strik is geel met oranje streepjes.

Zoek de buren.

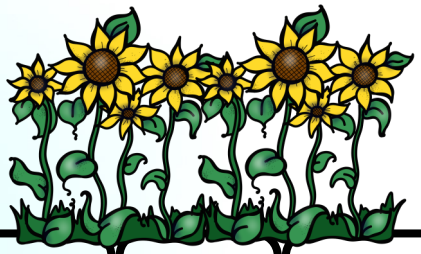

	87	

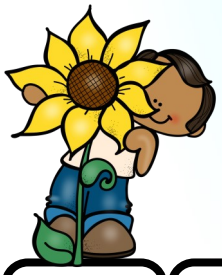

	54	

	36	

	98	

	74	

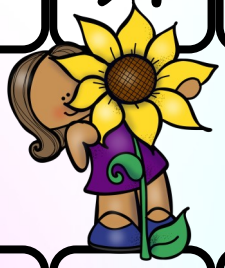

	47	

	29	

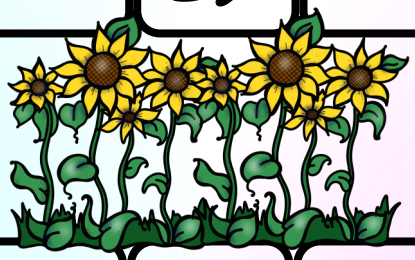

	62	

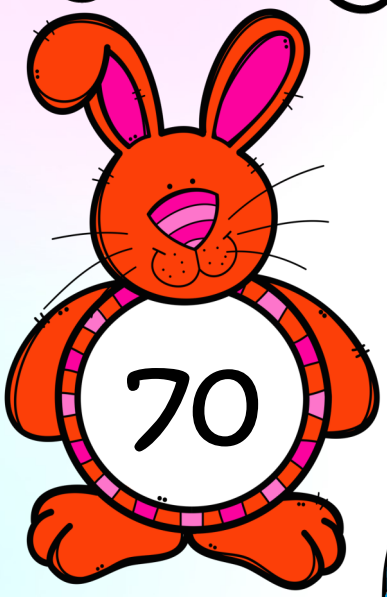

100-20

87-7

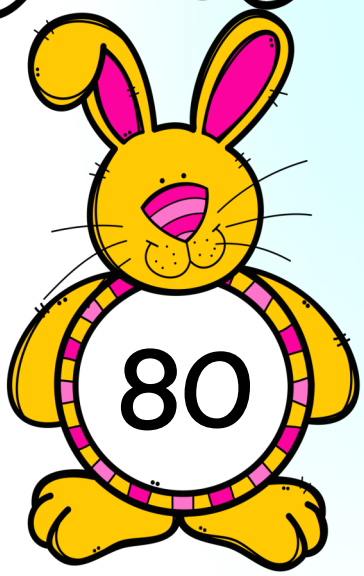

78-8

70+20

14+66

74+26

60+40

65+15

52+18

100-20

98-8

98+2

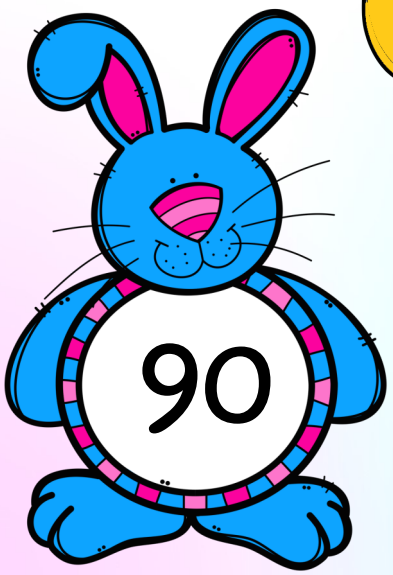

70+20

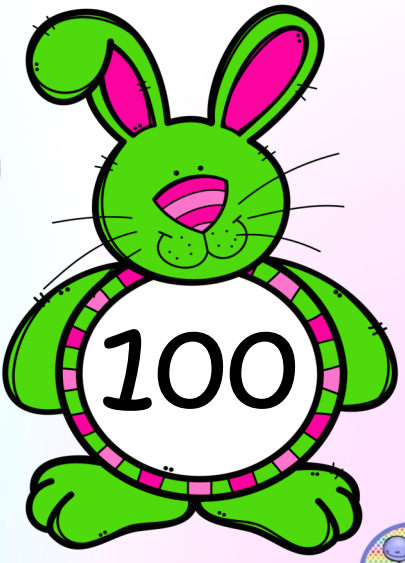

Verbind de woorden en plaatjes.

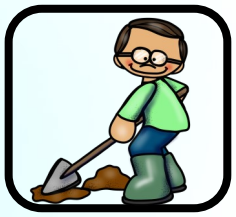

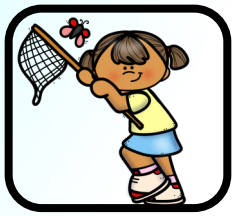

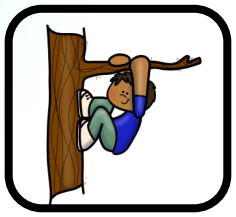

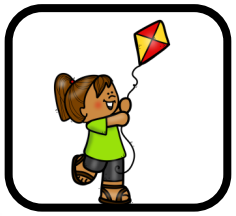

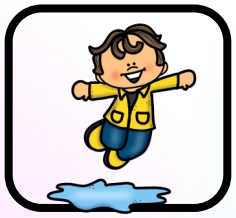

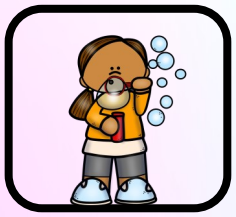

naam:.....

graaf

spring

vlieg

blaas

klim

vang

Hoeveel? Schrijf het getal.

7 x 3 = ...
5 x 5 = ...
6 x 4 = ...
7 x 2 = ...

4 x 3 = ...
5 x 2 = ...
7 x 5 = ...
9 x 3 = ...

5 x 4 = ...
6 x 2 = ...
6 x 3 = ...
7 x 10 = ...

1 x 3 = ...
8 x 3 = ...
8 x 5 = ...
10 x 5 = ...

4 x 4 = ...
9 x 4 = ...
5 x 3 = ...
9 x 10 = ...

3 x 3 = ...
4 x 2 = ...
5 x 5 = ...

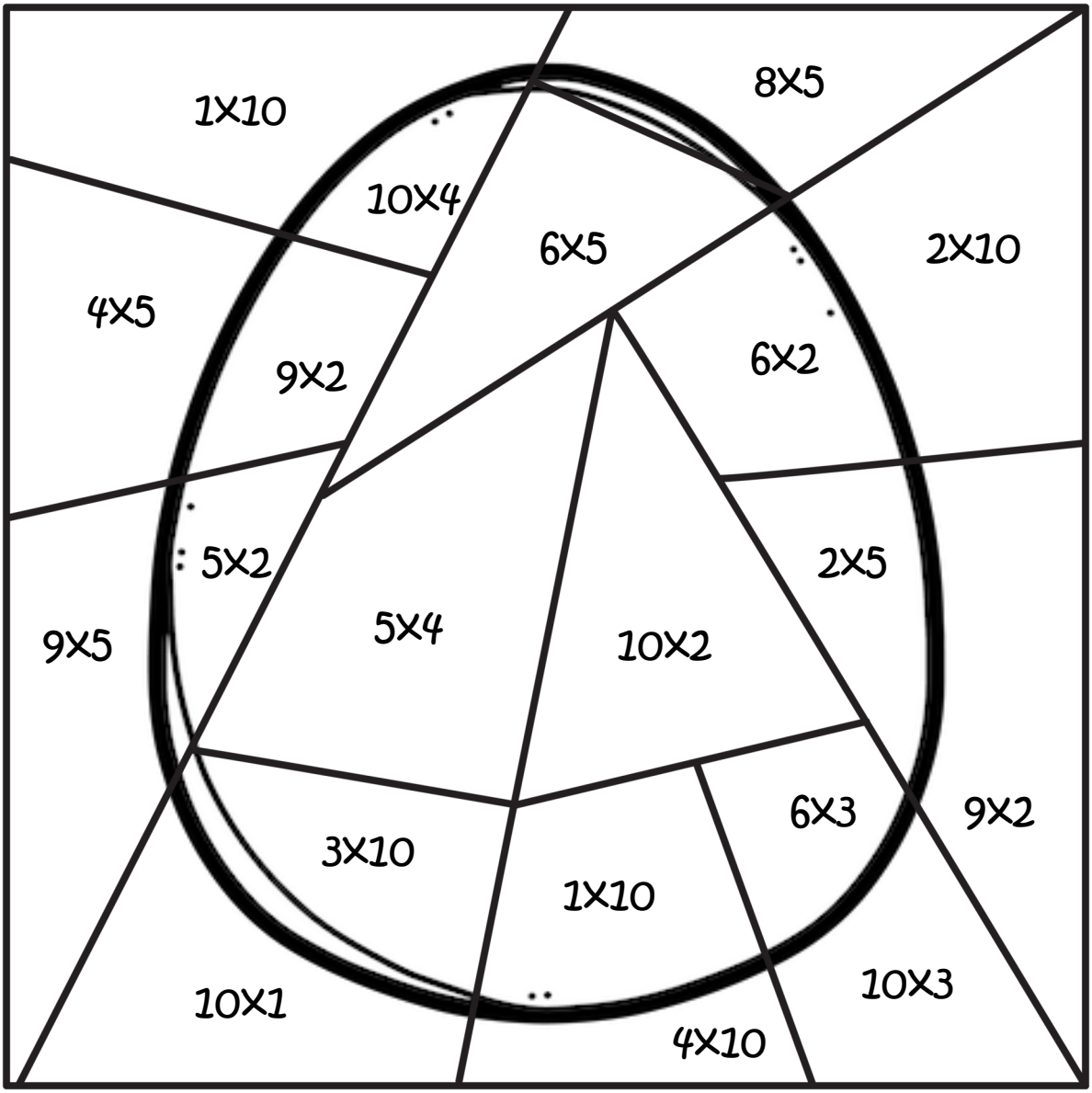

7 x 5 = ...

1X10
8X5
10X4
6X5
2X10
4X5
9X2
6X2
5X2
2X5
9X5
5X4
10X2
6X3
9X2
3X10
1X10
10X3
10X1

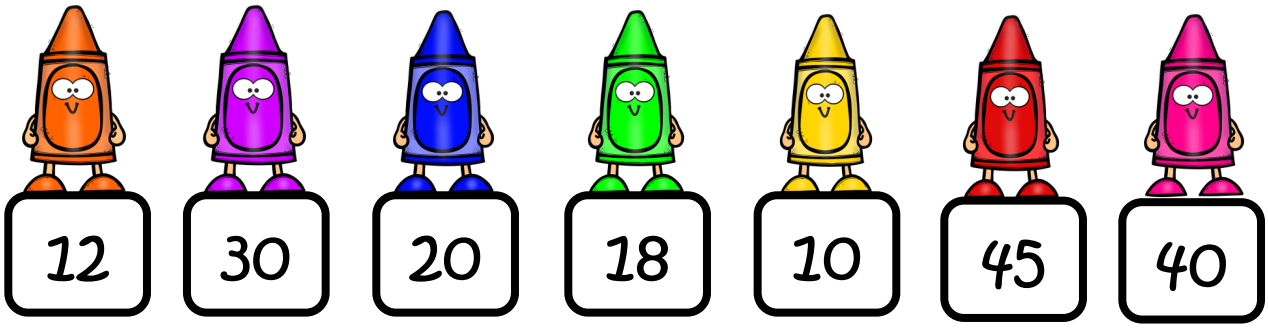

4X10

12
30
20
18
10
45
40

Vind jij de woorden?

sch	r
f	ij

ch	t
a	z

kr	a
n	t

d	r
i	nk

w	ei
d	e

p	au
z	e

Sommen tot 100

88 - 7 = ...

48 + 12 = ...

54 + 32 = ...

99 - 22= .....

49 - 2 = ...

63 + 5 = ...

67 - 14 = ...

90 - 60 = ...

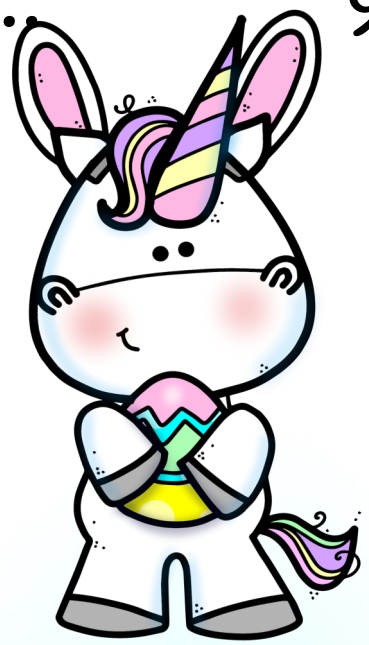

34 + 6 = ...

25 + 25 = ...

95 - 5 = ...

97 - 24 = ...

30 + 70 = ...

100 - 1 = ...

80 - 14 = ...

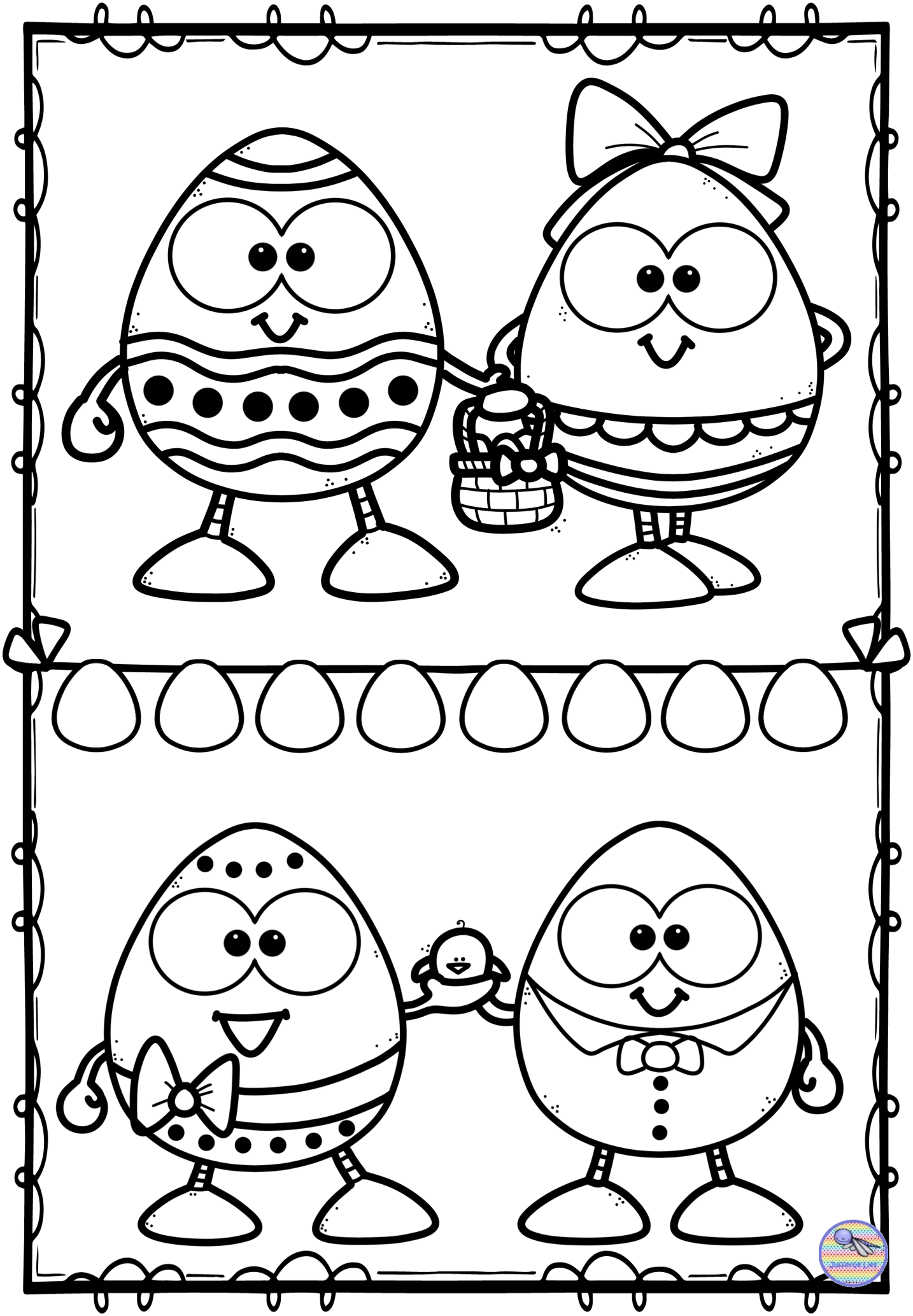

4 + 72 = ...

paassommen

26 + 43 =

78 - 33 =

52 + 8 =

94 - 2 =

15 + 85 =

75 - 45 =

6 + 83 =

100 - 45 =

62 + 17 =

80 - 30 =